Name: **Grade:** **Score:**

Worksheet #5

MeandMath

WHAT TIME IS IT?

Learning goal: Students will learn to read and write time to the hour using an analog clock, identifying the position of the hour and minute hands.

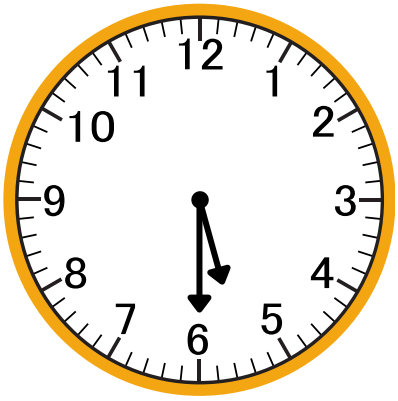

5:30

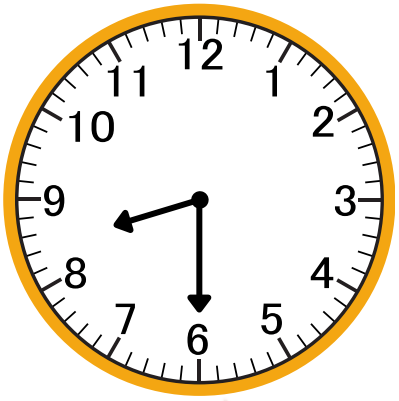

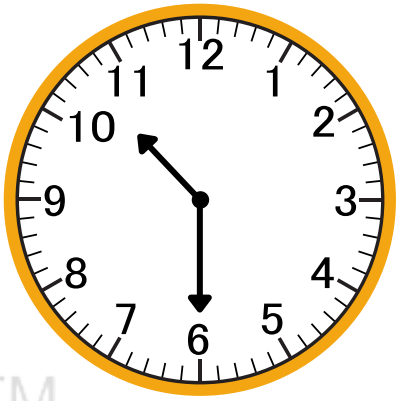

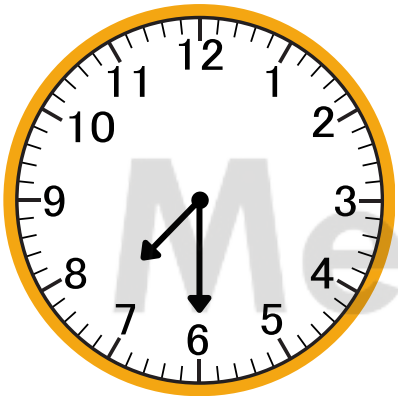

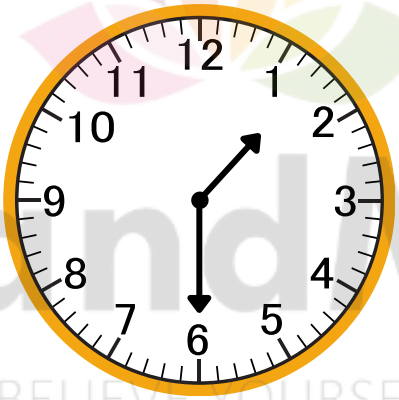

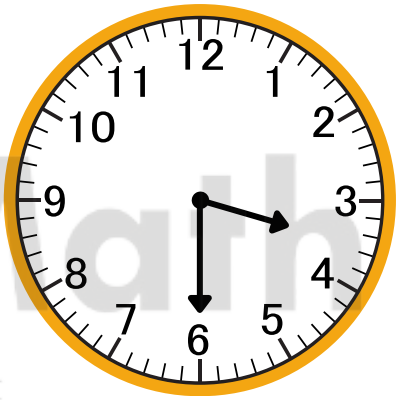

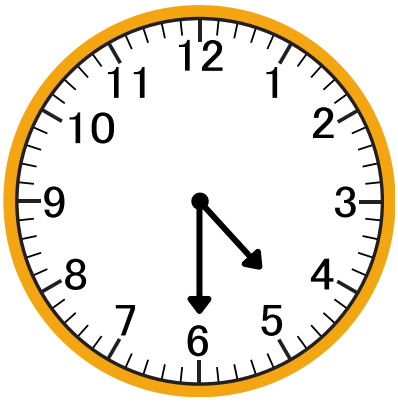

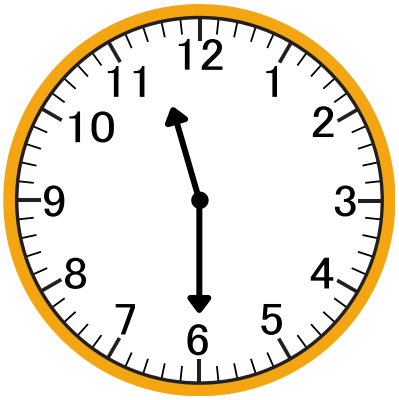

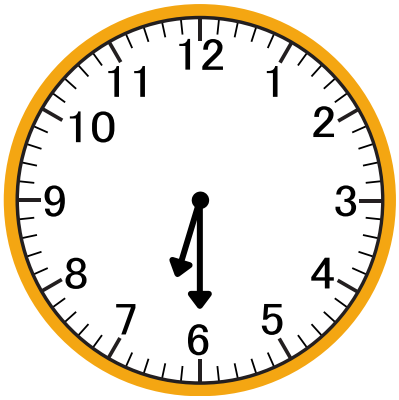

©meandmath.com

©meandmath.com

Name: **Grade:** **Score:**

Worksheet #5(Answers)

MeandMath

WHAT TIME IS IT?

Learning goal: Students will learn to read and write time to the hour using an analog clock, identifying the position of the hour and minute hands.

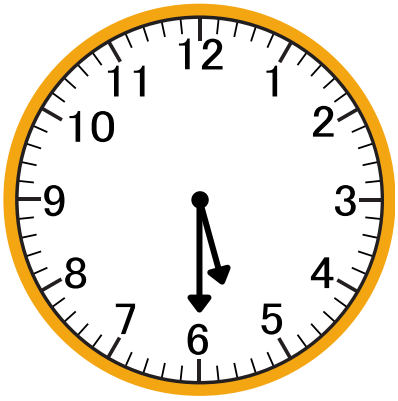

5:30

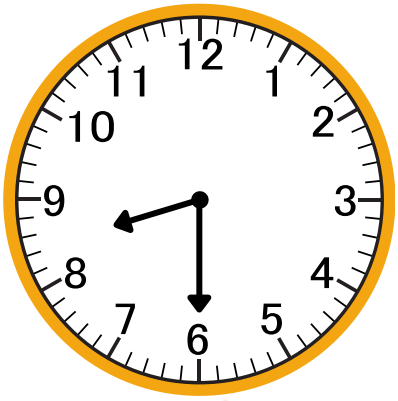

8:30

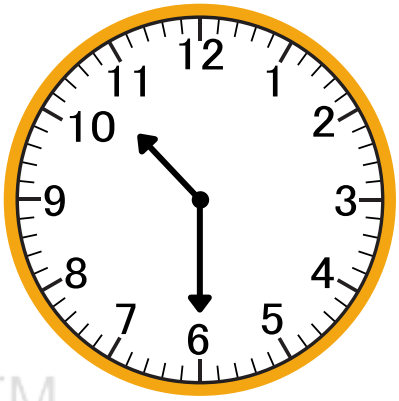

10:30

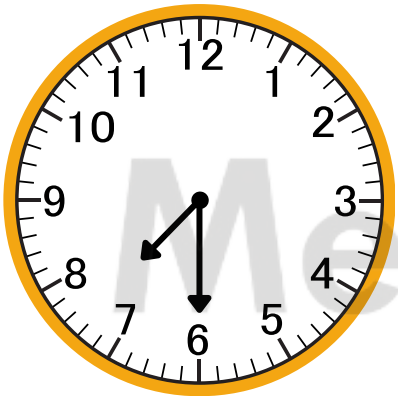

7:30

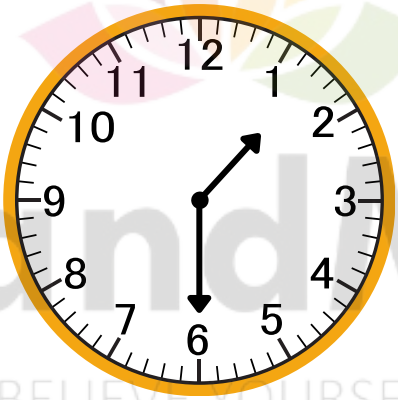

1:30

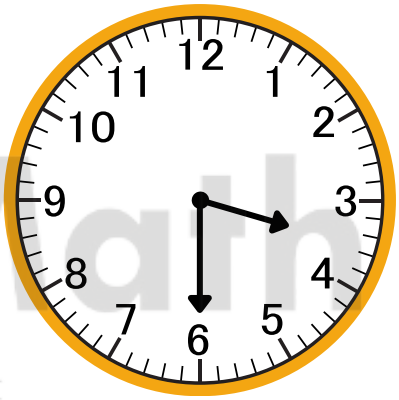

3:30

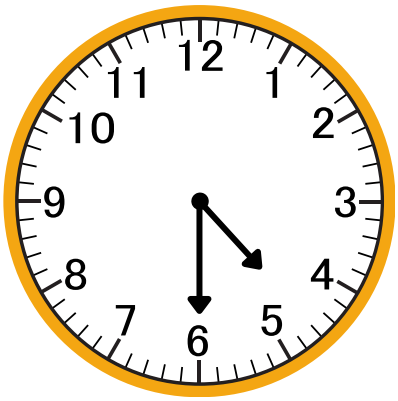

4:30

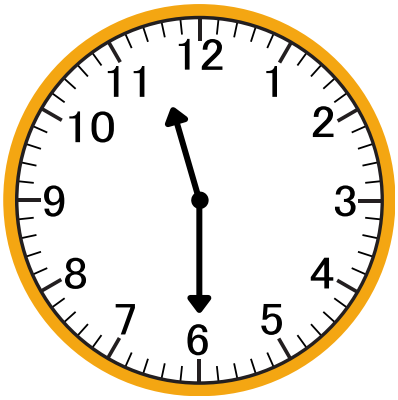

11:30

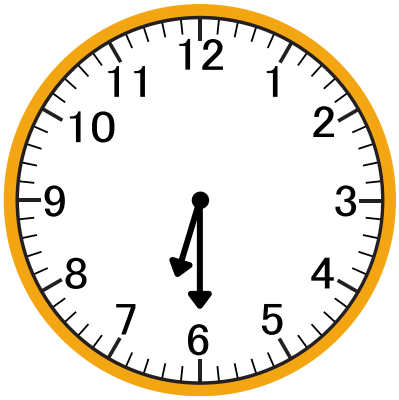

6:30

©meandmath.com

©meandmath.com