Name: **Grade:** **Score:**

Worksheet #3

MeandMath

WHAT TIME IS IT?

Learning goal: Students will learn to read and write time to the hour using an analog clock, identifying the position of the hour and minute hands.

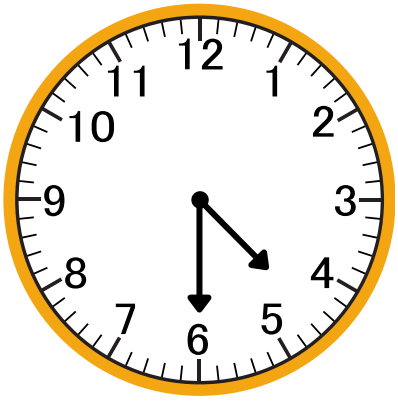

4:30

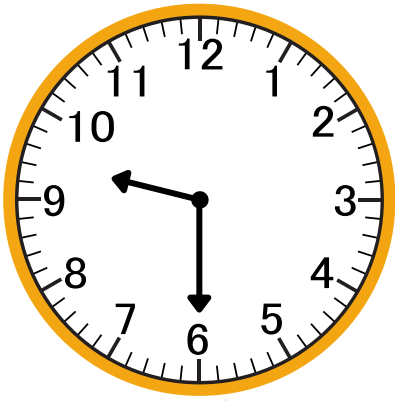

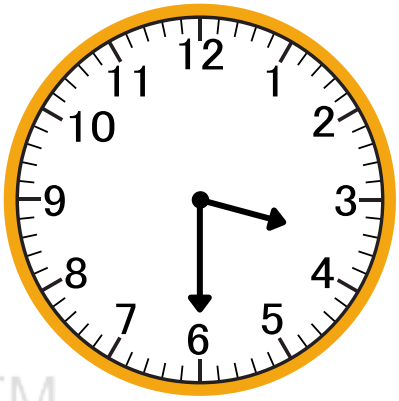

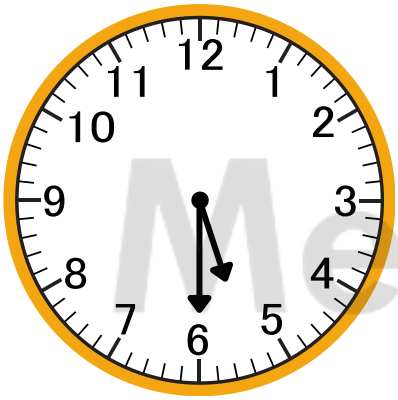

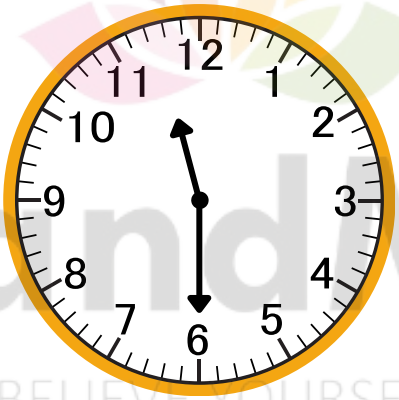

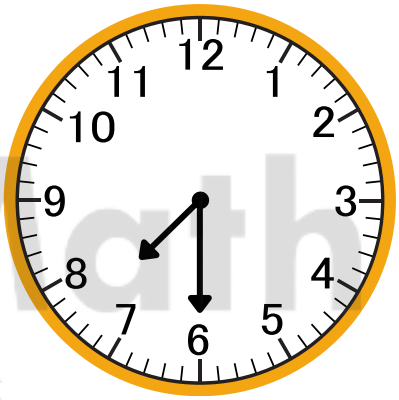

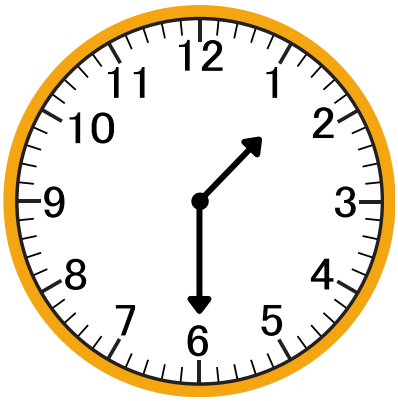

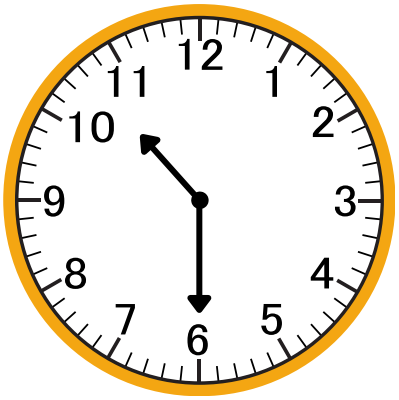

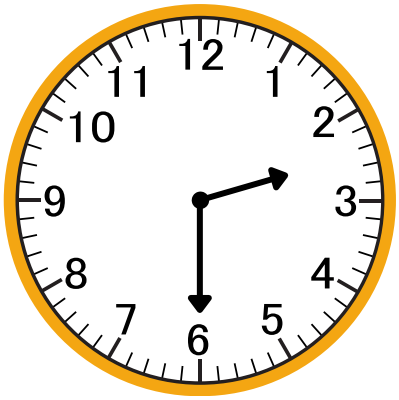

©meandmath.com

©meandmath.com

Name: **Grade:** **Score:**

Worksheet #3(Answers)

MeandMath

WHAT TIME IS IT?

Learning goal: Students will learn to read and write time to the hour using an analog clock, identifying the position of the hour and minute hands.

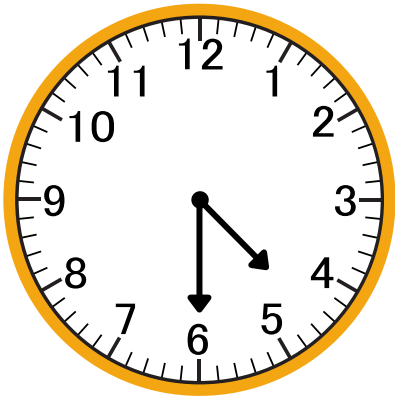

4:30

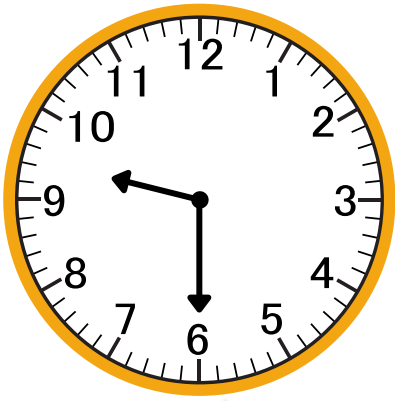

9:30

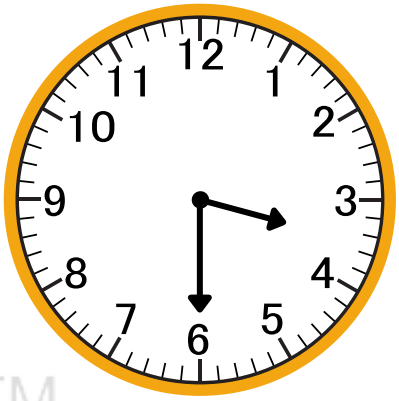

3:30

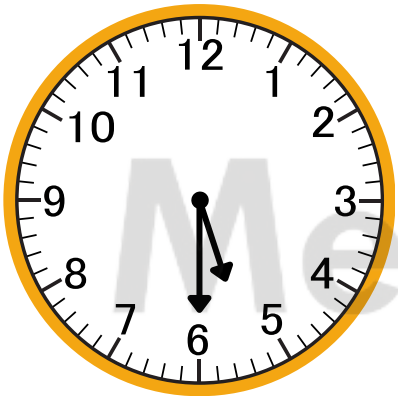

5:30

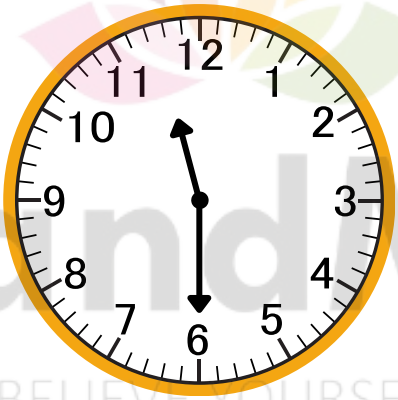

11:30

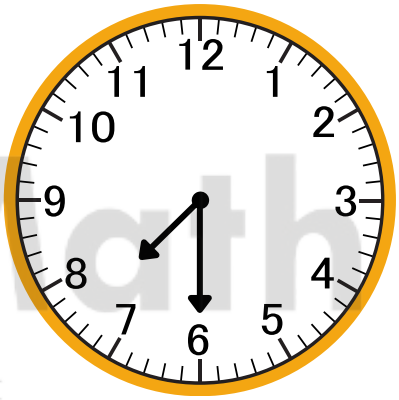

7:30

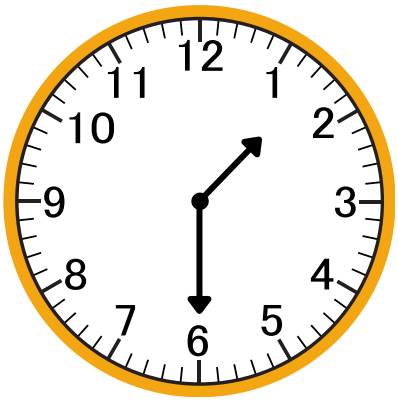

1:30

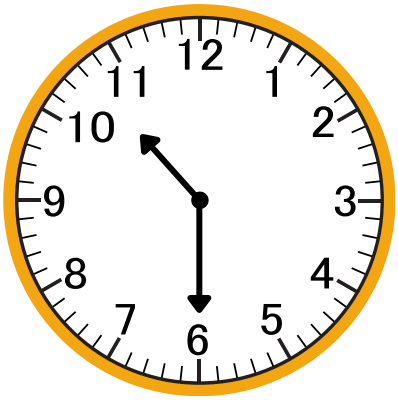

10:30

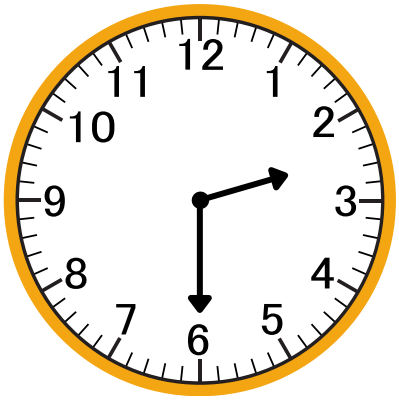

2:30

©meandmath.com

©meandmath.com