Name: **Grade:** **Score:**

Worksheet #2

MeandMath

WHAT TIME IS IT?

Learning goal: Students will learn to read and write time to the hour using an analog clock, identifying the position of the hour and minute hands.

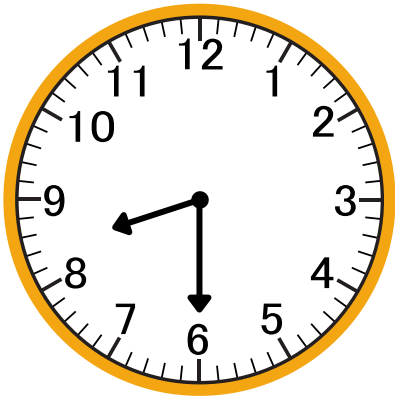

8:30

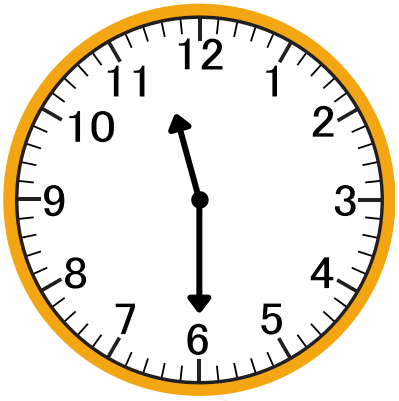

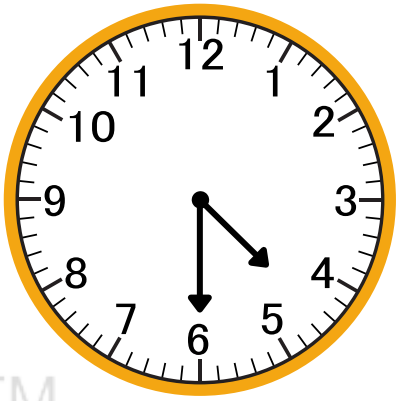

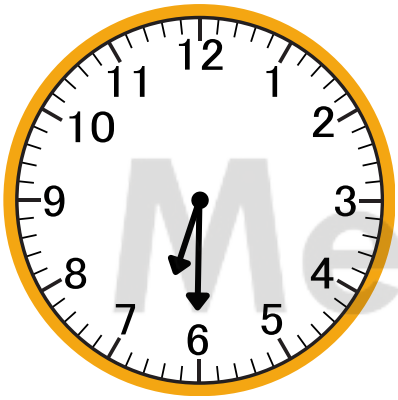

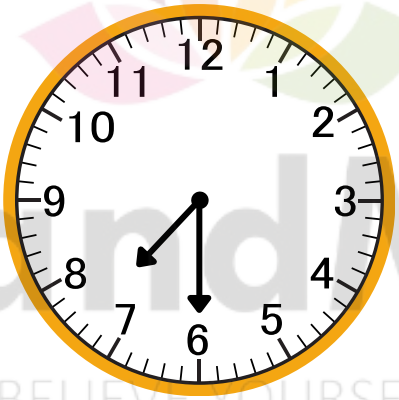

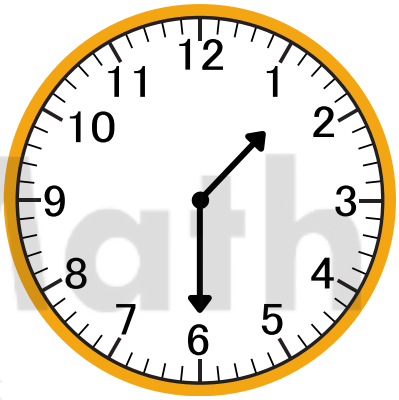

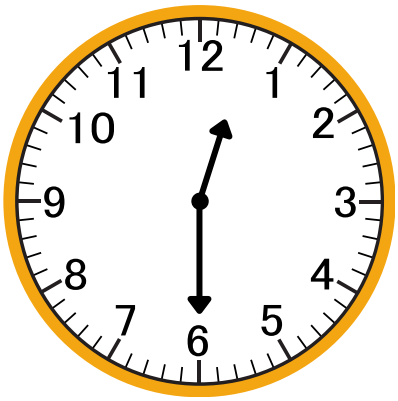

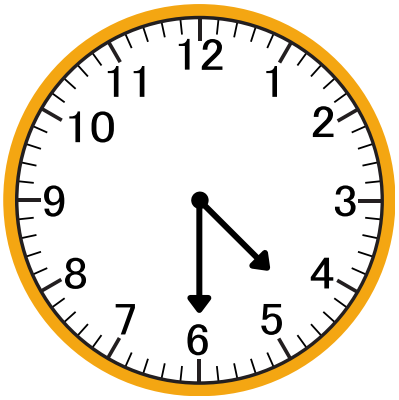

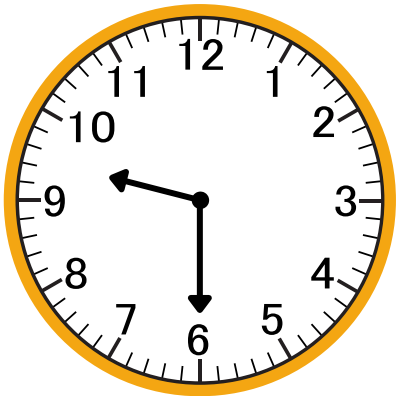

©meandmath.com

©meandmath.com

Name: **Grade:** **Score:**

Worksheet #2(Answers)

MeandMath

WHAT TIME IS IT?

Learning goal: Students will learn to read and write time to the hour using an analog clock, identifying the position of the hour and minute hands.

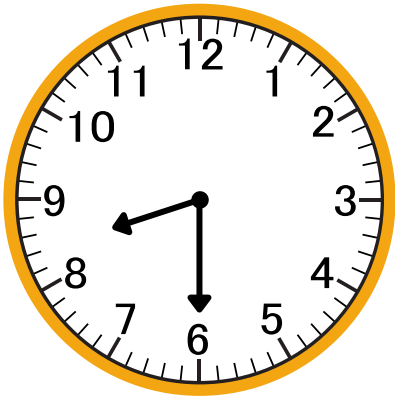

8:30

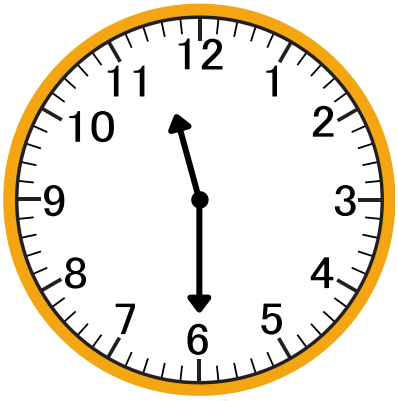

11:30

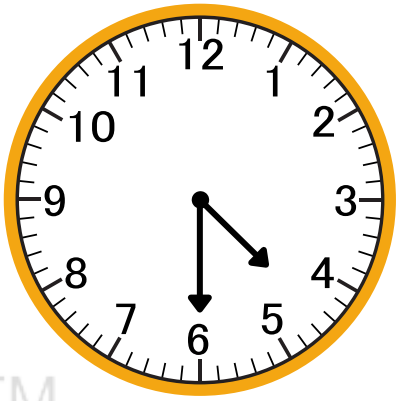

4:30

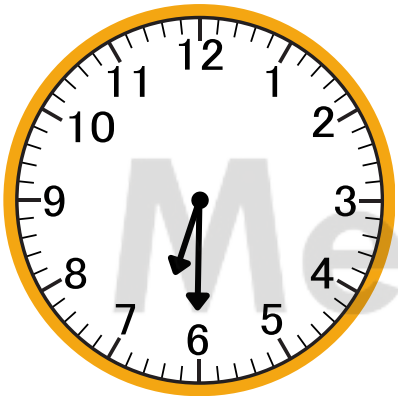

6:30

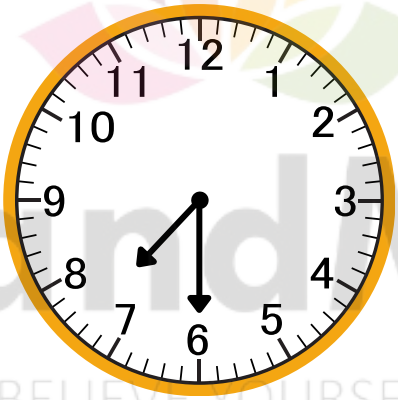

7:30

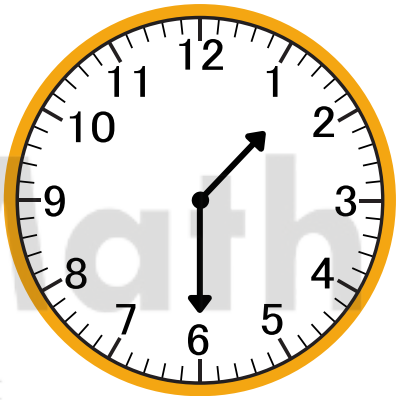

1:30

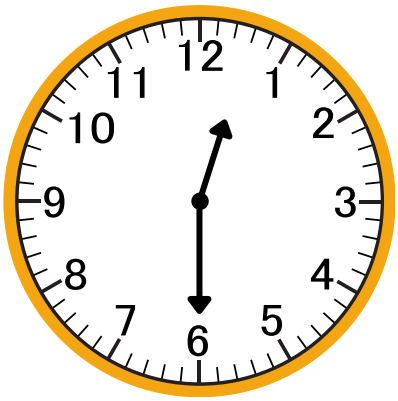

12:30

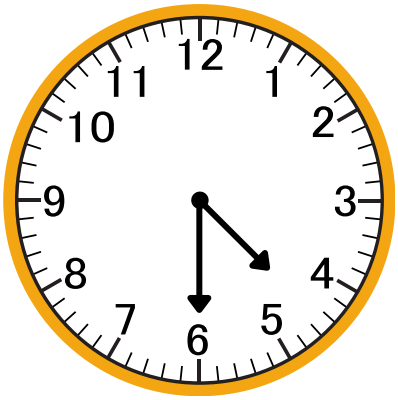

4:30

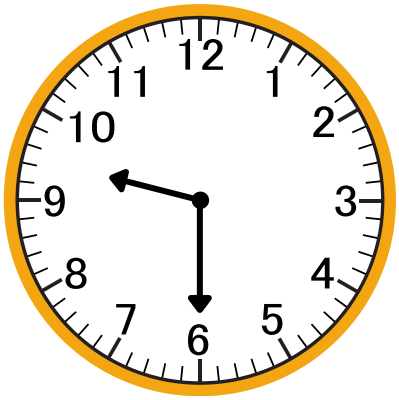

9:30

©meandmath.com

©meandmath.com