Name: **Grade:** **Score:**

Worksheet #1

MeandMath

WHAT TIME IS IT?

Learning goal: Students will learn to read and write time to the hour using an analog clock, identifying the position of the hour and minute hands.

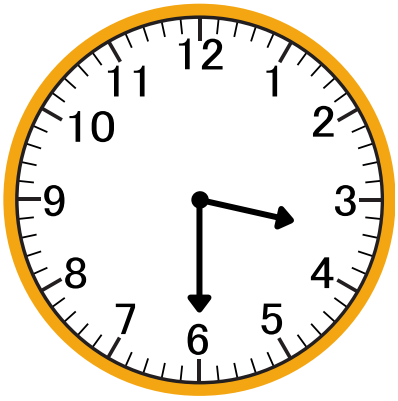

3:30

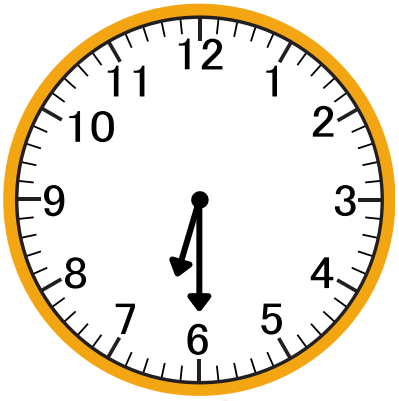

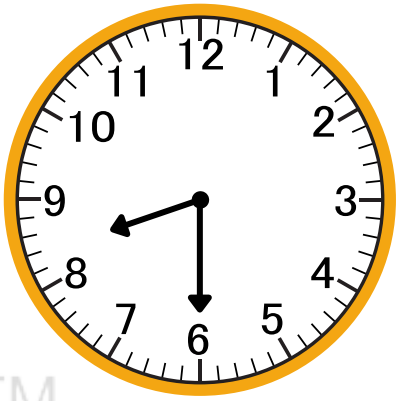

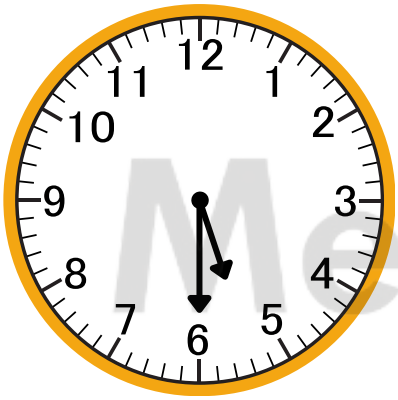

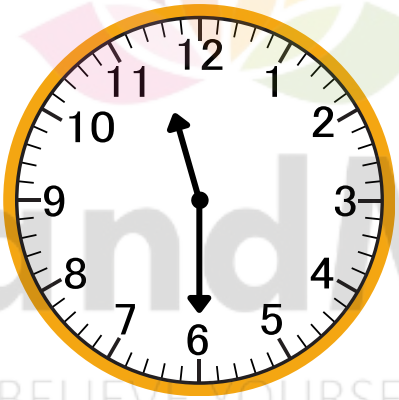

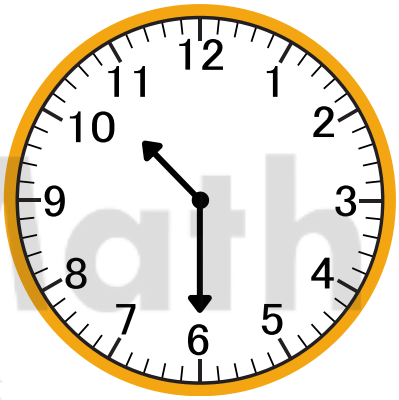

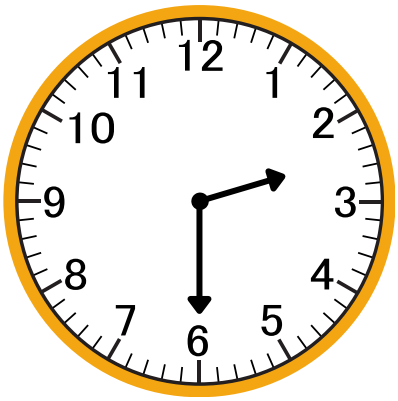

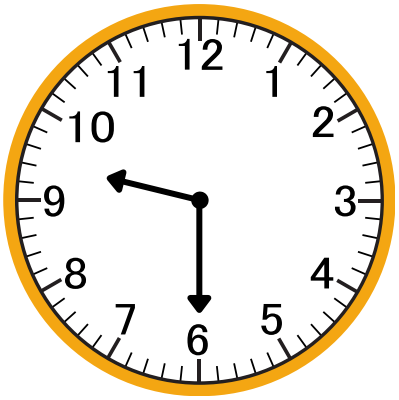

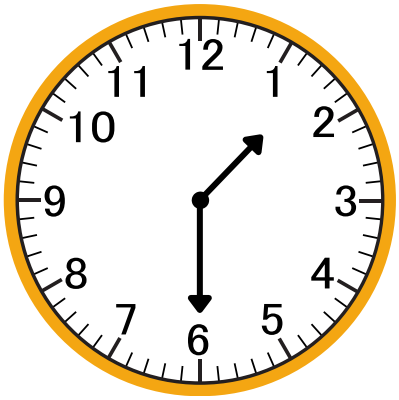

©meandmath.com

©meandmath.com

Name: **Grade:** **Score:**

Worksheet #1(Answers)

MeandMath

WHAT TIME IS IT?

Learning goal: Students will learn to read and write time to the hour using an analog clock, identifying the position of the hour and minute hands.

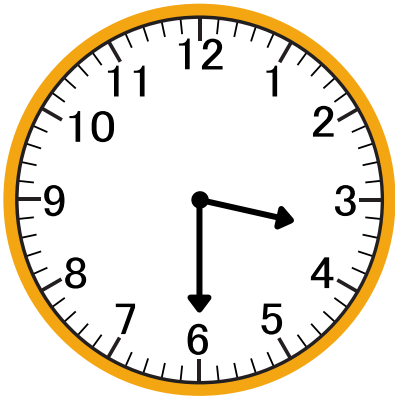

3:30

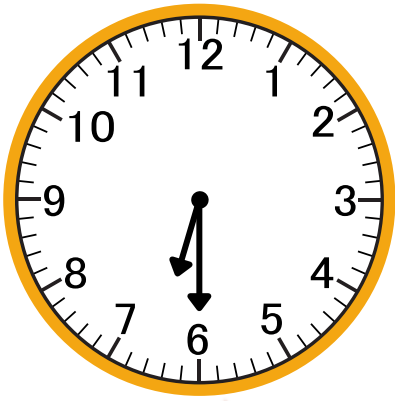

6:30

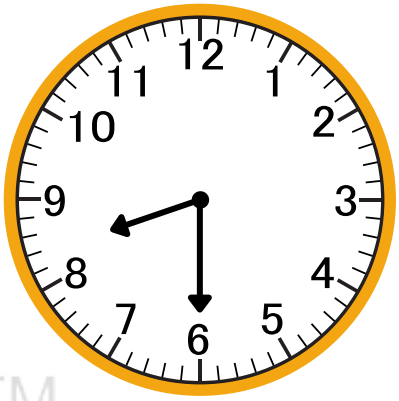

8:30

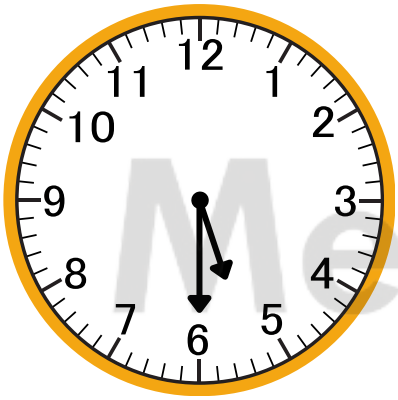

5:30

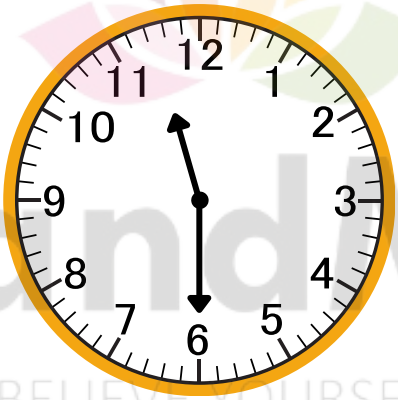

11:30

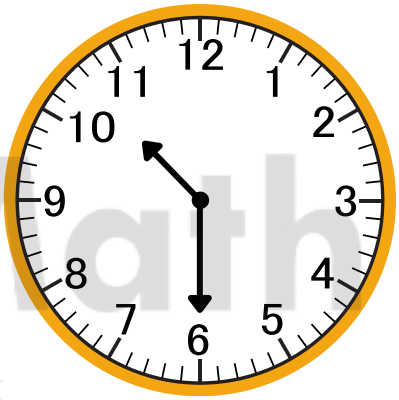

10:30

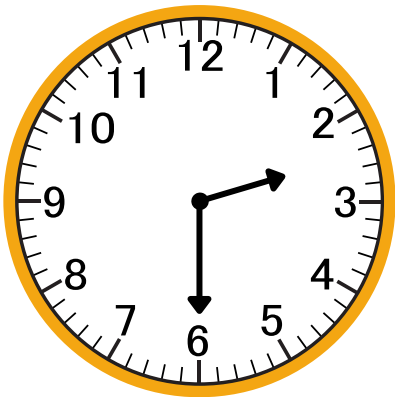

2:30

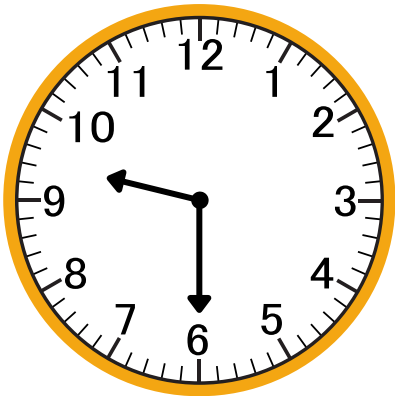

9:30

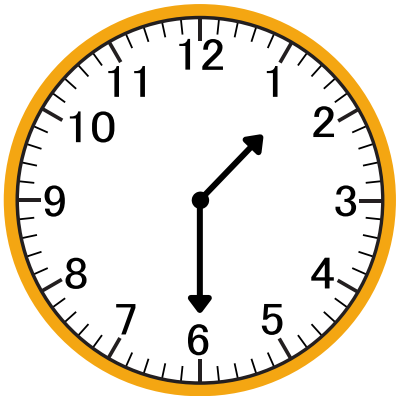

1:30

©meandmath.com

©meandmath.com