

Name: _____

Grade: _____

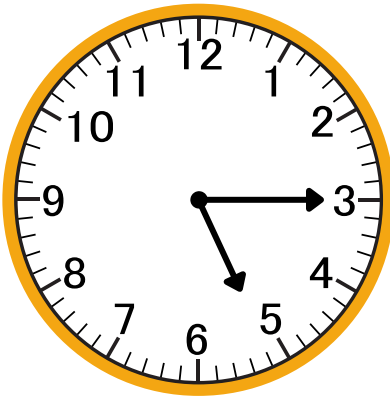
Score: _____

Worksheet #5




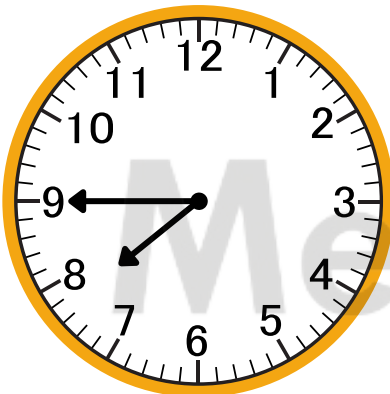



WHAT TIME IS IT?

Learning goal: Students will learn to read and write time to the hour using an analog clock, identifying the position of the hour and minute hands.



5:15



Name: _____

Grade: _____

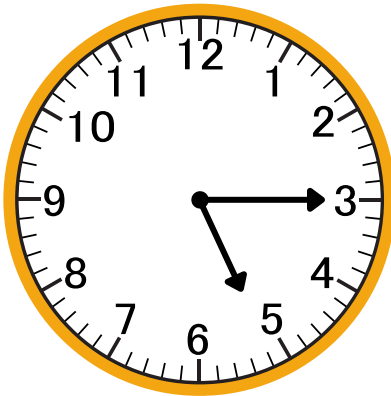
Score: _____

Worksheet #5(Answers)




WHAT TIME IS IT?

Learning goal: Students will learn to read and write time to the hour using an analog clock, identifying the position of the hour and minute hands.



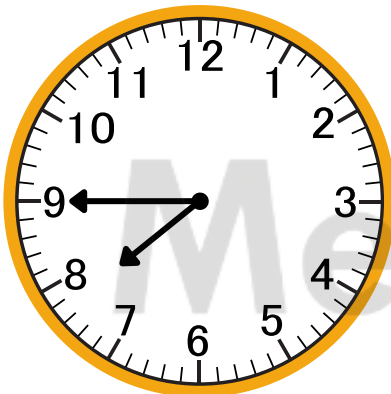
5:15



8:45



10:15




7:45




1:15



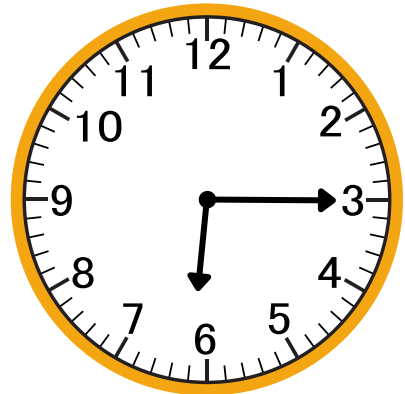
3:15



4:45



11:45



6:15