Name: **Grade:** **Score:**

Worksheet #4

MeandMath

WHAT TIME IS IT?

Learning goal: Students will learn to read and write time to the hour using an analog clock, identifying the position of the hour and minute hands.

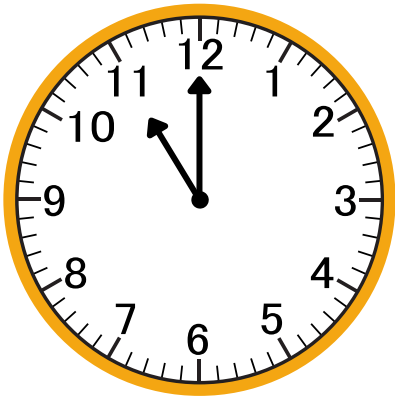

11:15

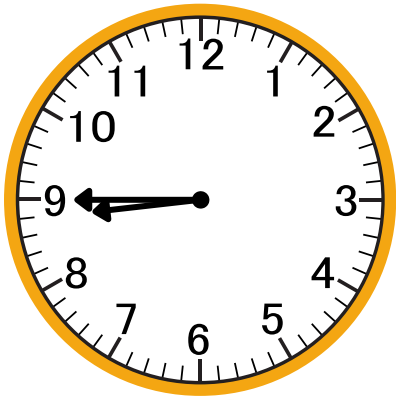

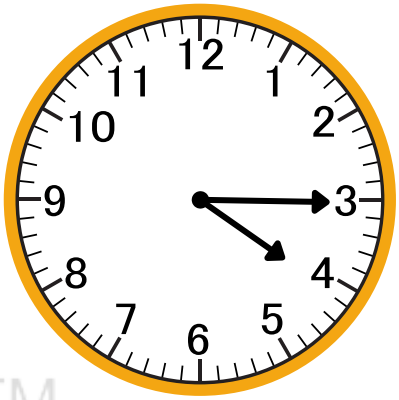

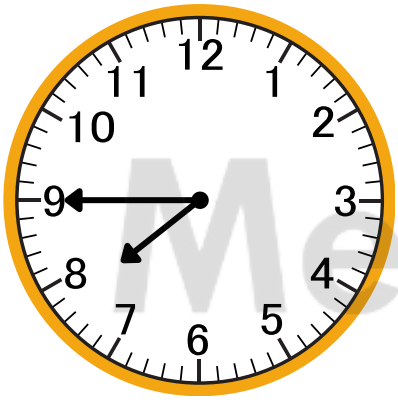

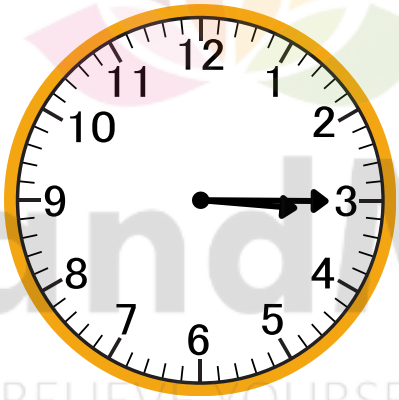

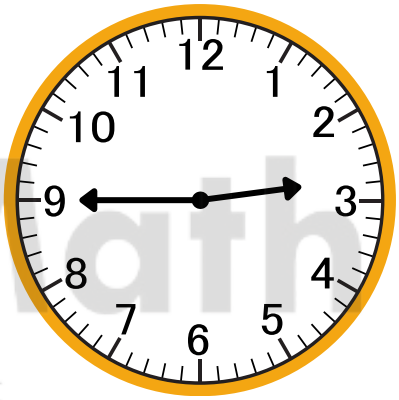

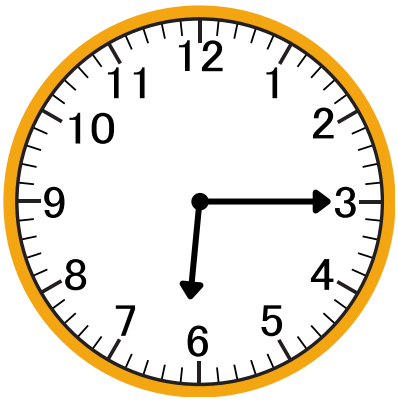

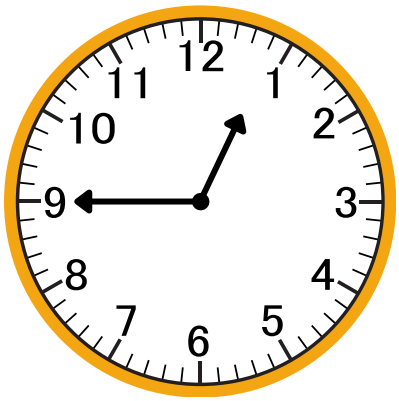

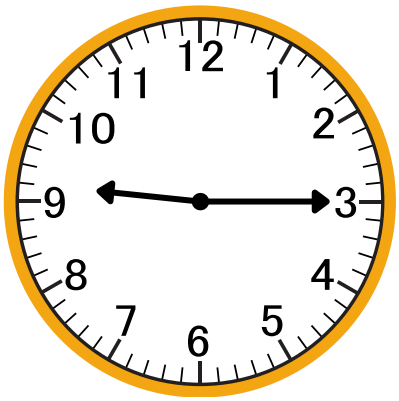

©meandmath.com

©meandmath.com

Name: **Grade:** **Score:**

Worksheet #4(Answers)

MeandMath

WHAT TIME IS IT?

Learning goal: Students will learn to read and write time to the hour using an analog clock, identifying the position of the hour and minute hands.

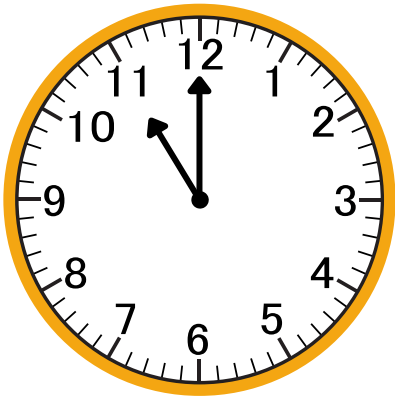

11:15

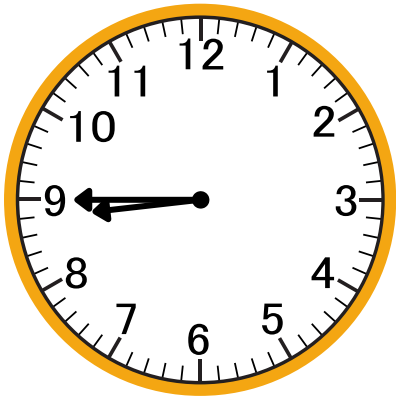

8:45

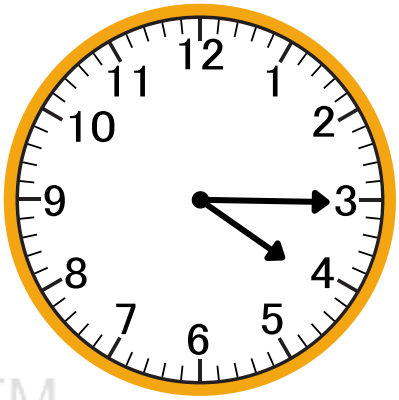

4:15

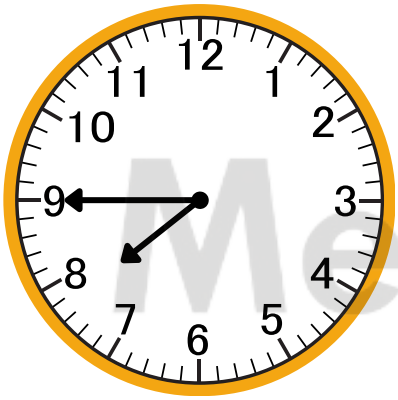

7:45

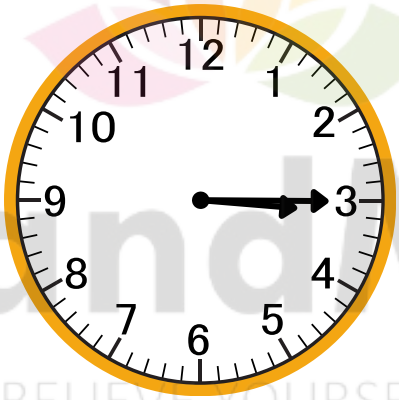

3:15

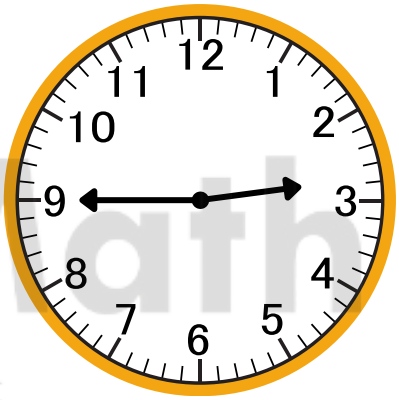

2:45

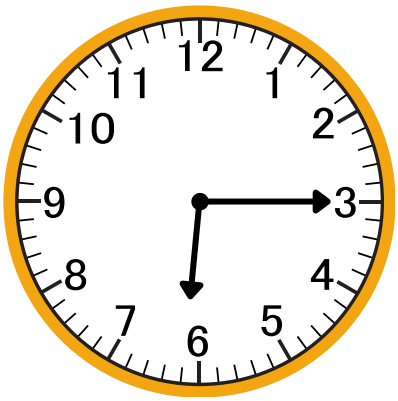

6:15

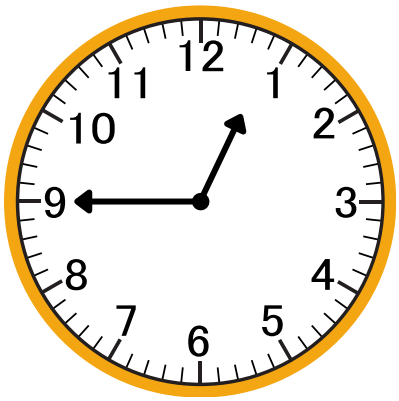

12:45

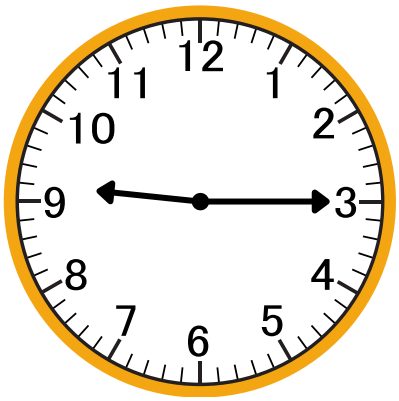

9:15

©meandmath.com

©meandmath.com