

Name: _____

Grade: _____


Score: _____

Worksheet #2

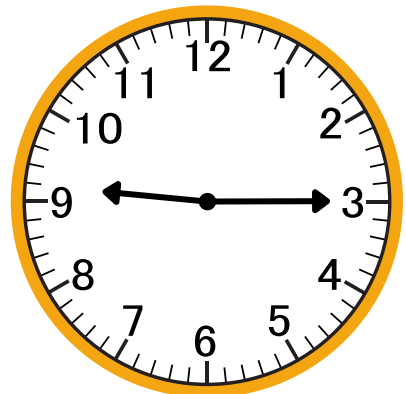


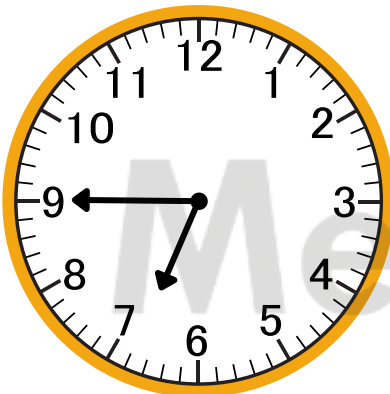



WHAT TIME IS IT?

Learning goal: Students will learn to read and write time to the hour using an analog clock, identifying the position of the hour and minute hands.



8:15



Name: _____

Grade: _____


Score: _____

Worksheet #2(Answers)




WHAT TIME IS IT?

Learning goal: Students will learn to read and write time to the hour using an analog clock, identifying the position of the hour and minute hands.



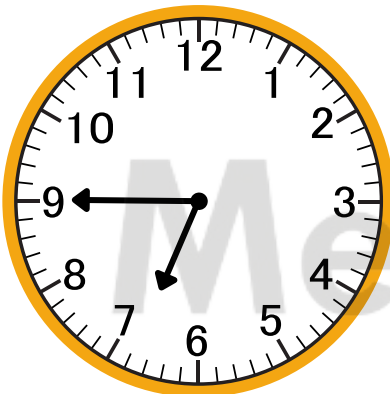
8:15



11:45



4:15




6:45




7:45




1:15



12:15



4:45



9:15