

Name: _____

Grade: _____


Score: _____

Worksheet #1

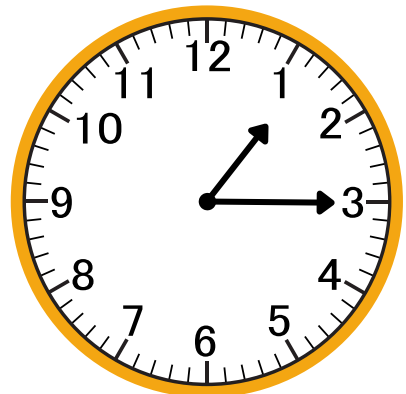

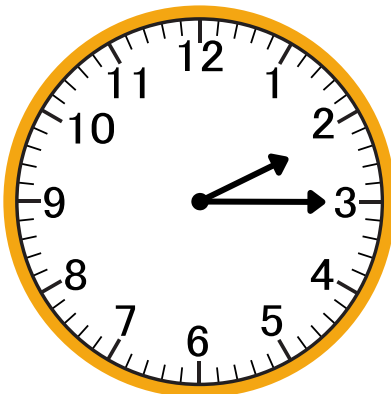
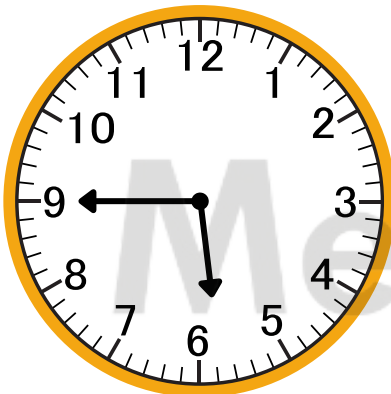



WHAT TIME IS IT?

Learning goal: Students will learn to read and write time to the hour using an analog clock, identifying the position of the hour and minute hands.



3:15



Name: _____

Grade: _____


Score: _____

Worksheet #1(Answers)




WHAT TIME IS IT?

Learning goal: Students will learn to read and write time to the hour using an analog clock, identifying the position of the hour and minute hands.



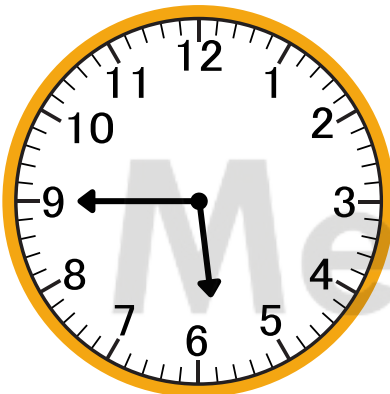
3:15



6:45



8:15



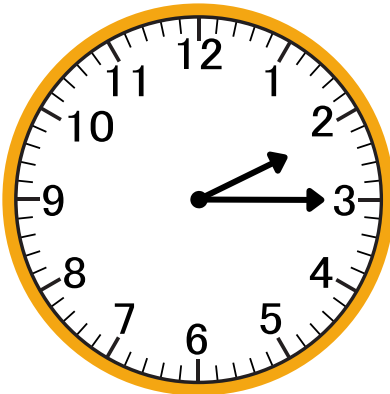
5:45




11:15



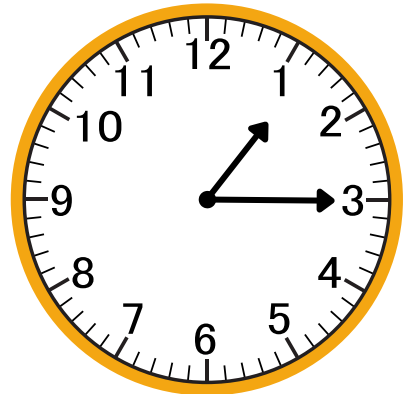
10:45



2:15



9:45



1:15