Name: **Grade:** **Score:**

Worksheet #5

MeandMath

WHAT TIME IS IT?

Learning goal: Students will learn to read and write time to the hour using an analog clock, identifying the position of the hour and minute hands.

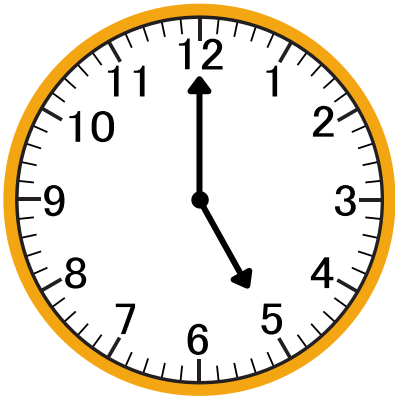

5:00

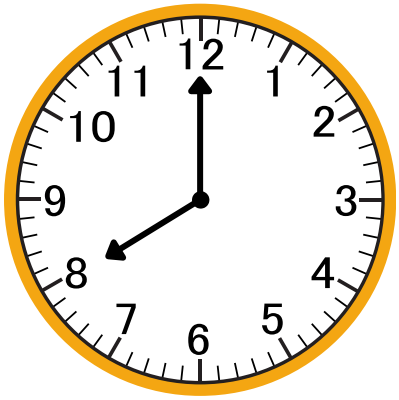

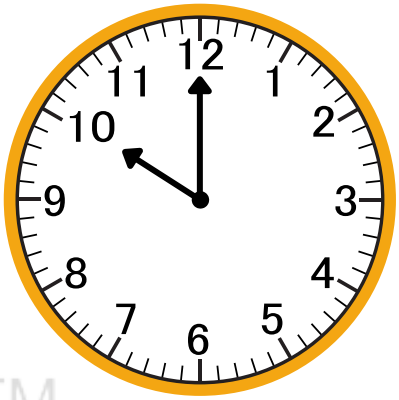

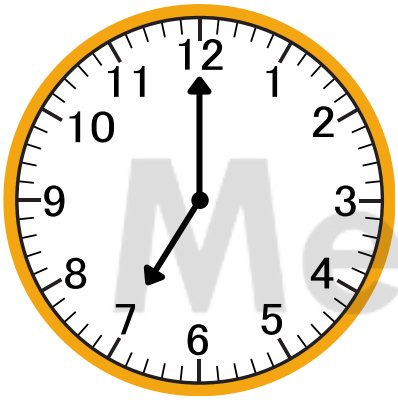

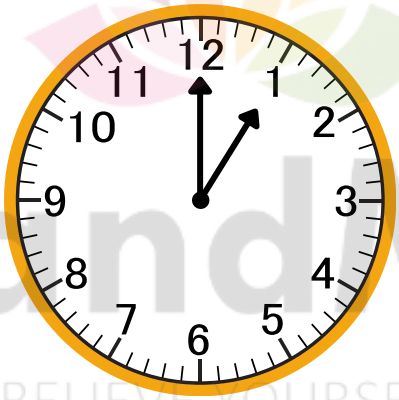

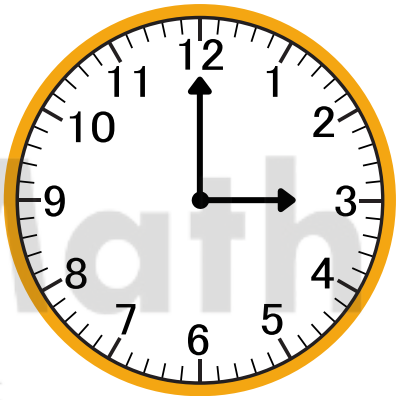

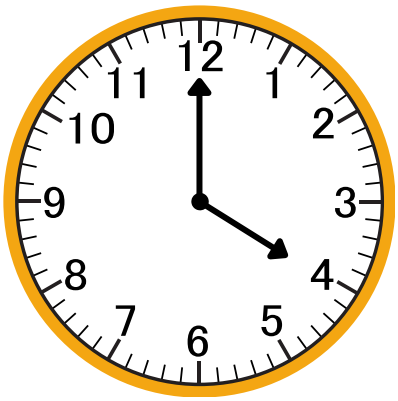

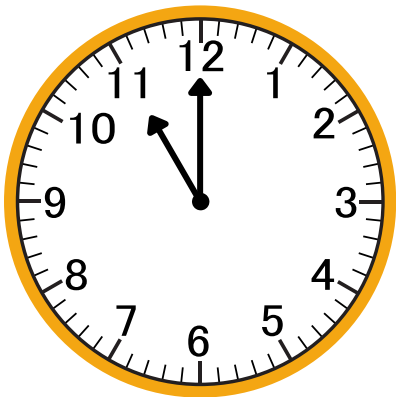

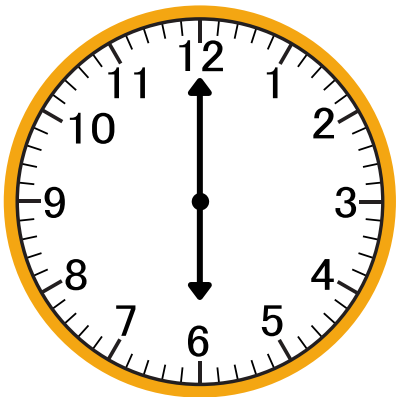

©meandmath.com

©meandmath.com

Name: **Grade:** **Score:**

Worksheet #5(Answers)

MeandMath

WHAT TIME IS IT?

Learning goal: Students will learn to read and write time to the hour using an analog clock, identifying the position of the hour and minute hands.

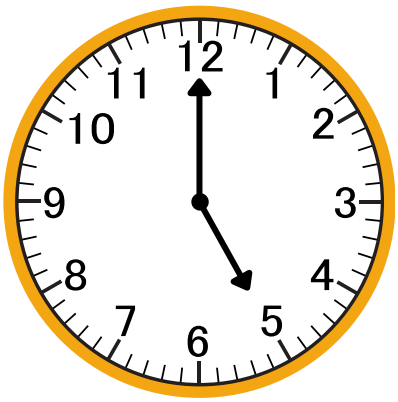

5:00

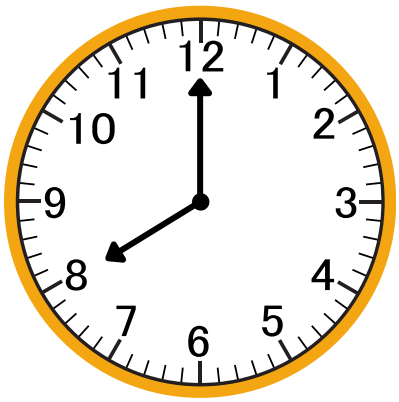

8:00

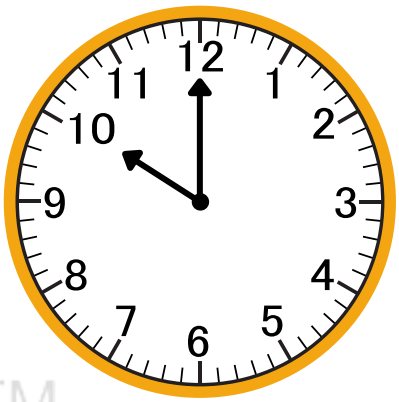

10:00

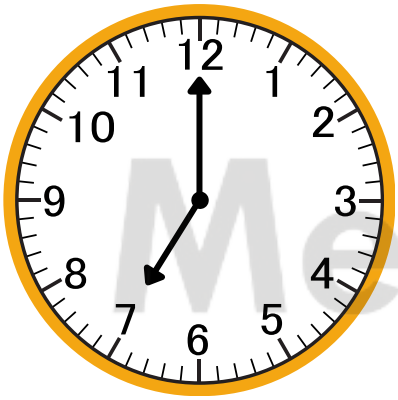

7:00

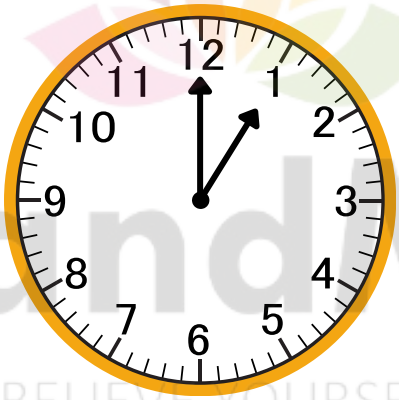

1:00

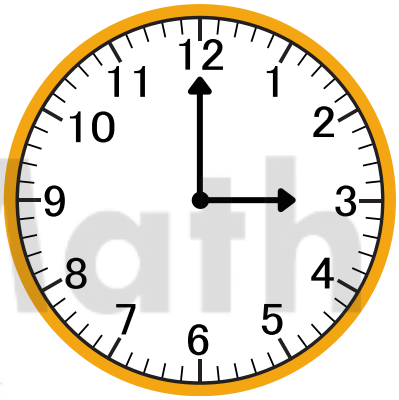

3:00

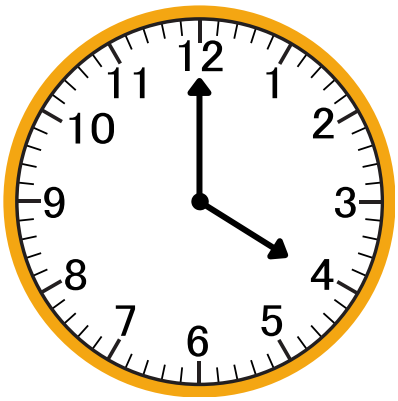

4:00

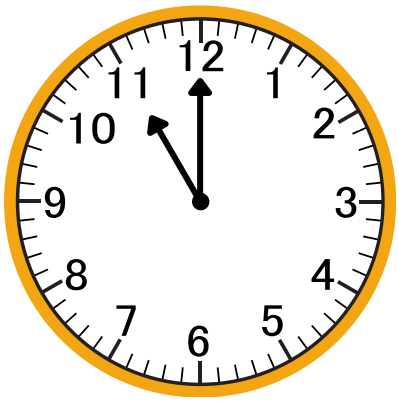

11:00

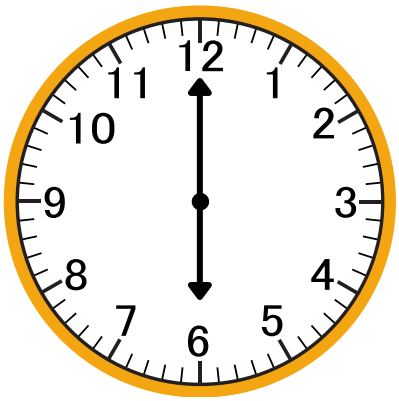

6:00

©meandmath.com

©meandmath.com