Name: **Grade:** **Score:**

Worksheet #3

MeandMath

WHAT TIME IS IT?

Learning goal: Students will learn to read and write time to the hour using an analog clock, identifying the position of the hour and minute hands.

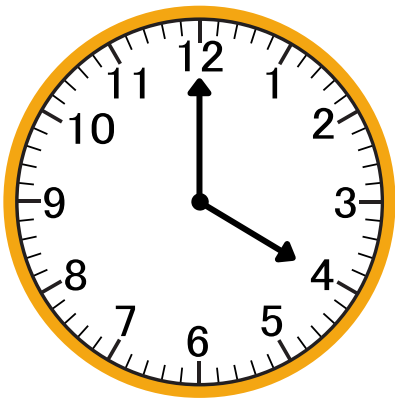

4:00

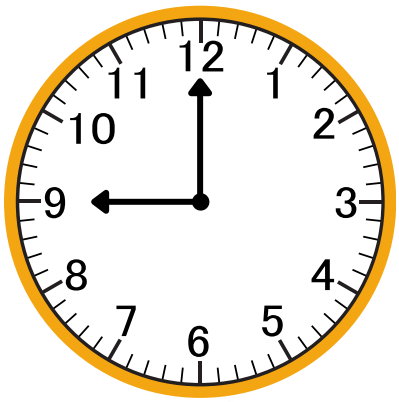

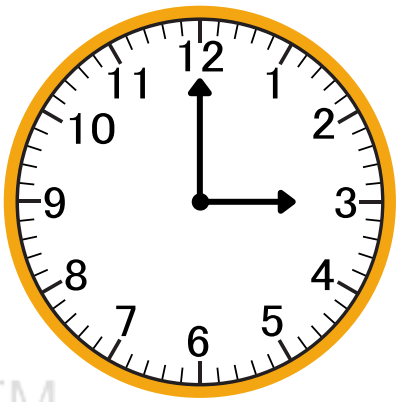

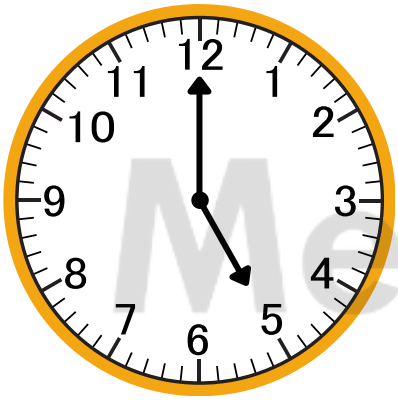

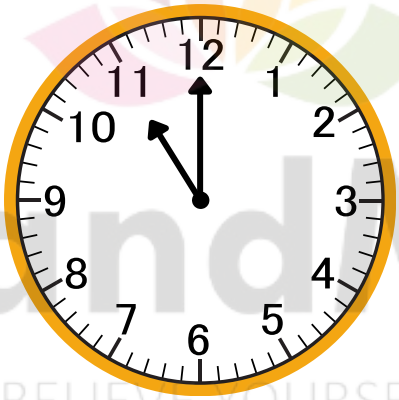

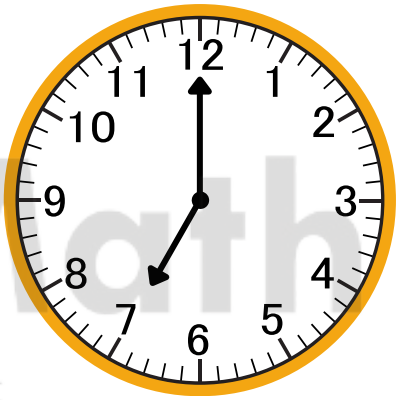

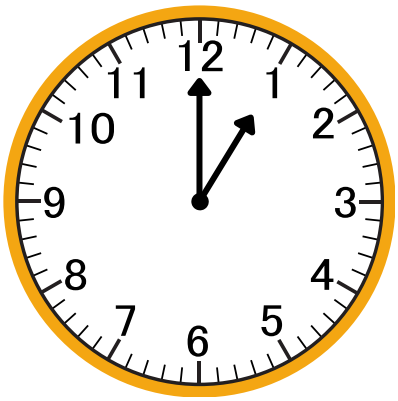

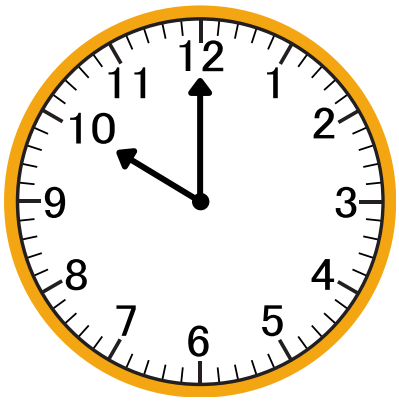

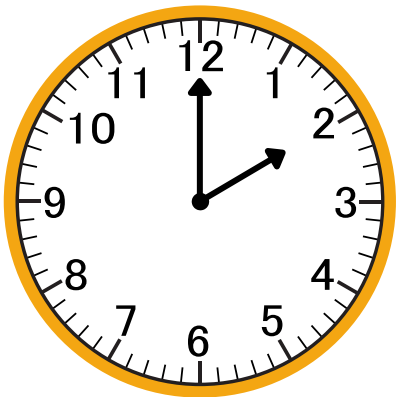

©meandmath.com

©meandmath.com

Name: **Grade:** **Score:**

Worksheet #3(Answers)

MeandMath

WHAT TIME IS IT?

Learning goal: Students will learn to read and write time to the hour using an analog clock, identifying the position of the hour and minute hands.

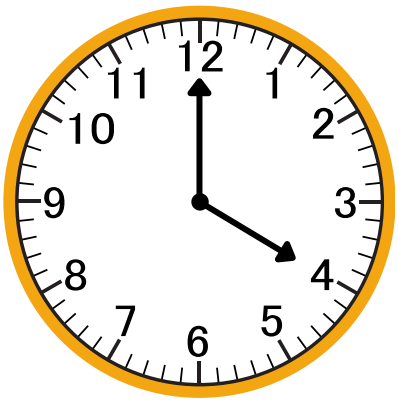

4:00

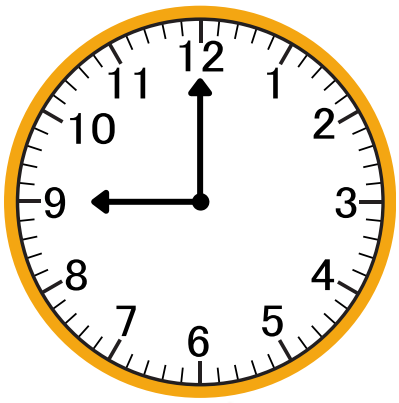

9:00

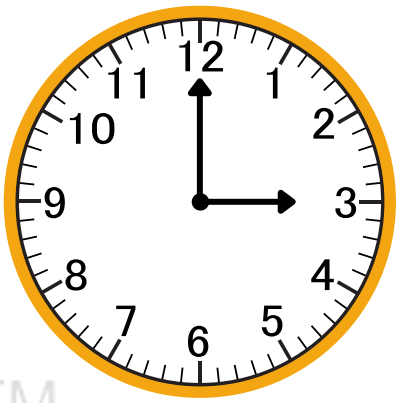

3:00

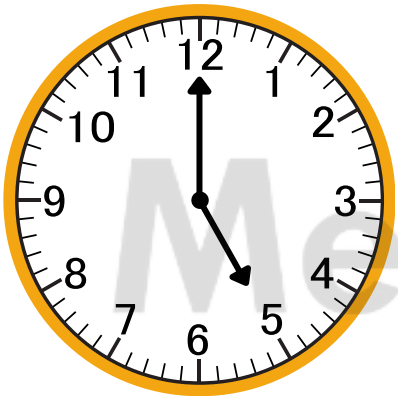

5:00

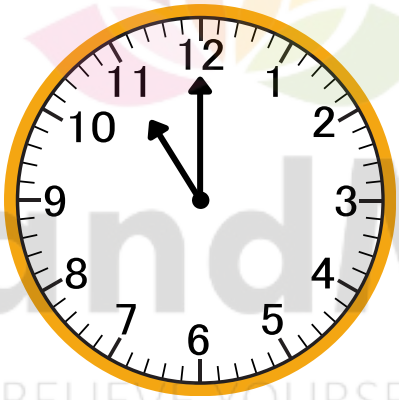

11:00

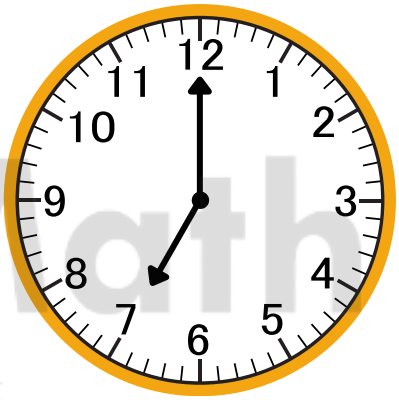

7:00

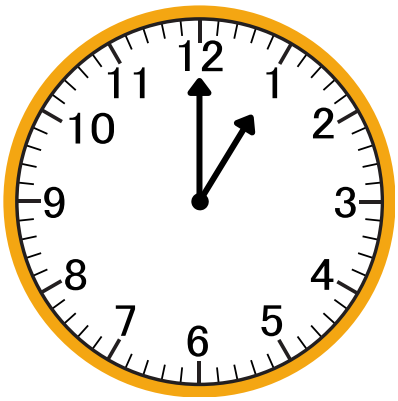

1:00

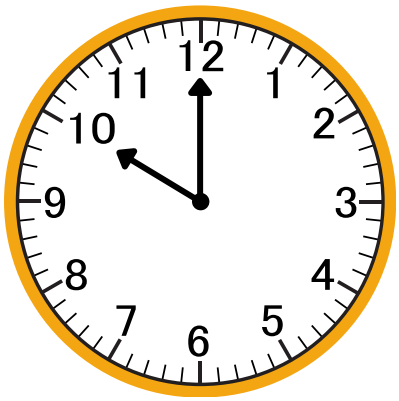

10:00

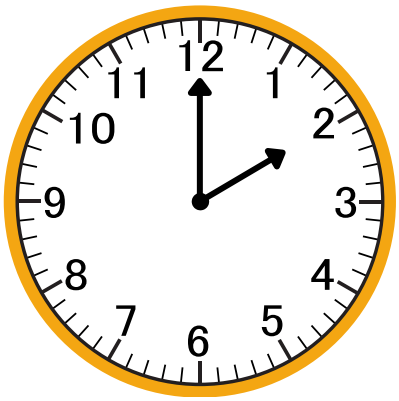

2:00

©meandmath.com

©meandmath.com