Name: **Grade:** **Score:**

Worksheet #2

MeandMath

WHAT TIME IS IT?

Learning goal: Students will learn to read and write time to the hour using an analog clock, identifying the position of the hour and minute hands.

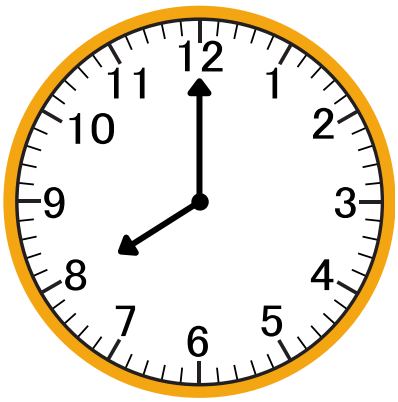

8:00

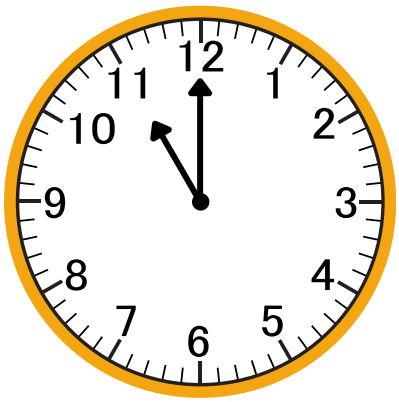

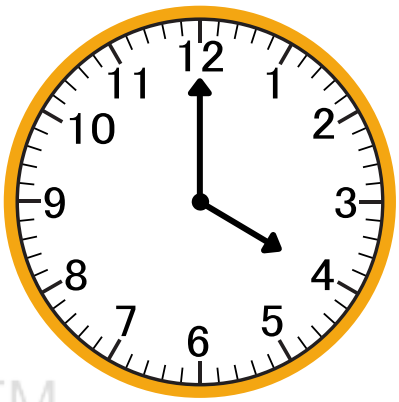

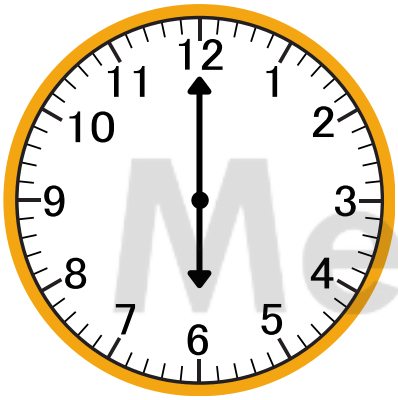

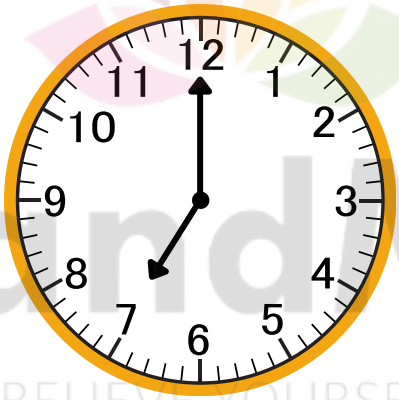

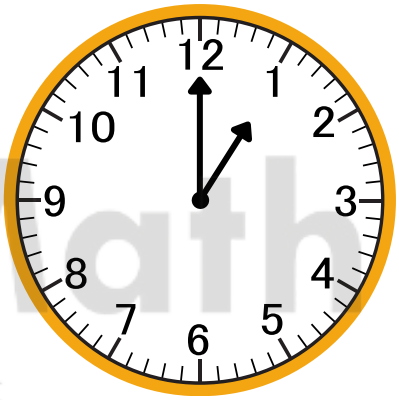

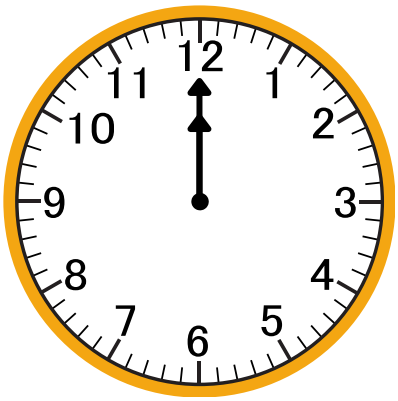

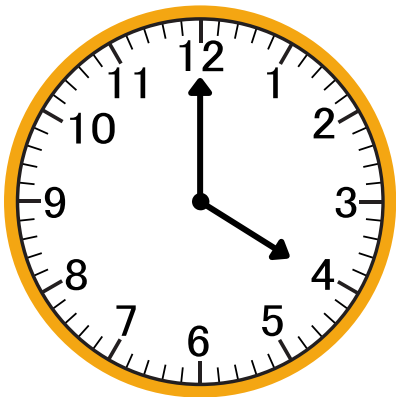

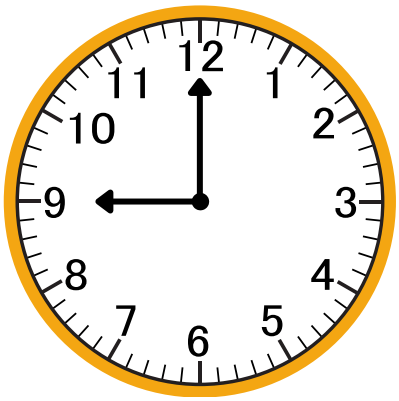

©meandmath.com

©meandmath.com

Name: **Grade:** **Score:**

Worksheet #2(Answers)

MeandMath

WHAT TIME IS IT?

Learning goal: Students will learn to read and write time to the hour using an analog clock, identifying the position of the hour and minute hands.

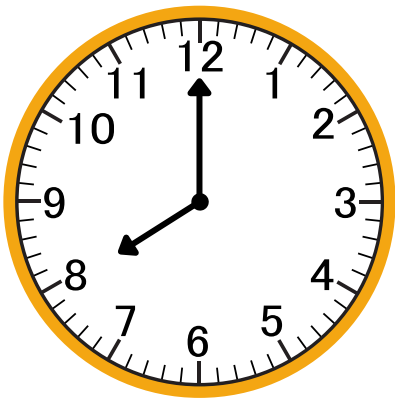

8:00

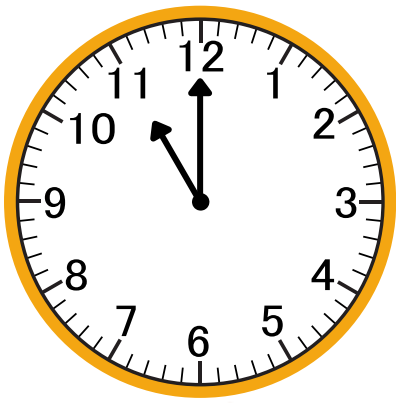

11:00

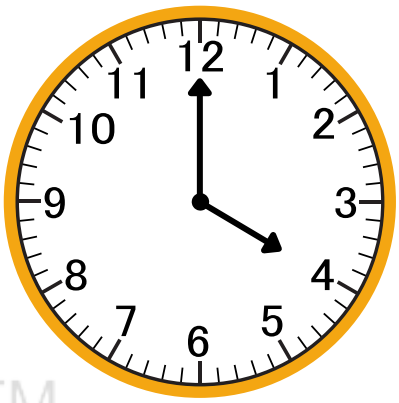

4:00

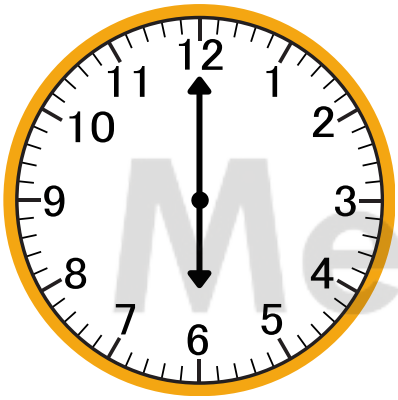

6:00

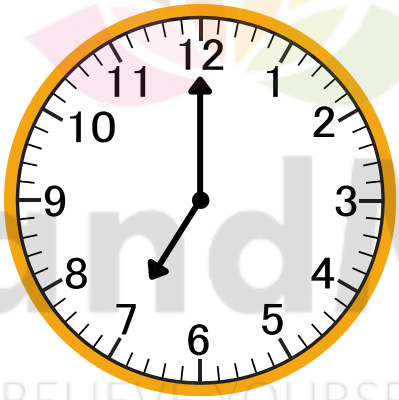

7:00

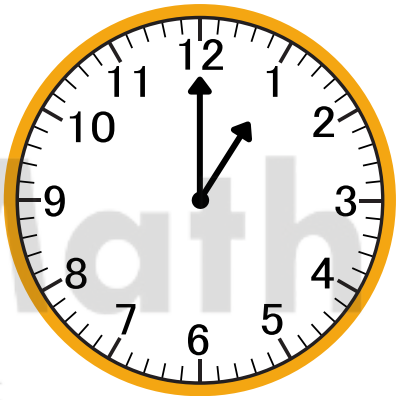

1:00

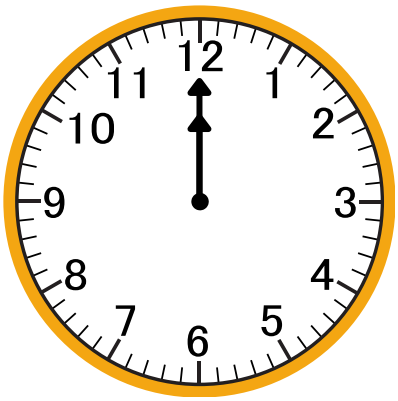

12:00

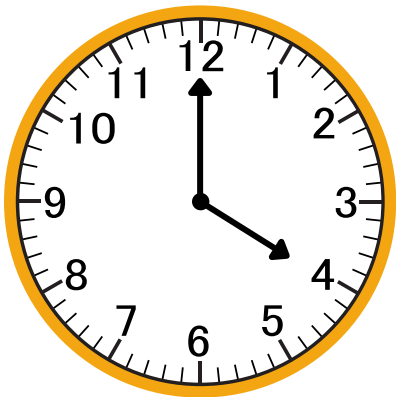

4:00

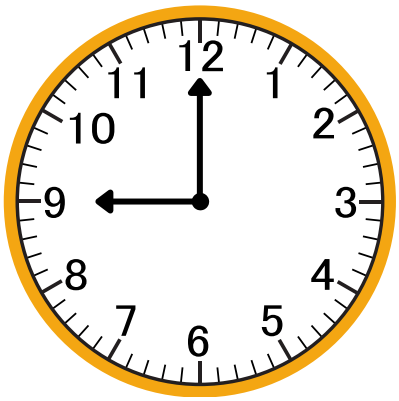

9:00

©meandmath.com

©meandmath.com