Name: **Grade:** **Score:**

Worksheet #1

MeandMath

WHAT TIME IS IT?

Learning goal: Students will learn to read and write time to the hour using an analog clock, identifying the position of the hour and minute hands.

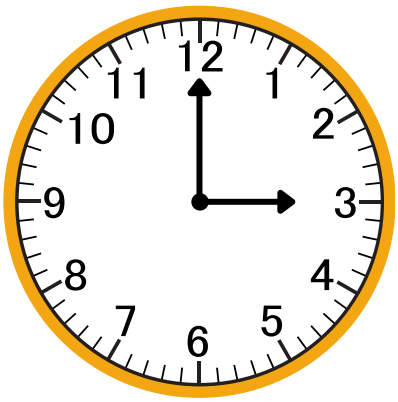

3:00

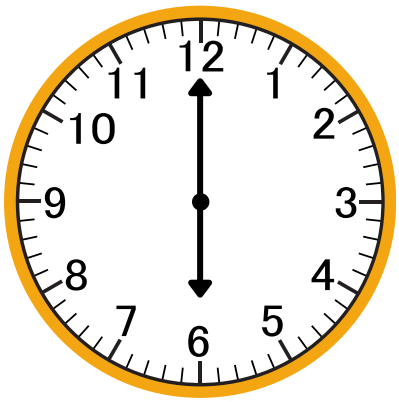

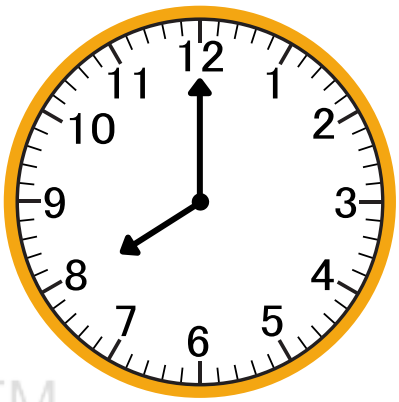

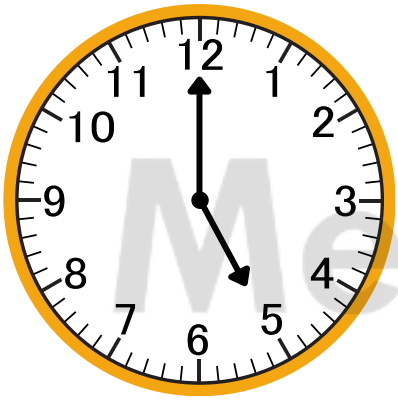

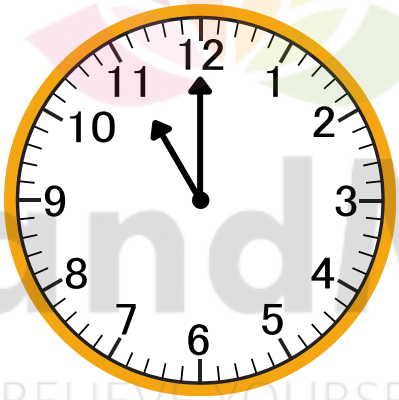

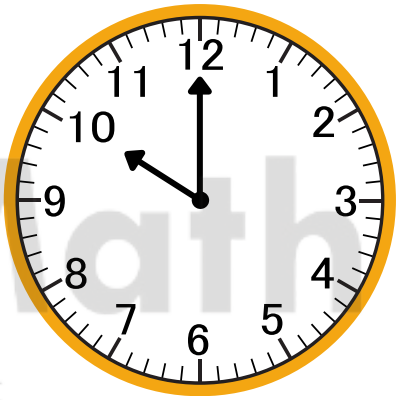

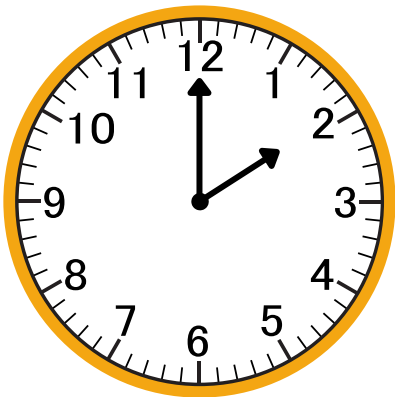

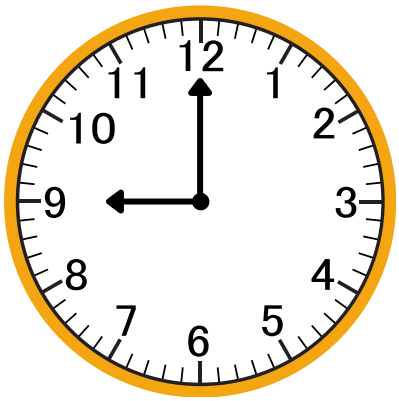

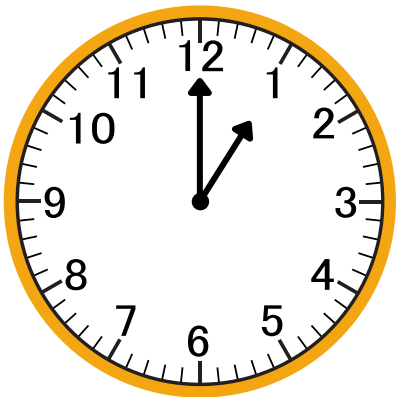

©meandmath.com

©meandmath.com

Name: **Grade:** **Score:**

Worksheet #1(Answers)

MeandMath

WHAT TIME IS IT?

Learning goal: Students will learn to read and write time to the hour using an analog clock, identifying the position of the hour and minute hands.

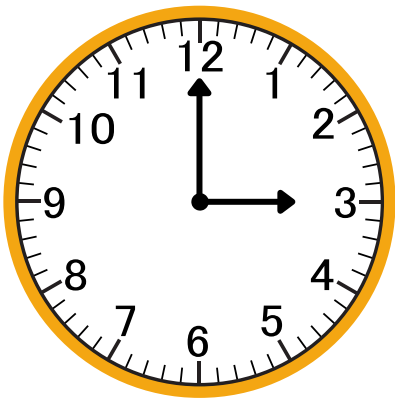

3:00

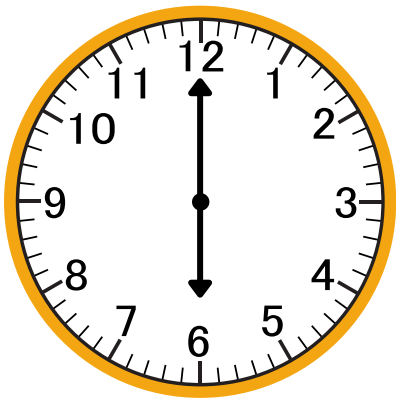

6:00

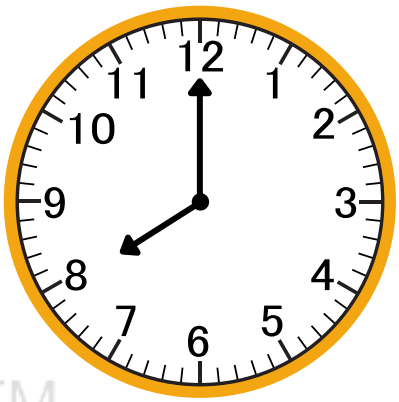

8:00

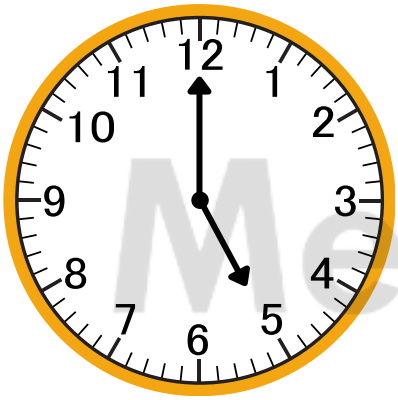

5:00

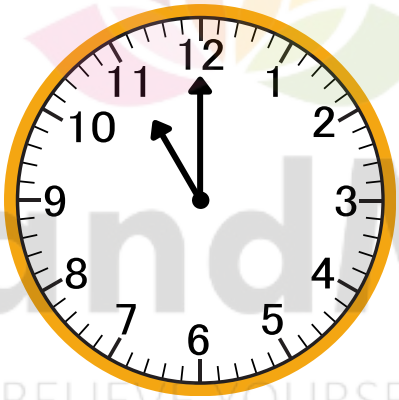

11:00

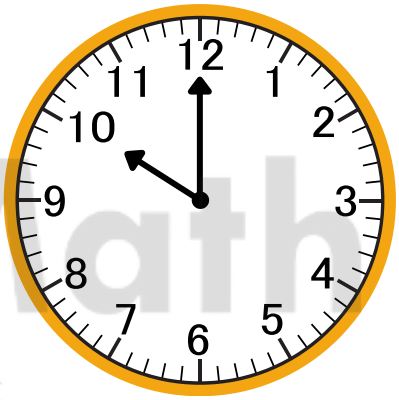

10:00

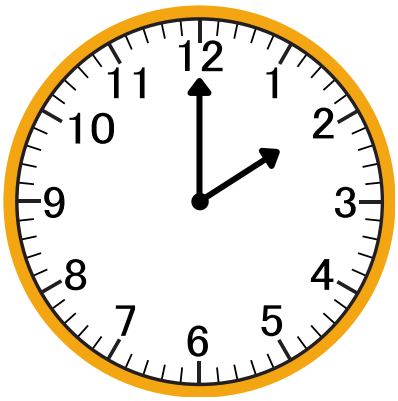

2:00

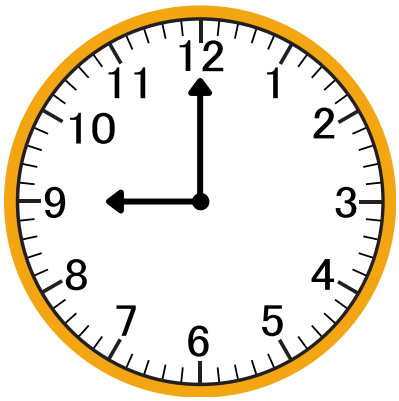

9:00

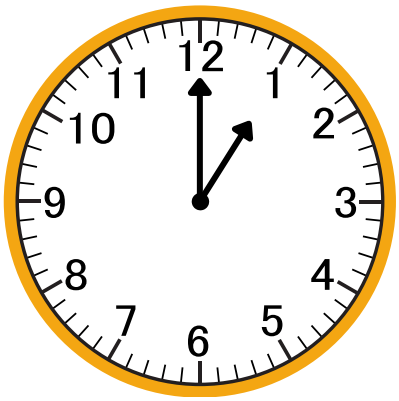

1:00

©meandmath.com

©meandmath.com