Name: **Grade:** **Score:**

Worksheet #5

SHORT OR TALL

Learning goal: Students will identify whether an object's height is better described as short or tall by observing its size.

Tick the taller one.

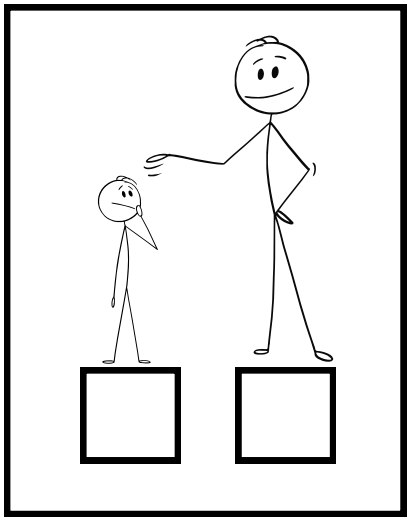

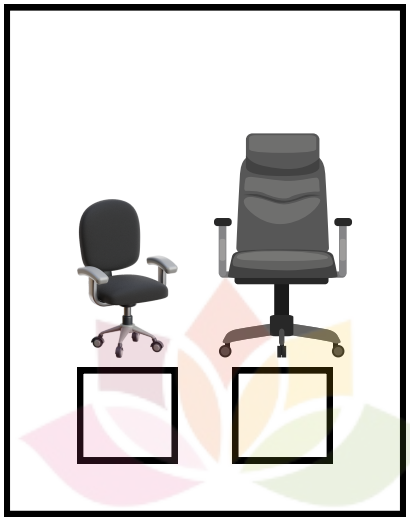

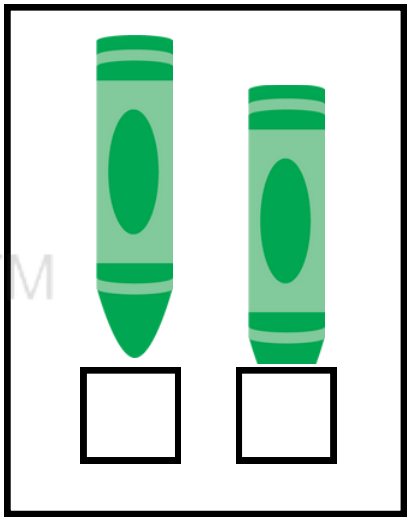

Tick the shorter one.

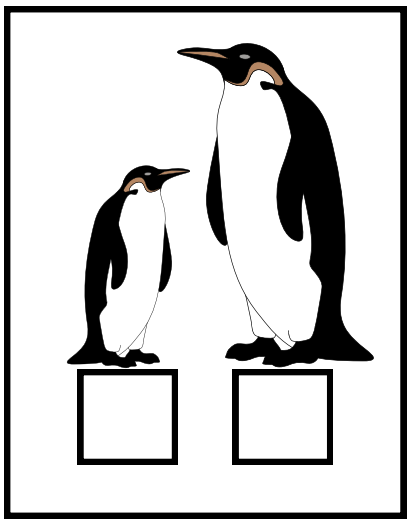

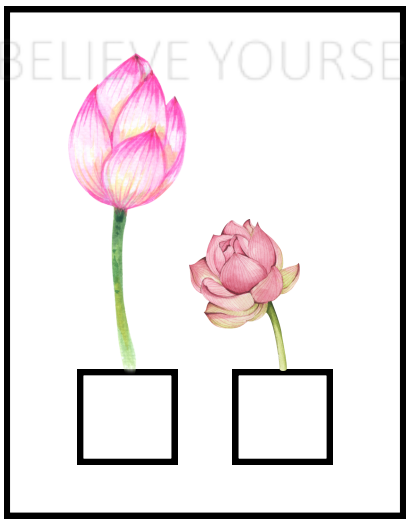

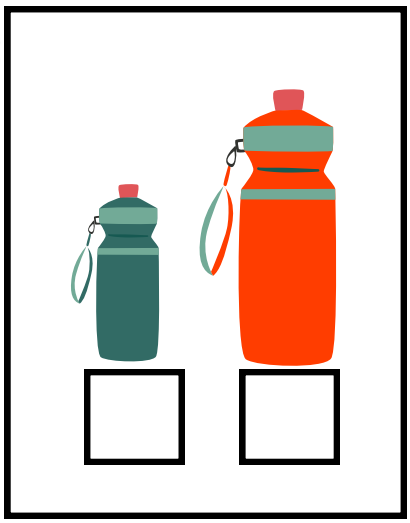

©meandmath.com

©meandmath.com

Name: **Grade:** **Score:**

Worksheet #5(Answers)

SHORT OR TALL

Learning goal: Students will identify whether an object's height is better described as short or tall by observing its size.

Tick the taller one.

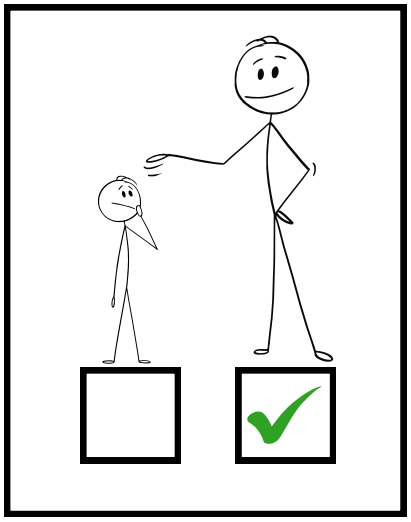

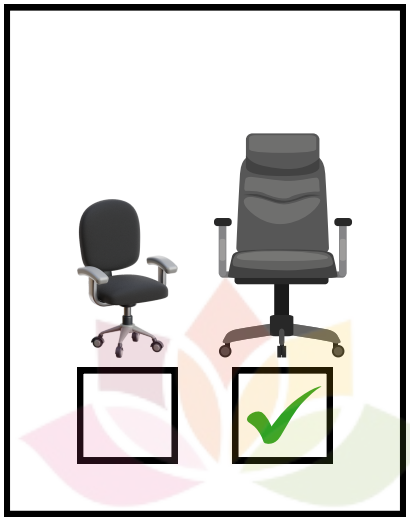

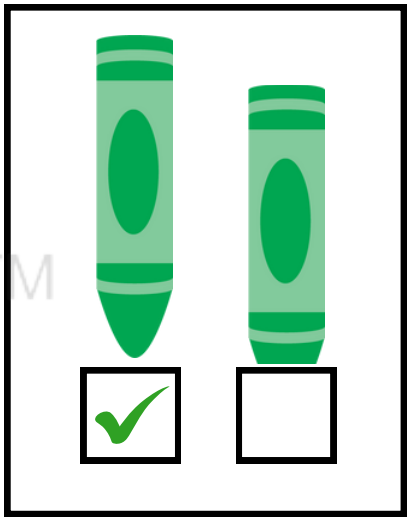

Tick the shorter one.

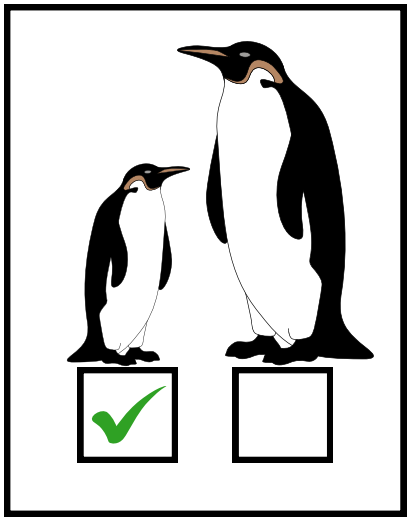

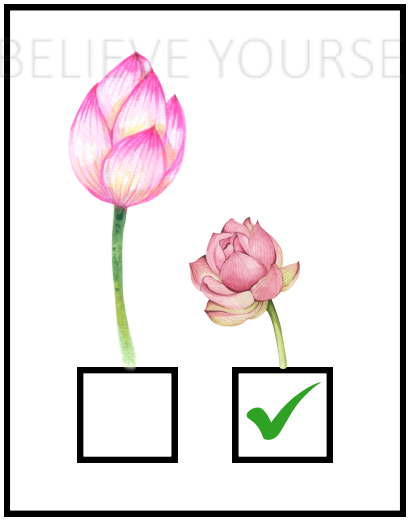

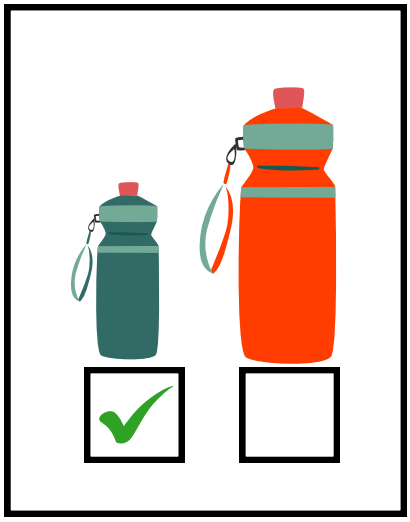

©meandmath.com

©meandmath.com