

Name: _____

Grade: _____

Score: _____

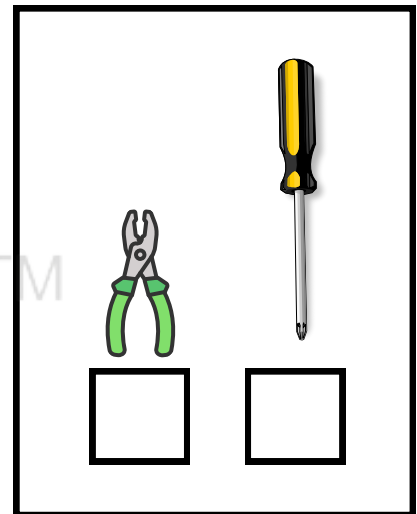

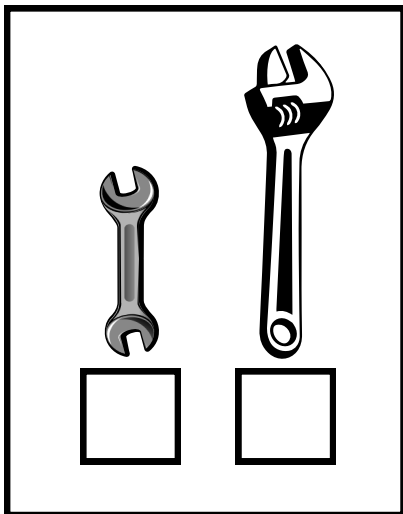
Worksheet #2






SHORT OR TALL

Learning goal: Students will identify whether an object's height is better described as short or tall by observing its size.

Tick the taller one.



Tick the shorter one.



Name: _____

Grade: _____

Score: _____

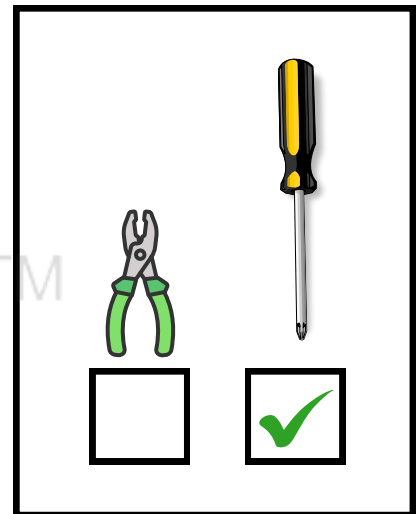

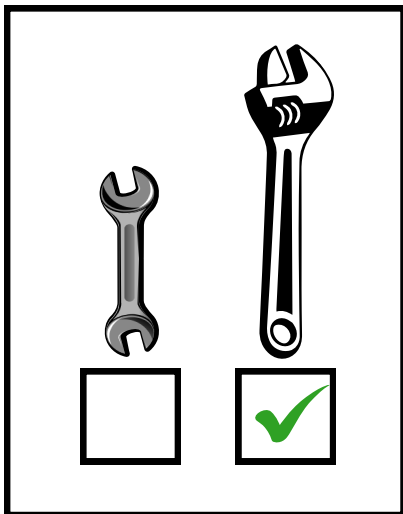
Worksheet #2(Answers)



SHORT OR TALL

Learning goal: Students will identify whether an object's height is better described as short or tall by observing its size.

Tick the taller one.



Tick the shorter one.

