Name: **Grade:** **Score:**

Worksheet #4

MeandMath

Regular and Irregular shapes

Learning goals: Students will be able to identify and differentiate between regular and irregular shapes.

Tick the Regular and cross the irregular shapes.

Shapes	Regular	irregular
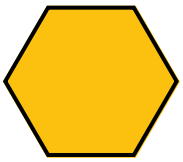		
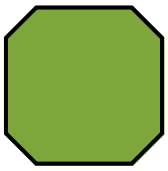		
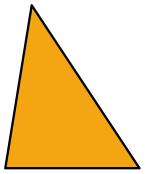		
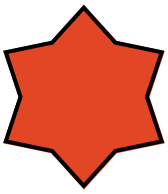		
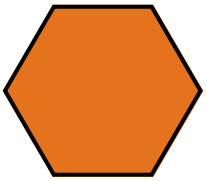		
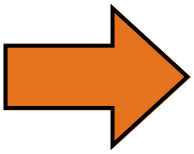		
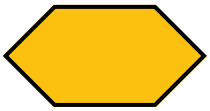		

MeandMath
BELIEVE YOURSELF

Name: **Grade:** **Score:**

Worksheet #4(Answers)

MeandMath

Regular and Irregular shapes

Learning goals: Students will be able to identify and differentiate between regular and irregular shapes.

Tick the Regular and cross the irregular shapes.

Shapes	Regular	irregular
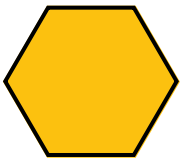	✓	
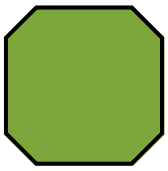		✗
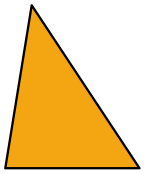		✗
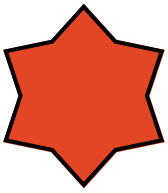	✓	
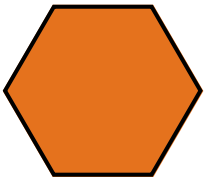	✓	
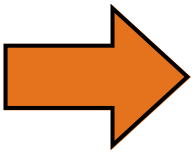		✗
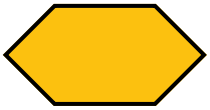		✗

MeandMath
BELIEVE YOURSELF