Name: **Grade:** **Score:**

Worksheet #4

LONG OR SHORT

Learning goal: Students will identify whether an object's height is better described as long or short by observing its size.

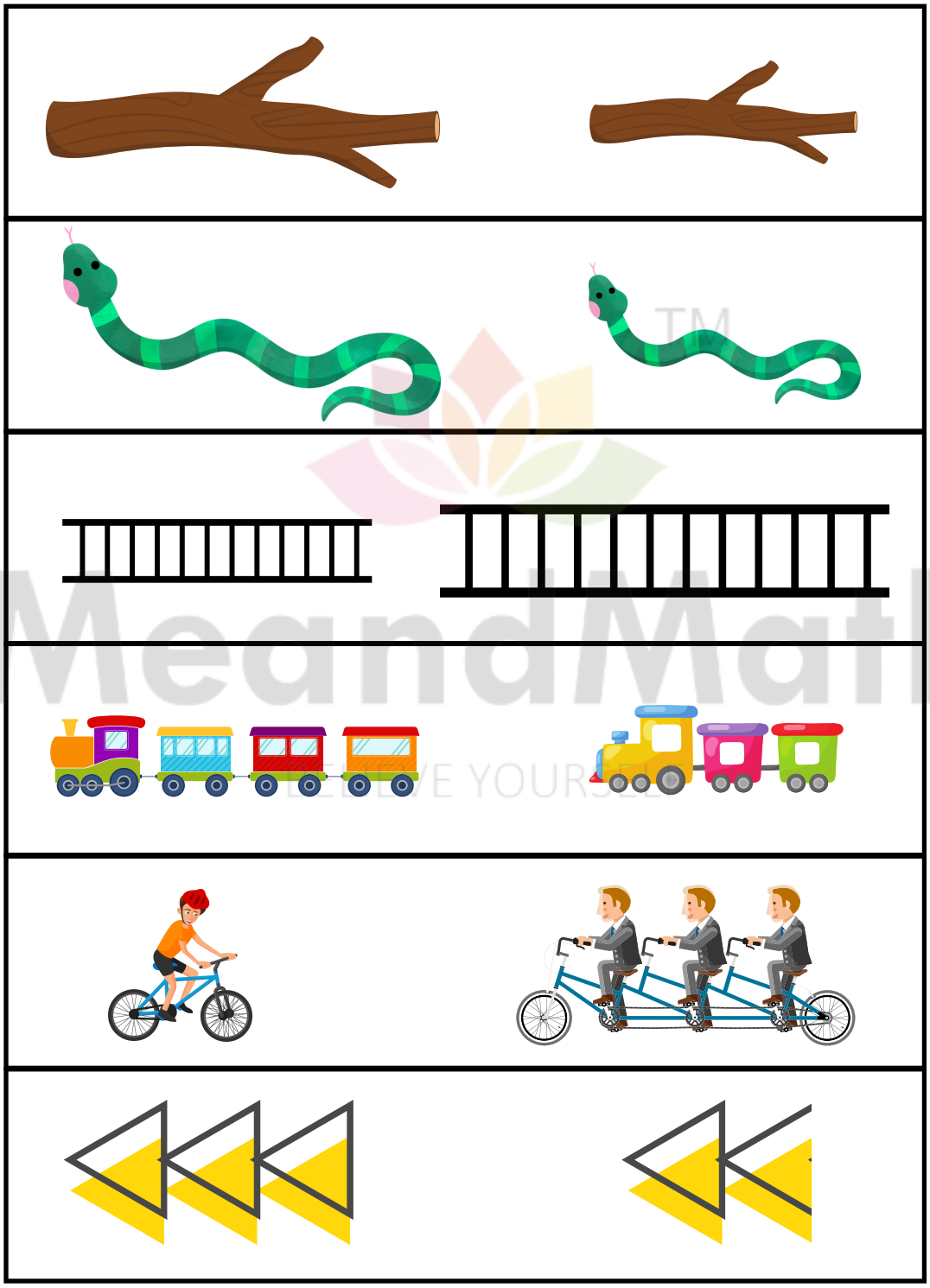

Instructions: Tick the longest object by comparing their sizes.

©meandmath.com

©meandmath.com

Name: **Grade:** **Score:**

Worksheet #4(Answers)

MeandMath

LONG OR SHORT

Learning goal: Students will identify whether an object's height is better described as long or short by observing its size.

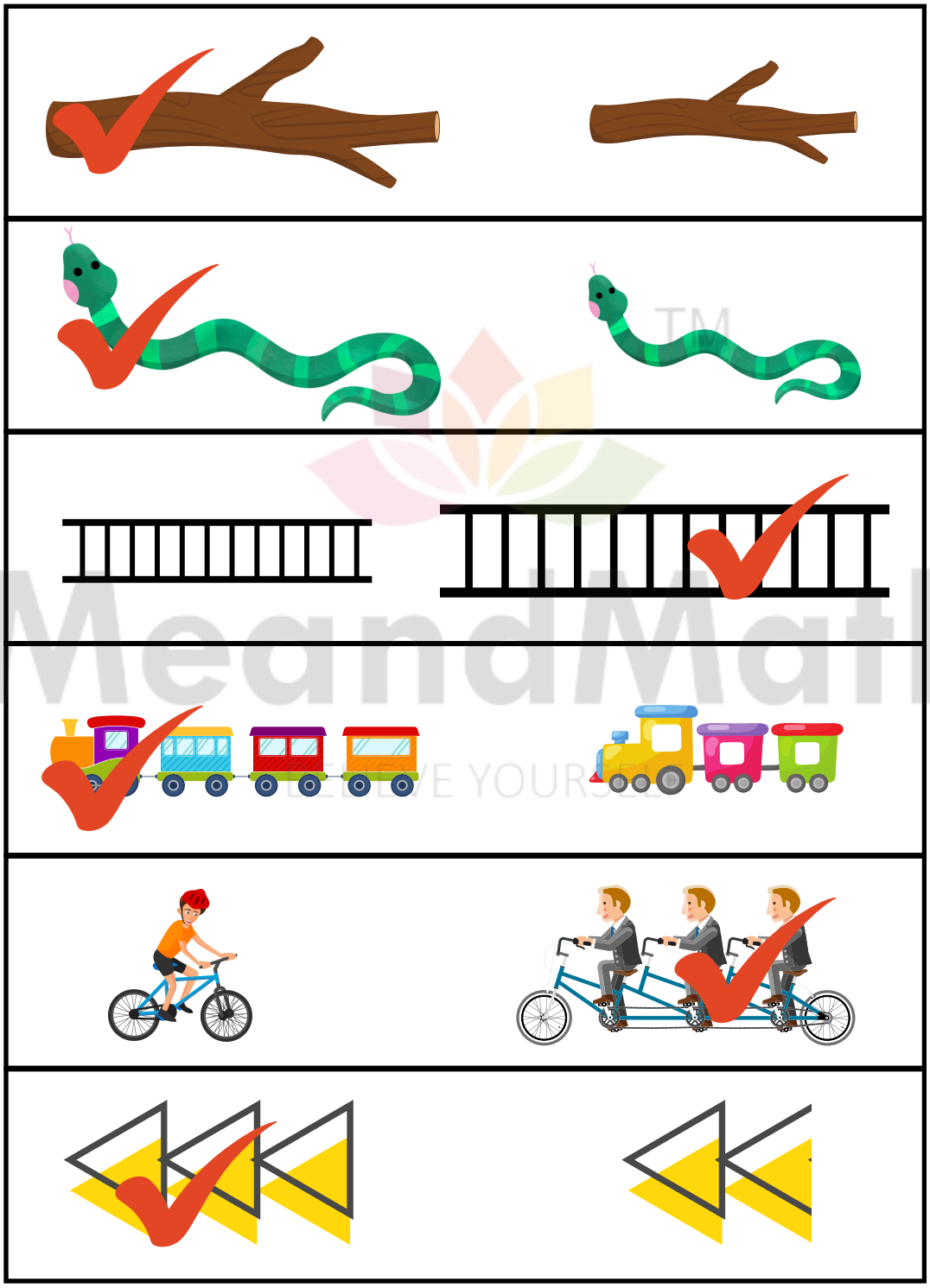

Instructions: Tick the longest object by comparing their sizes.

©meandmath.com

©meandmath.com