Name: **Grade:** **Score:**

Worksheet #2

MeandMath

KILOGRAMS OR GRAMS

Learning goal: Students will identify whether an object's weight is better described in kilograms or grams by looking at the object.

Instructions: Tick the correct unit of measurement.

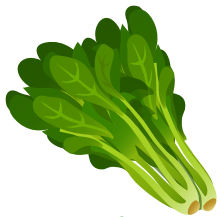

150 g ✓ 5 kg

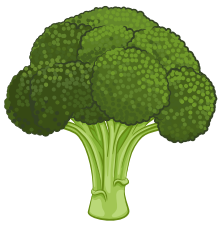

50 g 50 kg

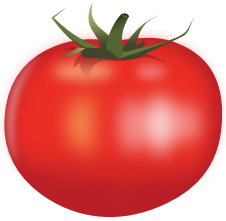

200 g 200 kg

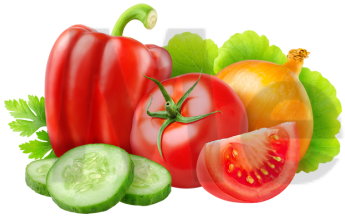

4 g 4 kg

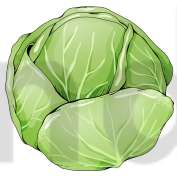

250 g 250 kg

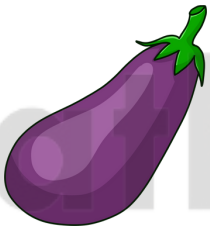

300 g 300 kg

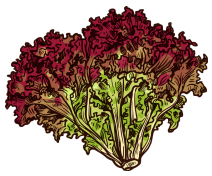

80 g 8 kg

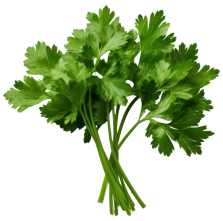

60 g 6 kg

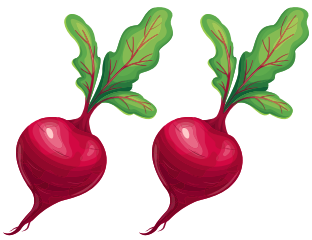

750 g 750 kg

©meandmath.com

©meandmath.com

Name: **Grade:** **Score:**

Worksheet #2(Answers)

MeandMath

KILOGRAMS OR GRAMS

Learning goal: Students will identify whether an object's weight is better described in kilograms or grams by looking at the object.

Instructions: Tick the correct unit of measurement.

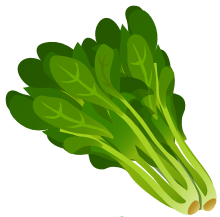

150 g ✓ 5 kg

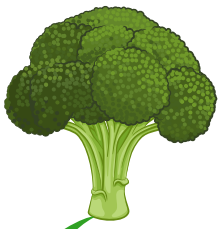

50 g ✓ 50 kg

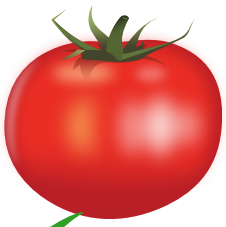

200 g ✓ 200 kg

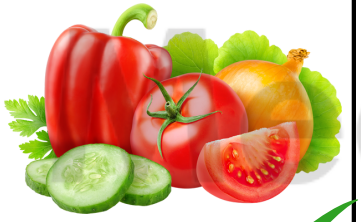

4 g 4 kg ✓

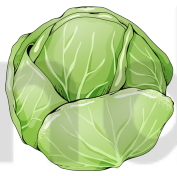

250 g ✓ 250 kg

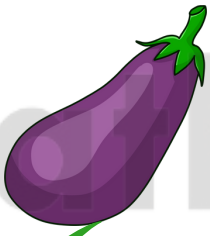

300 g ✓ 300 kg

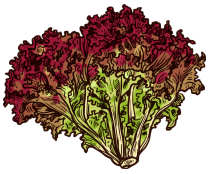

80 g ✓ 8 kg

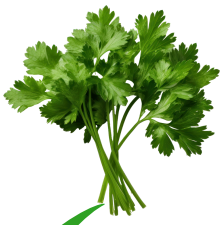

60 g ✓ 6 kg

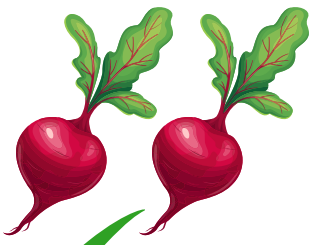

750 g ✓ 750 kg

©meandmath.com

©meandmath.com