Name: **Grade:** **Score:**

Worksheet #1

MeandMath

KILOGRAMS OR GRAMS

Learning goal: Students will identify whether an object's weight is better described in kilograms or grams by looking at the object.

Instructions: Tick the correct unit of measurement.

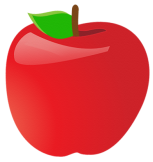

150 g ✓ 5 kg

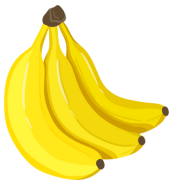

450 g 15 kg

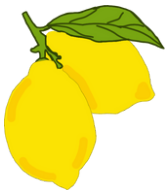

110 g 11 kg

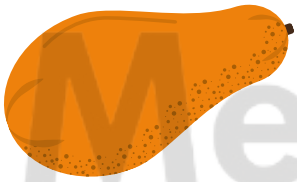

2 g 2 kg

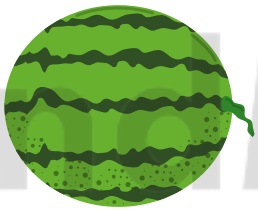

3 g 3 kg

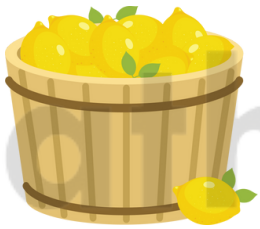

10 g 10 kg

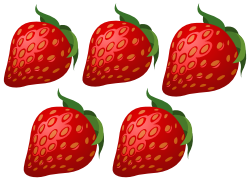

80 g 80 kg

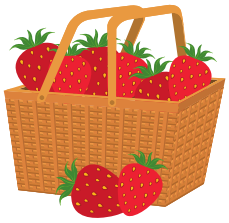

60 g 6 kg

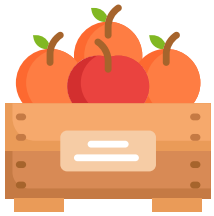

10 g 10 kg

©meandmath.com

©meandmath.com

Name: **Grade:** **Score:**

Worksheet #1(Answers)

MeandMath

KILOGRAMS OR GRAMS

Learning goal: Students will identify whether an object's weight is better described in kilograms or grams by looking at the object.

Instructions: Tick the correct unit of measurement.

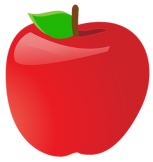

150 g ✓ 5 kg

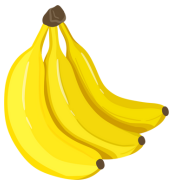

450 g ✓ 15 kg

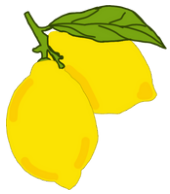

110 g ✓ 11 kg

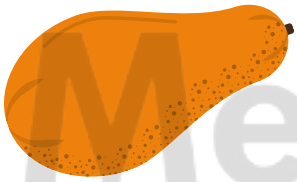

2 g 2 kg ✓

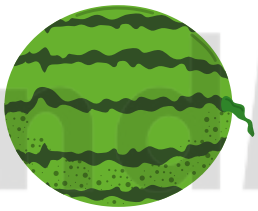

3 g 3 kg ✓

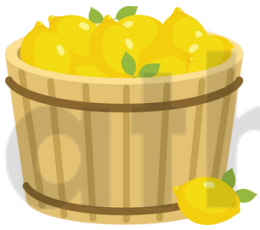

10 g 10 kg ✓

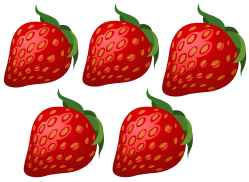

80 g ✓ 80 kg

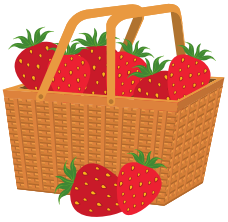

60 g 6 kg ✓

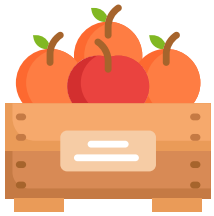

10 g 10 kg ✓

©meandmath.com

©meandmath.com