Name: **Grade:** **Score:**

Worksheet #5

MeandMath

Ten-frames Addition

Learning goal: Students will count the counters in the ten-frames and add to find the sum and write the addition sentence.

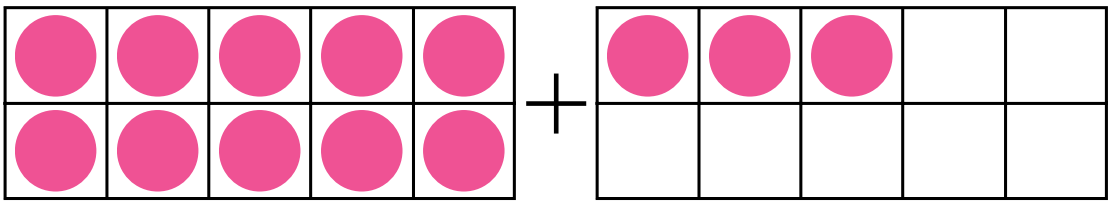

10+3 = 13

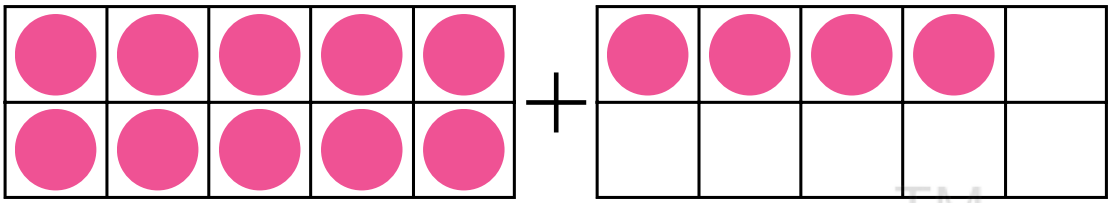

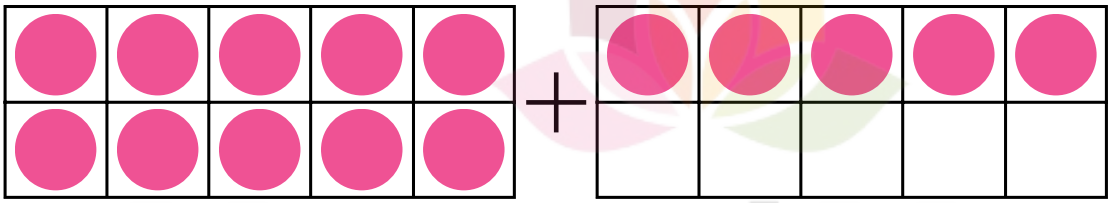

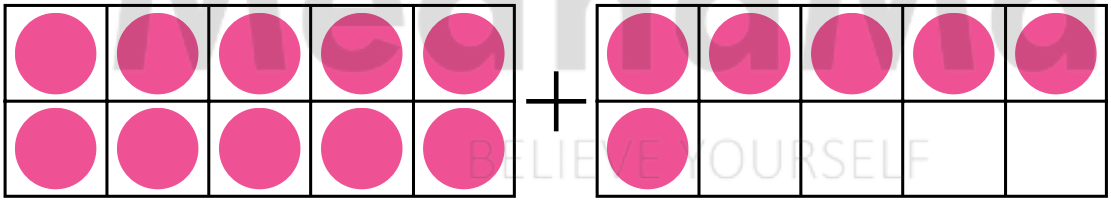

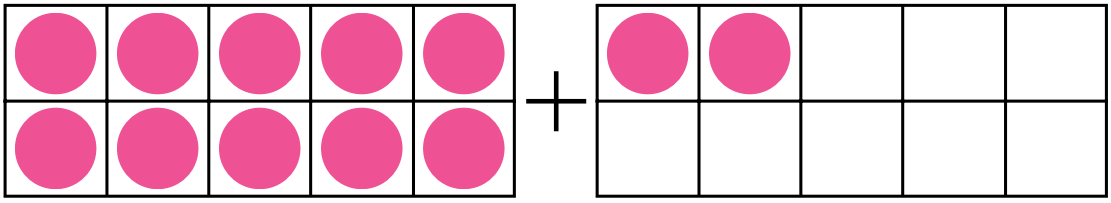

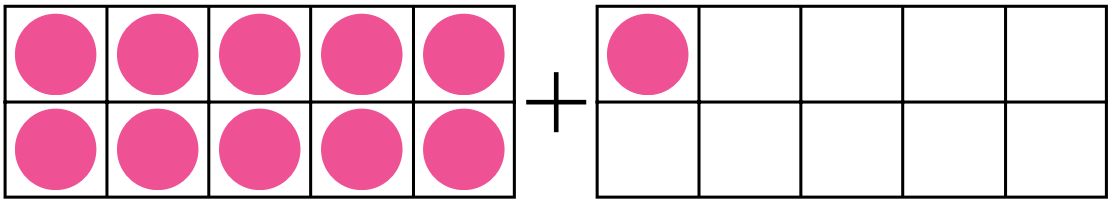

©meandmath.com

©meandmath.com

Name: **Grade:** **Score:**

Worksheet #5(Answer)

MeandMath

Ten-frames Addition

Learning goal: Students will count the counters in the ten-frames and add to find the sum and write the addition sentence.

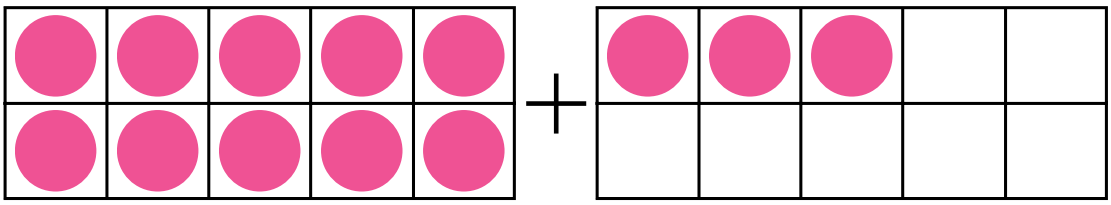

10+3 = 13

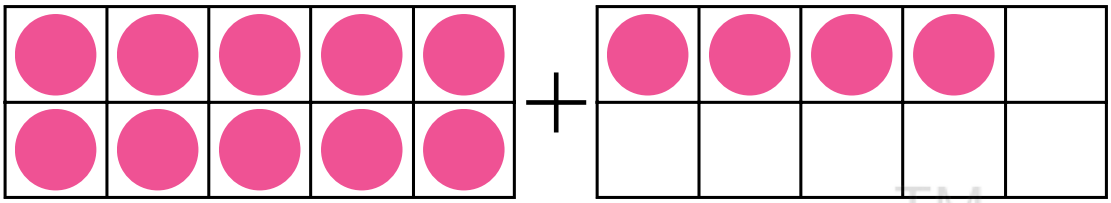

10+4 = 14

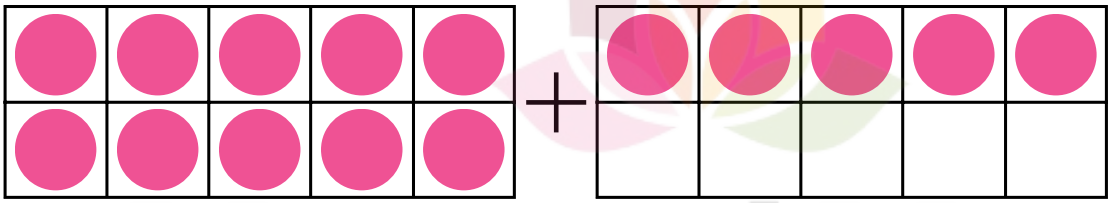

10+5 = 15

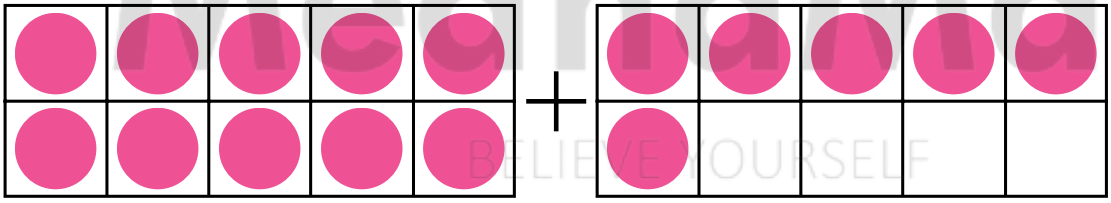

10+6 = 16

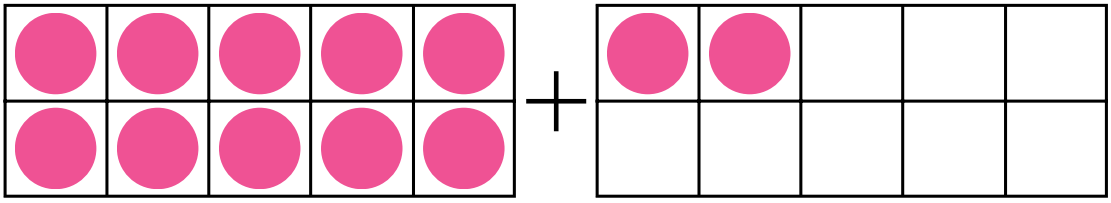

10+2 = 12

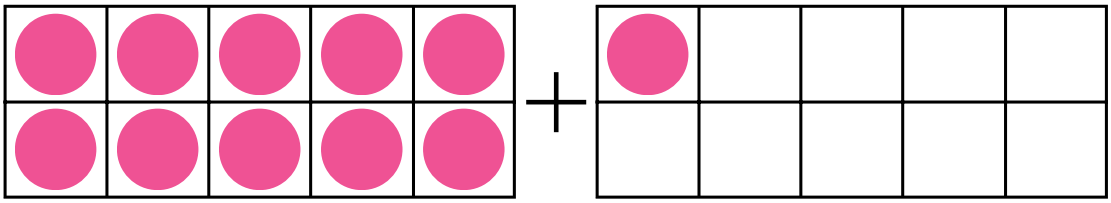

10+1 = 11

©meandmath.com

©meandmath.com