Name: **Grade:** **Score:**

Worksheet #1

Ten-frames Addition

Learning goal: Students will use ten-frames to understand number bonds under 20, practice addition, and write corresponding equations to strengthen number sense.

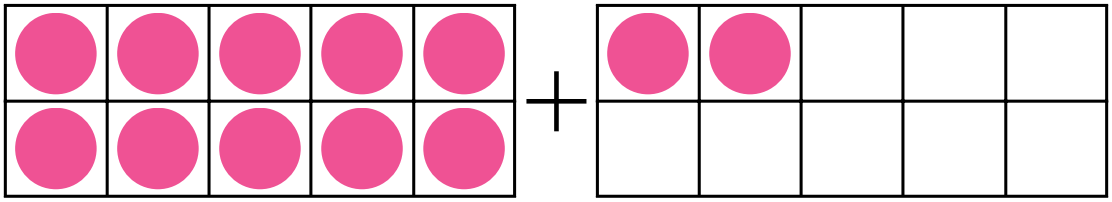

10+2 = 12

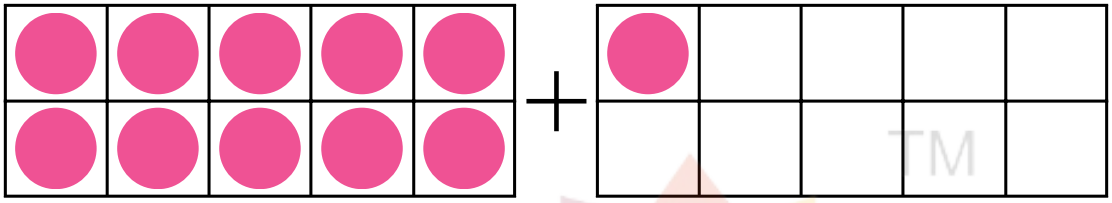

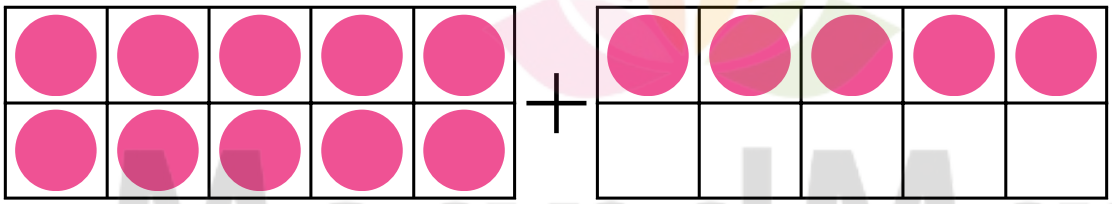

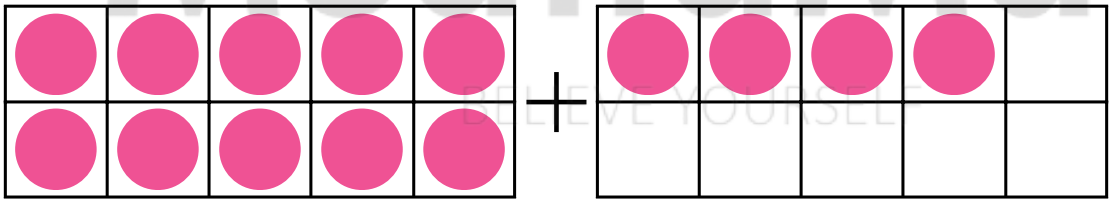

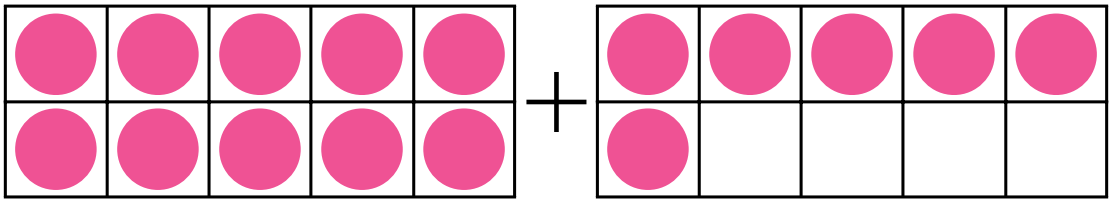

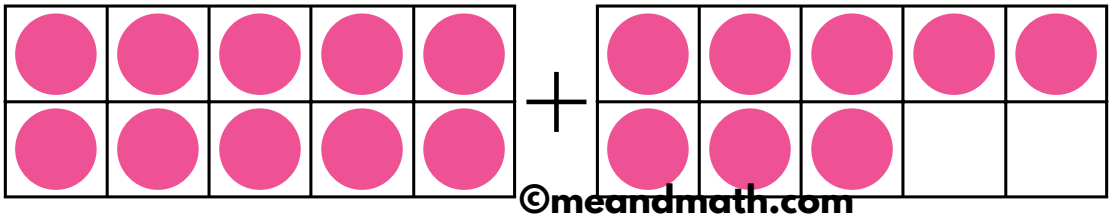

©meandmath.com

©meandmath.com

Name: **Grade:** **Score:**

Worksheet #1(Answer)

MeandMath

Ten-frames Addition

Learning goal: Students will use ten-frames to understand number bonds under 20, practice addition, and write corresponding equations to strengthen number sense.

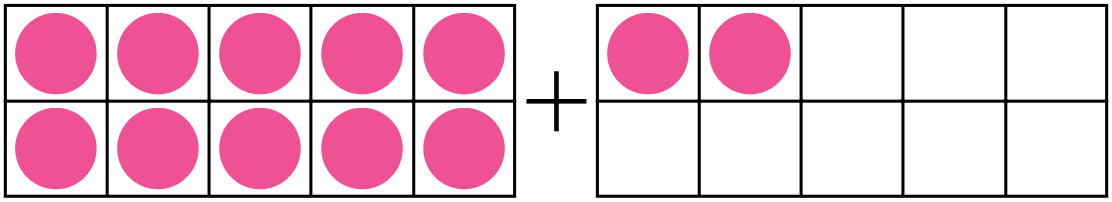

10+2 = 12

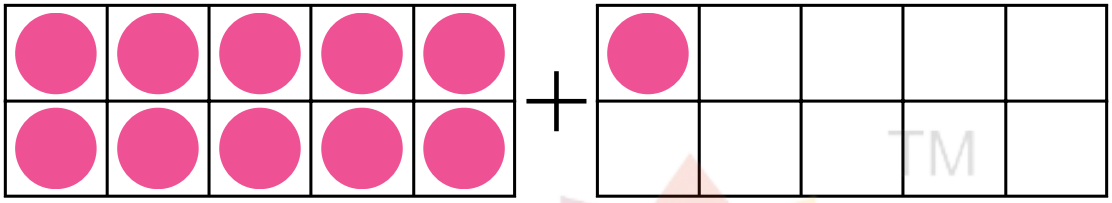

10+1 = 11

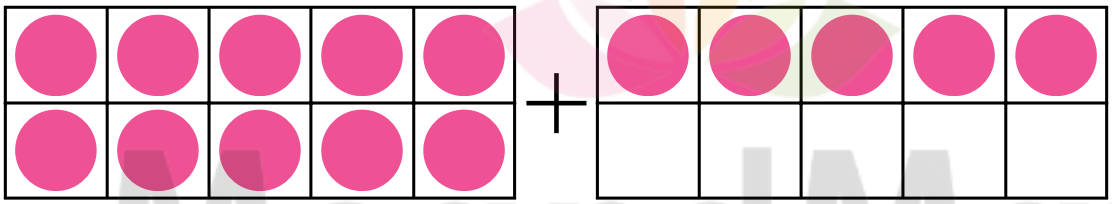

10+5 = 15

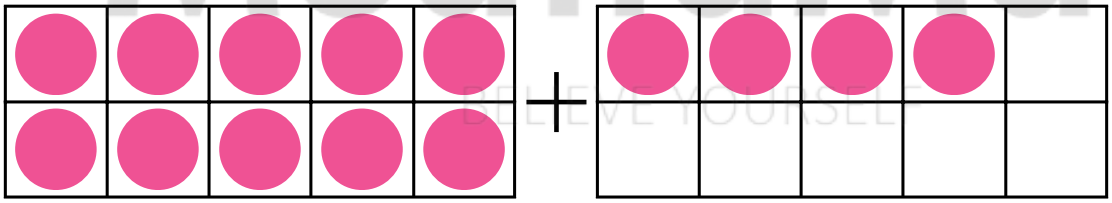

10+4 = 14

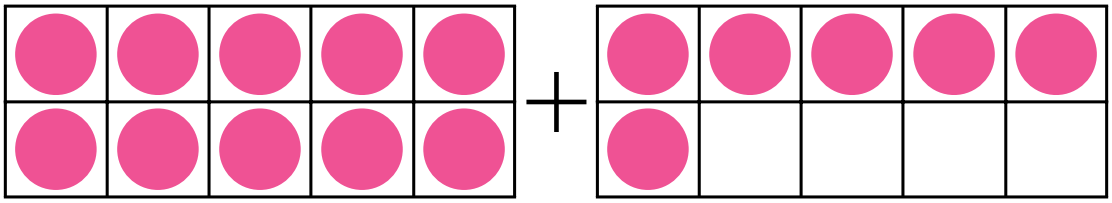

10+6 = 16

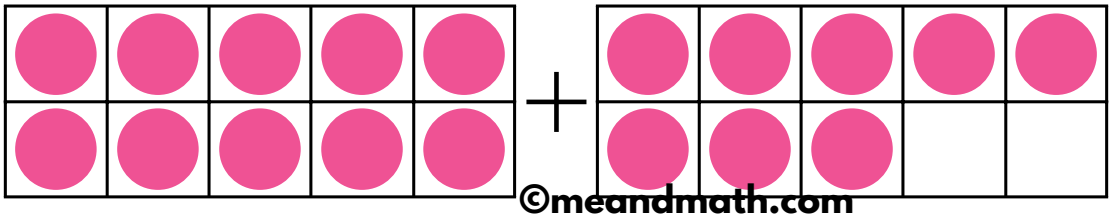

10+8 = 18

©meandmath.com

©meandmath.com