Name: **Grade:** **Score:**

Worksheet #3

MeandMath

GRAPHING

Learning goal: Students will be able to collect, count, represent, and interpret data using a pictorial bar graph.

Find and graph the items listed. Then answer the questions below.

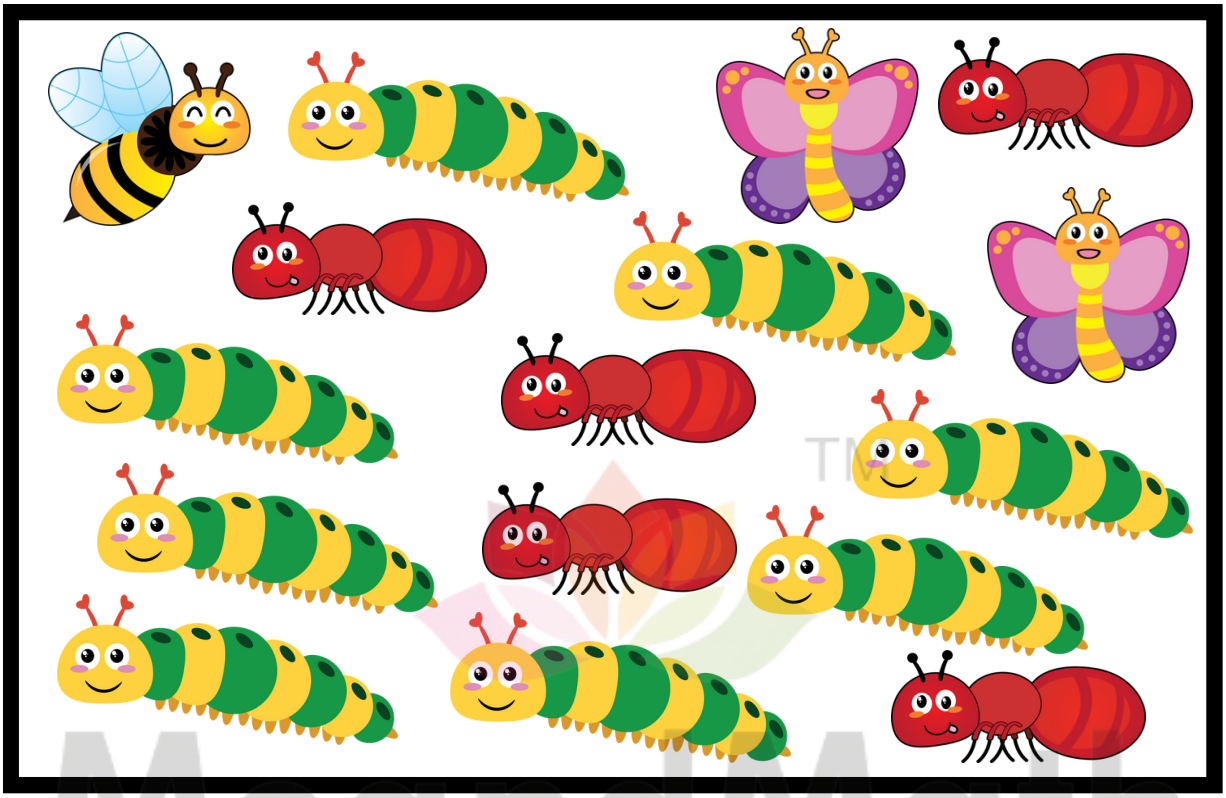

10				
9				
8				
7				
6				
5				
4				
3				
2				
1				

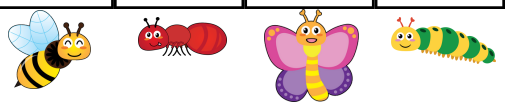

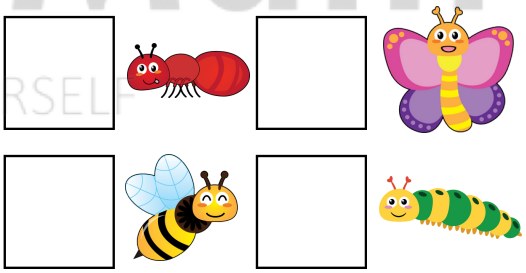

How many of each?

Which item did you find the most of?

_____

Which item did you find the least of?

_____

MeandMath BELIEVE YOURSELF

Name: **Grade:** **Score:**

Worksheet #3(Answers)

MeandMath

GRAPHING

Learning goal: Students will be able to collect, count, represent, and interpret data using a pictorial bar graph.

Find and graph the items listed. Then answer the questions below.

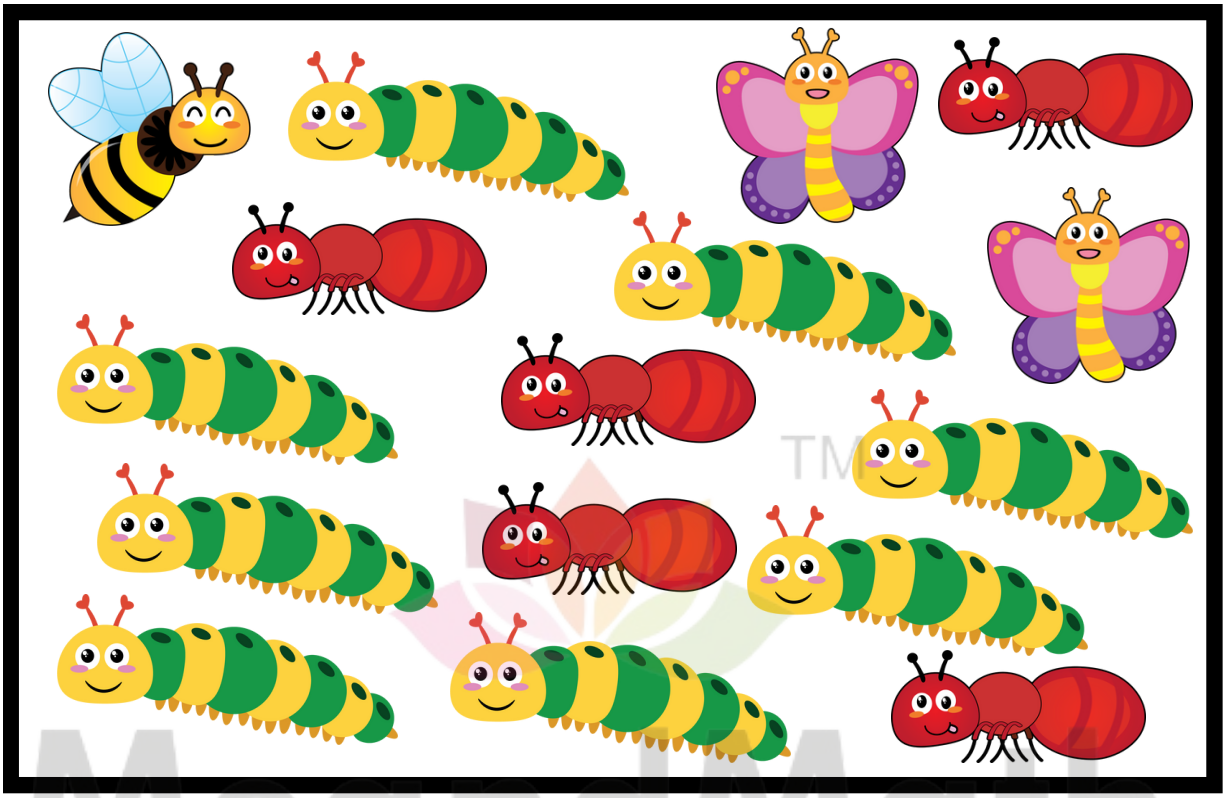

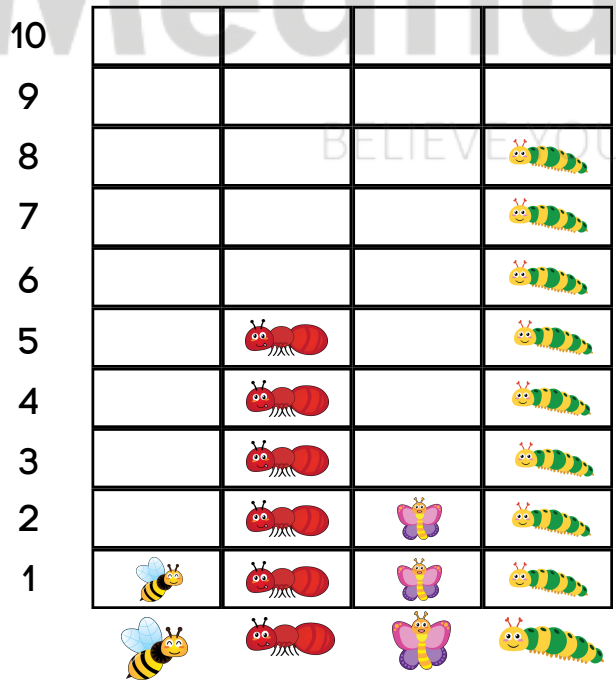

How many of each?

5 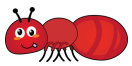

2 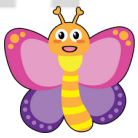

1 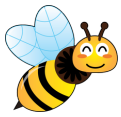

8 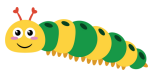

Which item did you find the most of?

Caterpillar

Which item did you find the least of?

Honeybee

MeandMath BELIEVE YOURSELF