Name: **Grade:** **Score:**

Worksheet #1

MeandMath

GRAPHING

Learning goal: Students will be able to collect, count, represent, and interpret data using a pictorial bar graph.

Find and graph the items listed. Then answer the questions below.

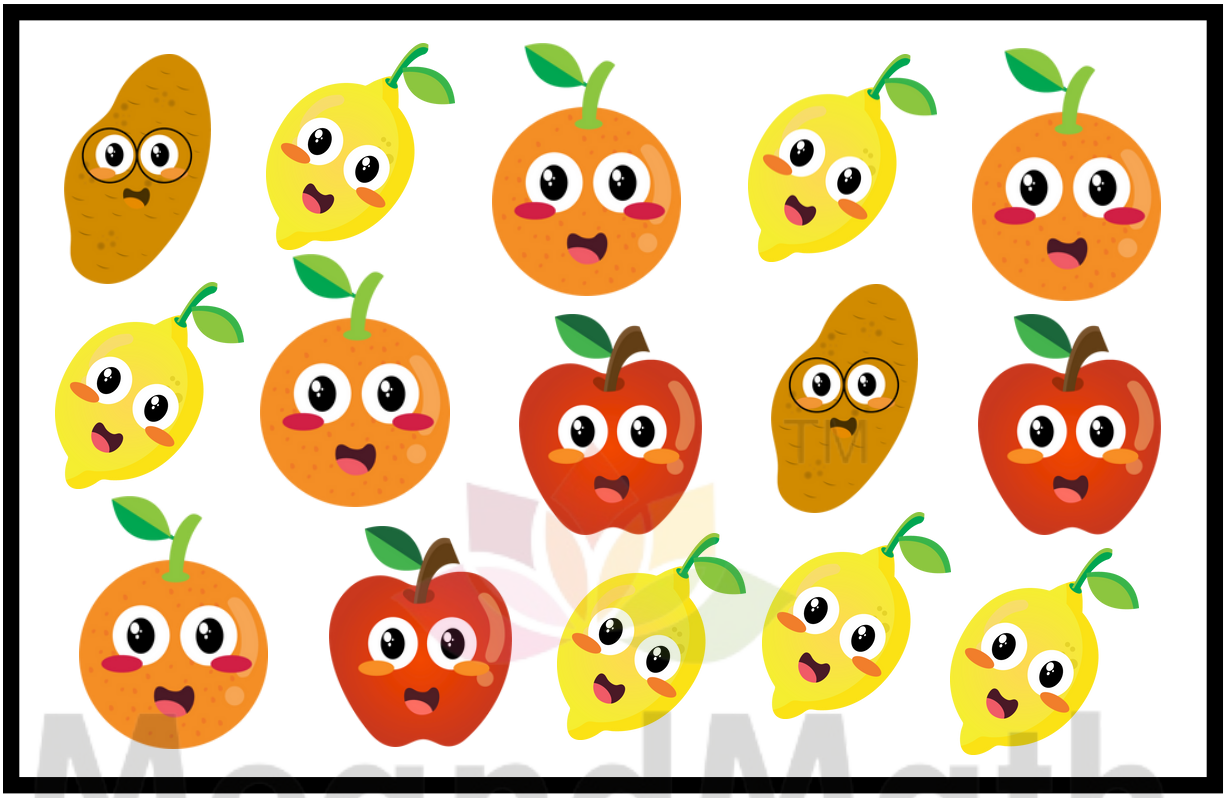

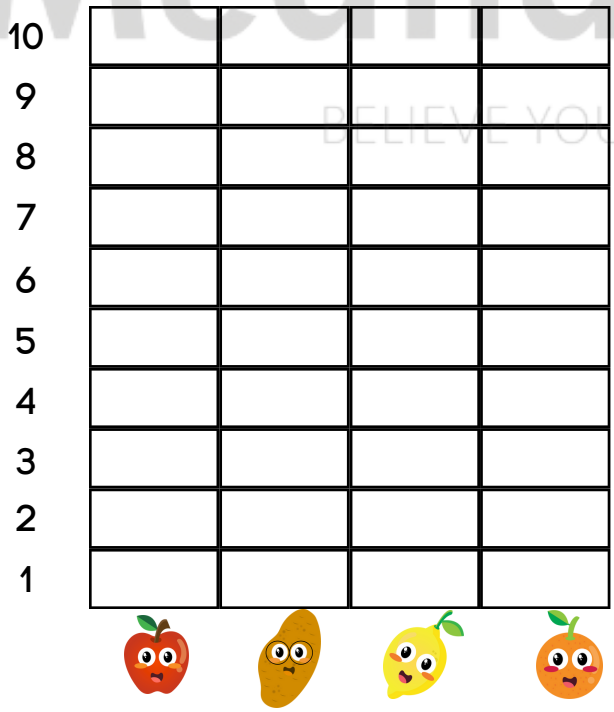

How many of each?

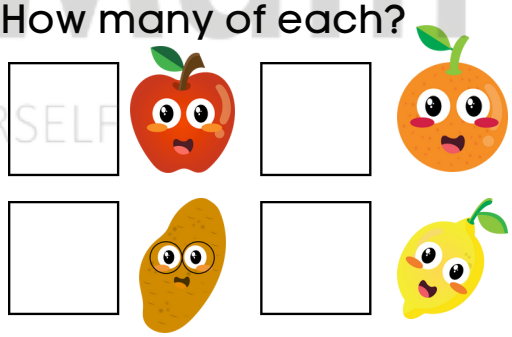

Which item did you find the most of?

_____

Which item did you find the least of?

_____

MeandMath BELIEVE YOURSELF

Name: **Grade:** **Score:**

Worksheet #1(Answers)

MeandMath

GRAPHING

Learning goal: Students will be able to collect, count, represent, and interpret data using a pictorial bar graph.

Find and graph the items listed. Then answer the questions below.

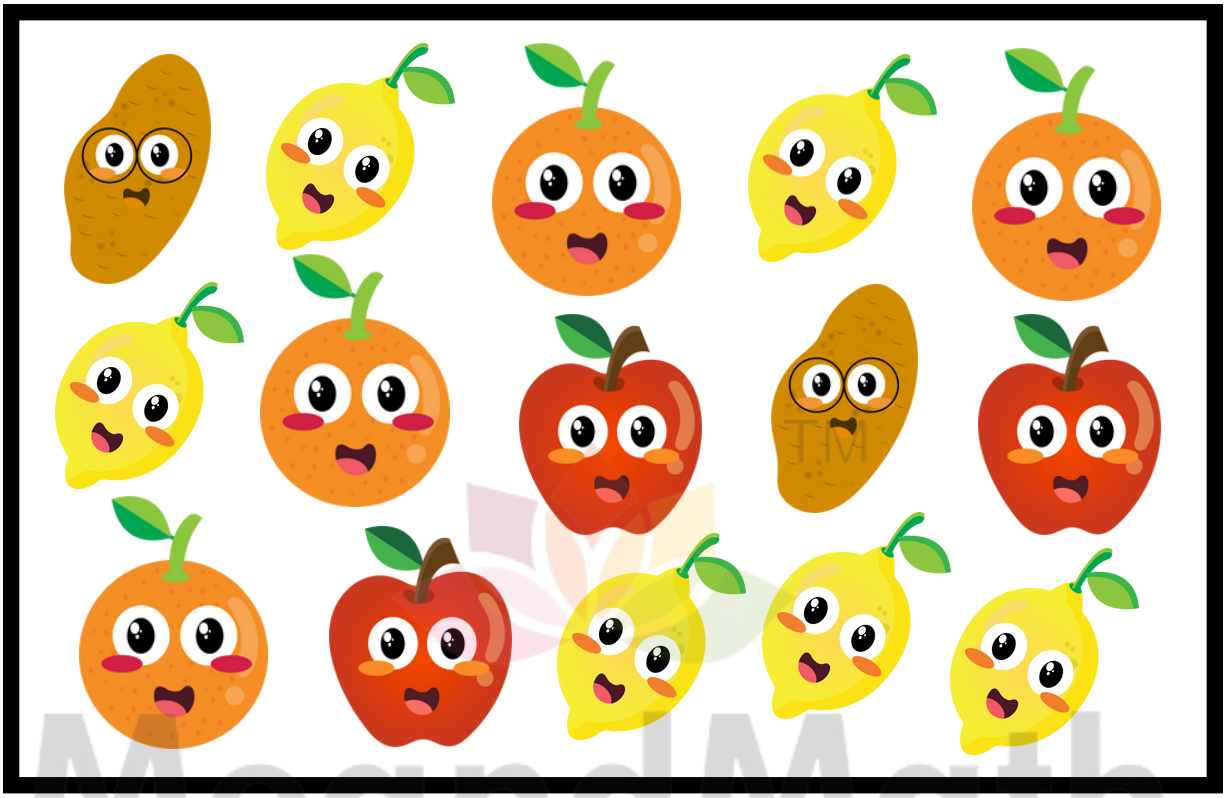

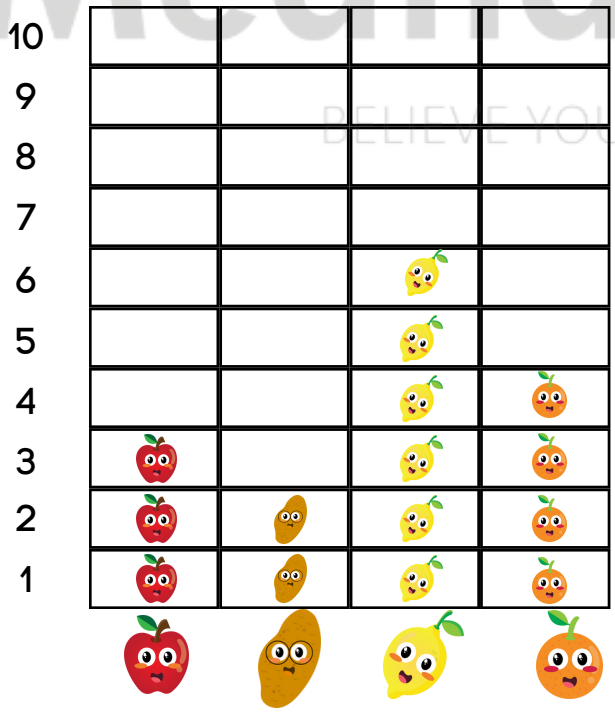

How many of each?

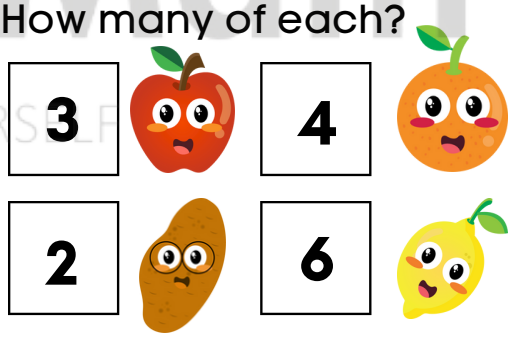

Which item did you find the most of?

Lemon

Which item did you find the least of?

Potato

MeandMath
BELIEVE YOURSELF