Name: **Grade:** **Score:**

Worksheet #5

MeandMath

Count and Graph

Learning goal: Students will be able to count objects, organize data, and represent it using a picture graph.

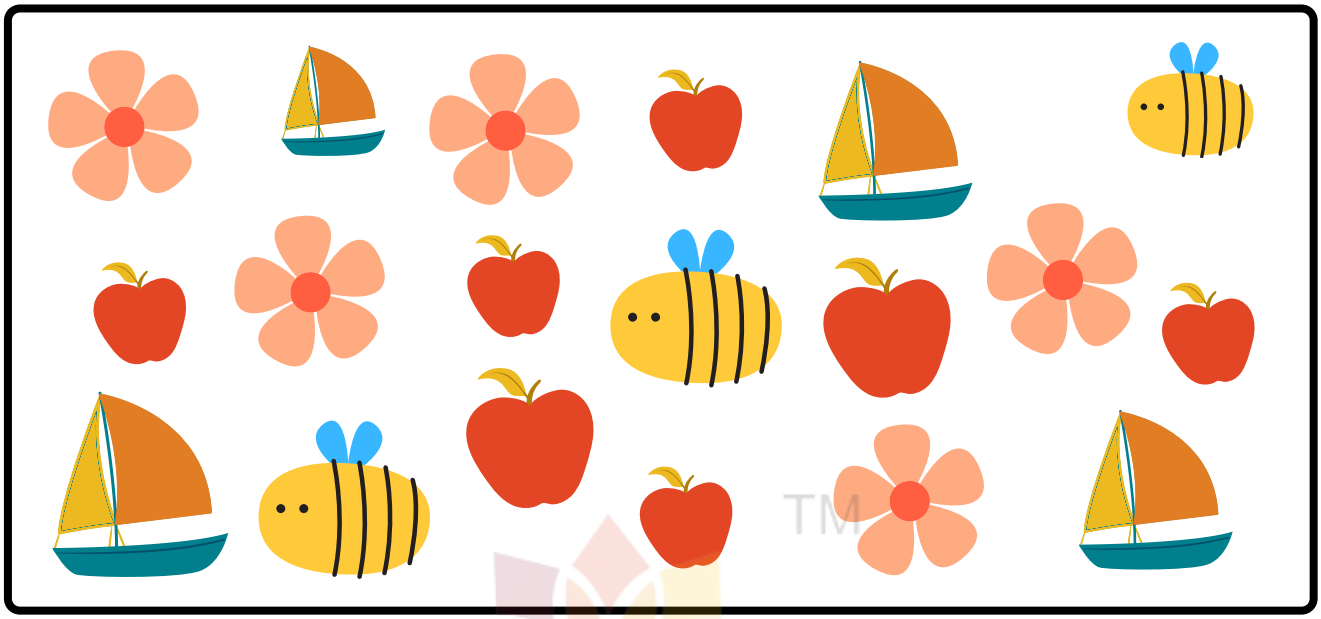

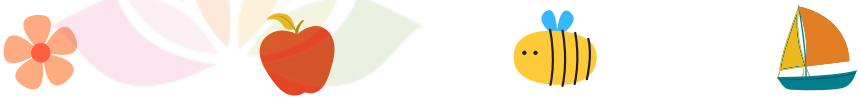

Count the number of each item, and complete the questions below:

1. Total number:

2. Write in tally marks:

3.

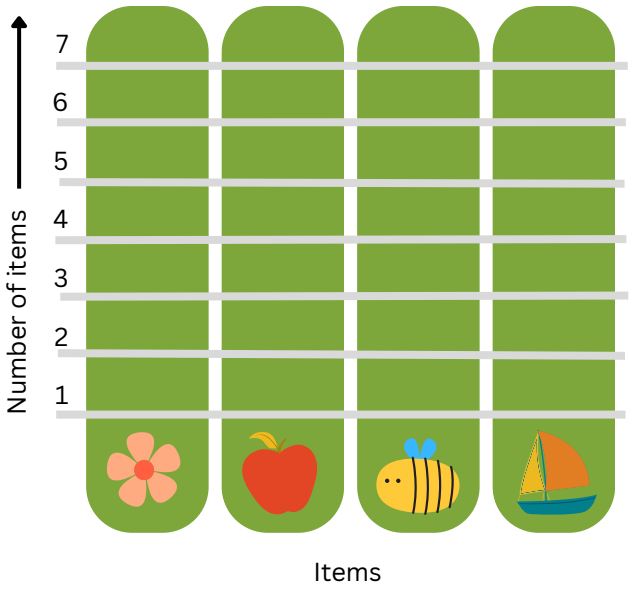

Complete the graph:

4. The most common item is:

5. The least common item is:

MeandMath
BELIEVE YOURSELF

Name: **Grade:** **Score:**

Worksheet #5(Answers)

MeandMath

Count and Graph

Learning goal: Students will be able to count objects, organize data, and represent it using a picture graph.

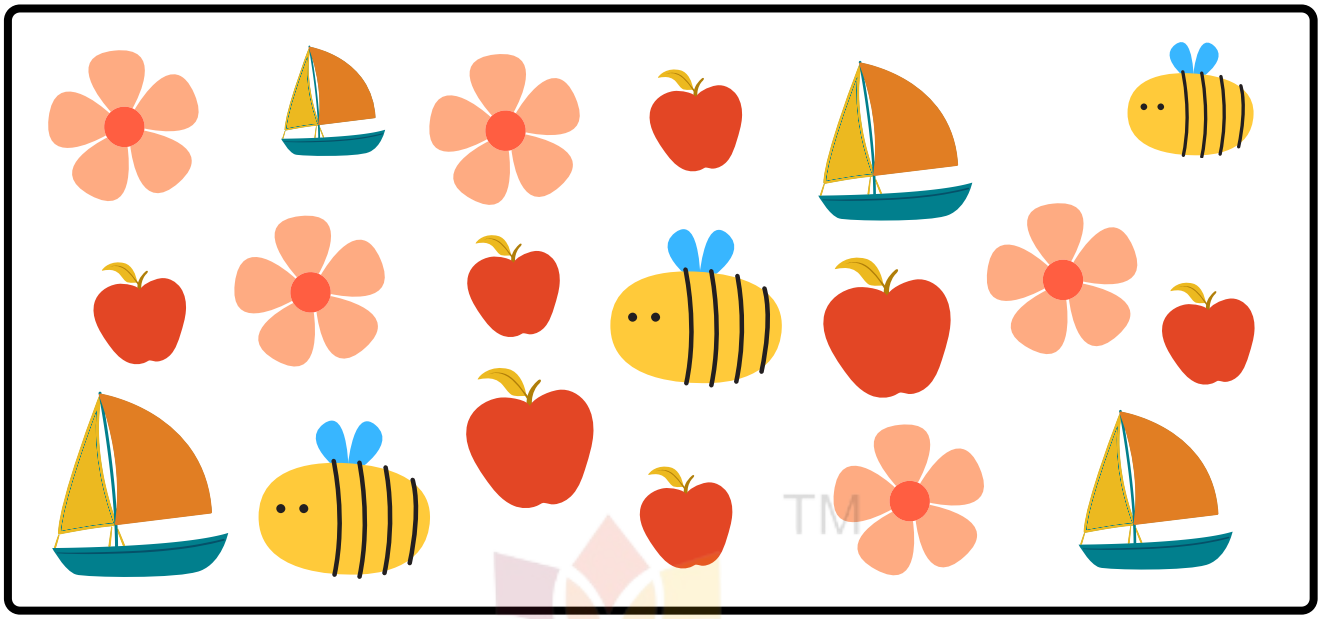

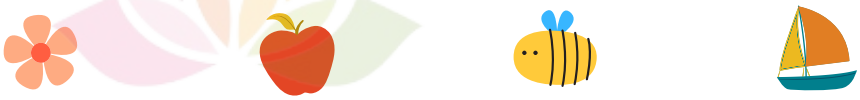

Count the number of each item, and complete the questions below:

1. Total number:	**5**	**7**	**3**	**4**
2. Write in tally marks:	𝍸	𝍸 ||	|||	||||

3.

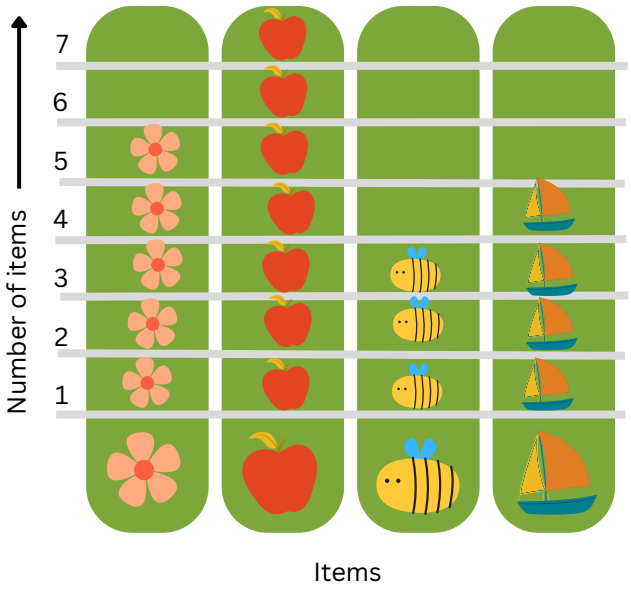

Complete the graph:

4. The most common item is:

Apple

5. The least common item is:

Honeybee

MeandMath BELIEVE YOURSELF