Fractions on a Number Line

Name: _____ Class: _____

Instruction: Write the fraction plotted by the star.

Part 1: Plotting fractions on a number line

A. What fraction is ☆ ? $\frac{\square}{\square}$

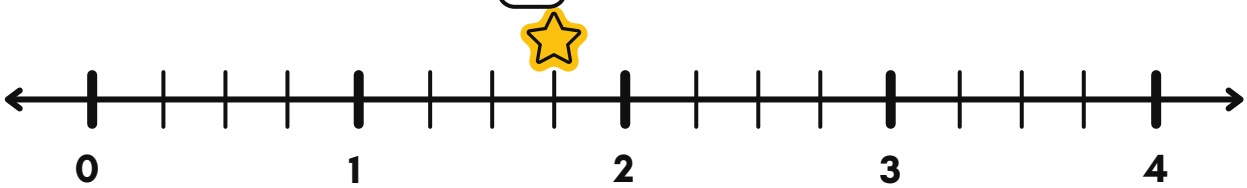

A. What fraction is ☆ ? $\frac{\square}{\square}$

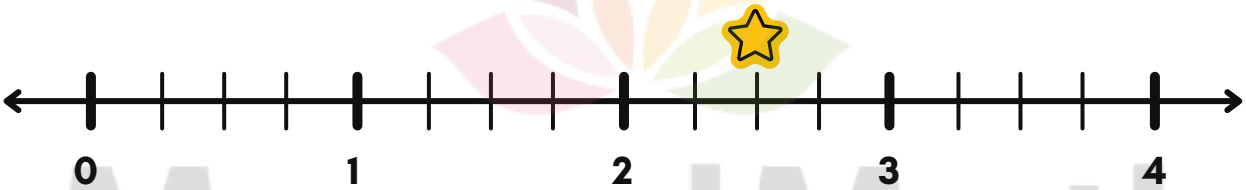

A. What fraction is ☆ ? $\frac{\square}{\square}$

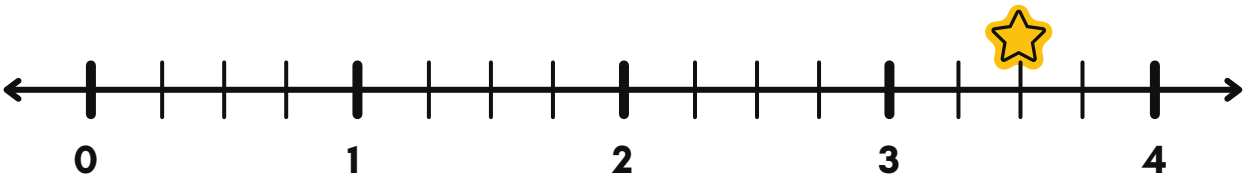

A. What fraction is ☆ ? $\frac{\square}{\square}$

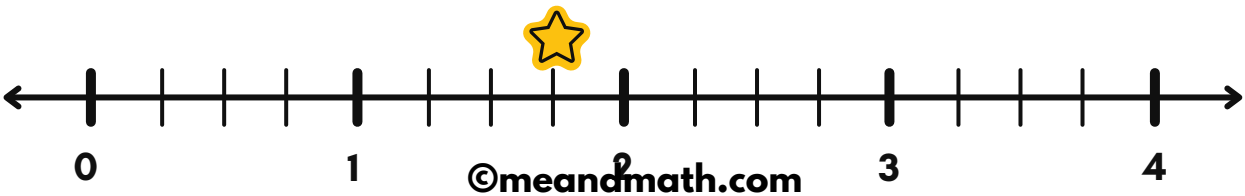

©meandmath.com
©meandmath.com