Name: **Grade:** **Score:**

Worksheet #5

MeandMath

Picture Subtraction

Learning goal: Students will count the objects and write the subtraction sentence representing the pictures.

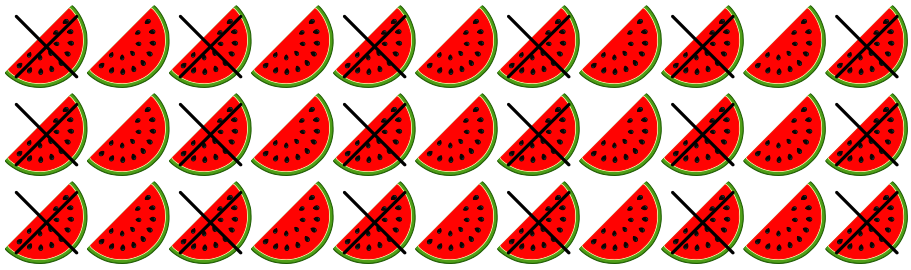

= 33 − 18

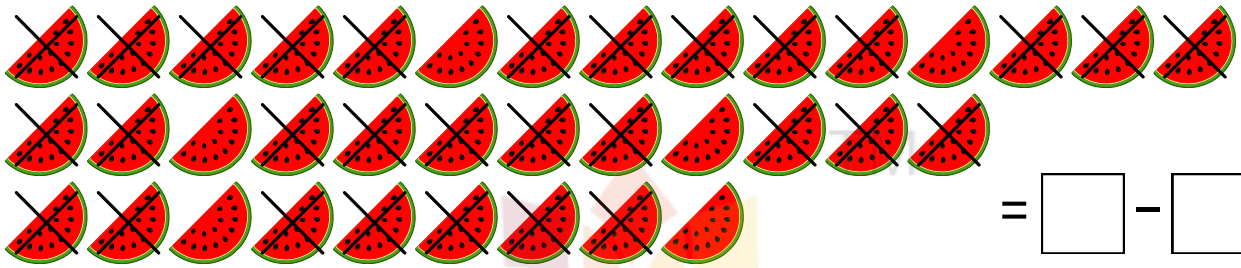

= ☐ − ☐

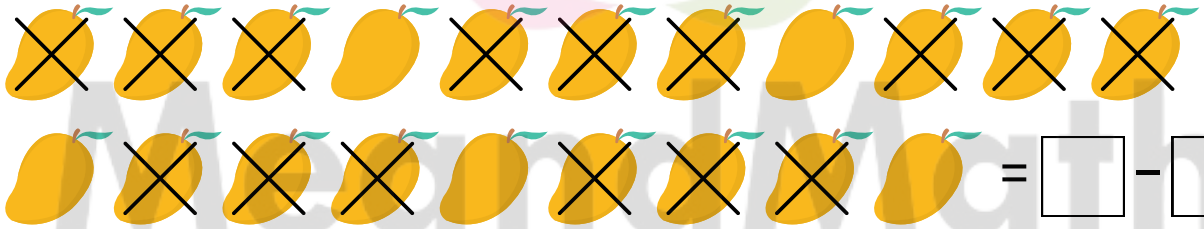

= ☐ − ☐

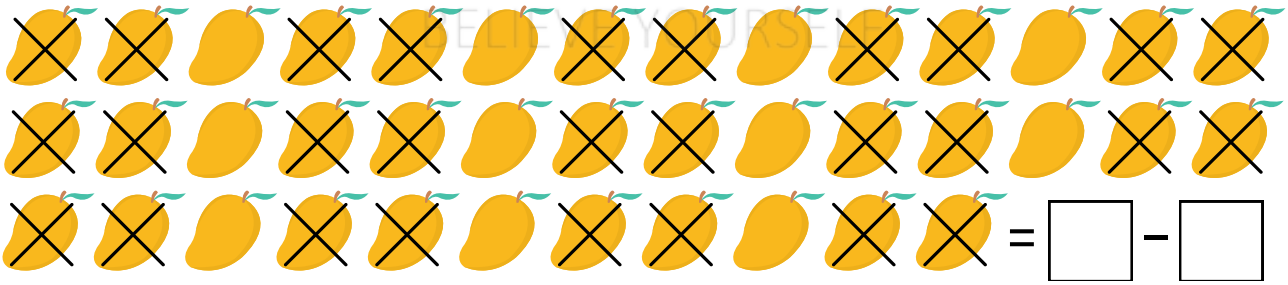

= ☐ − ☐

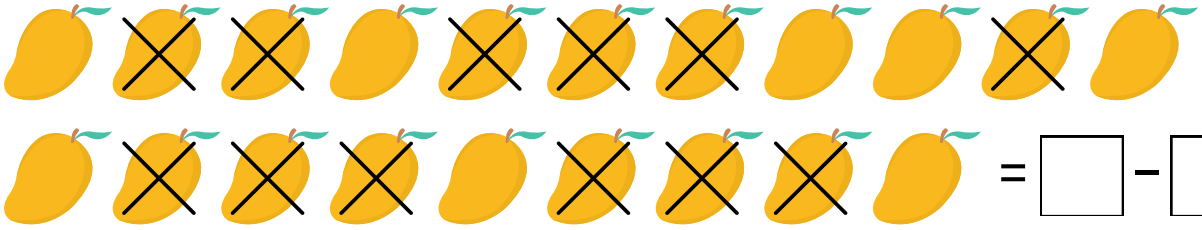

= ☐ − ☐

©meandmath.com

©meandmath.com

Name: **Grade:** **Score:**

Worksheet #5(Answers)

MeandMath

Picture Subtraction

Learning goal: Students will count the objects and write the subtraction sentence representing the pictures.

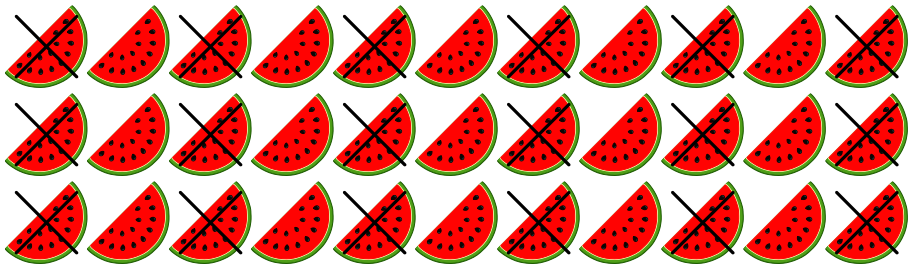

= 33 − 18

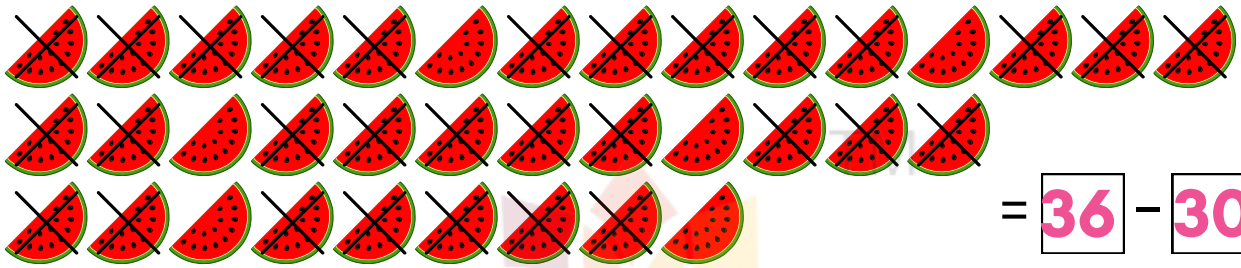

= 36 − 30

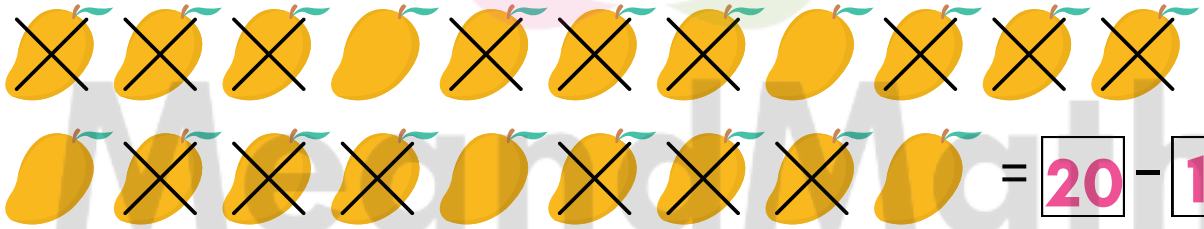

= 20 − 15

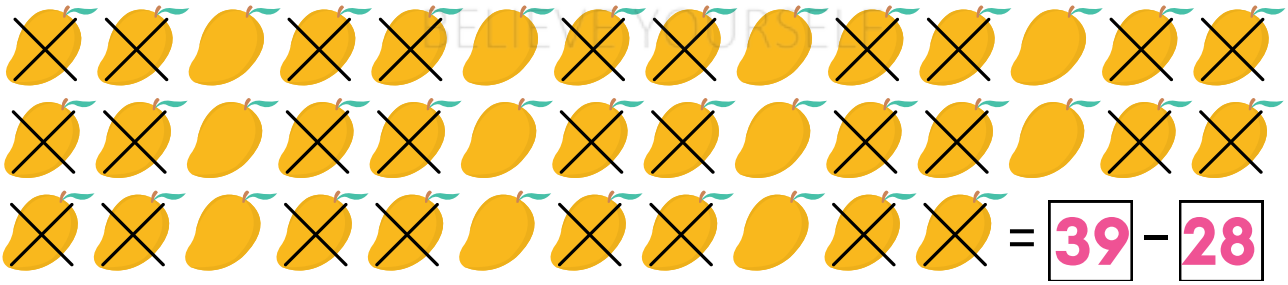

= 39 − 28

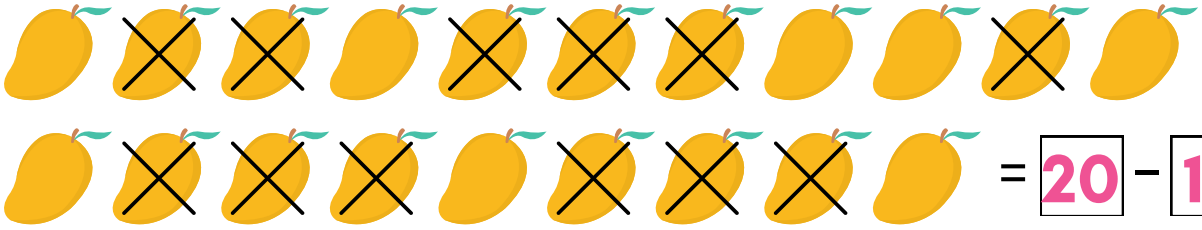

= 20 − 12

©meandmath.com

©meandmath.com