Name: **Grade:** **Score:**

Worksheet #5

Repeated Addition

Learning goal: Students will add the same number of objects repeatedly and write the multiplication sentence.

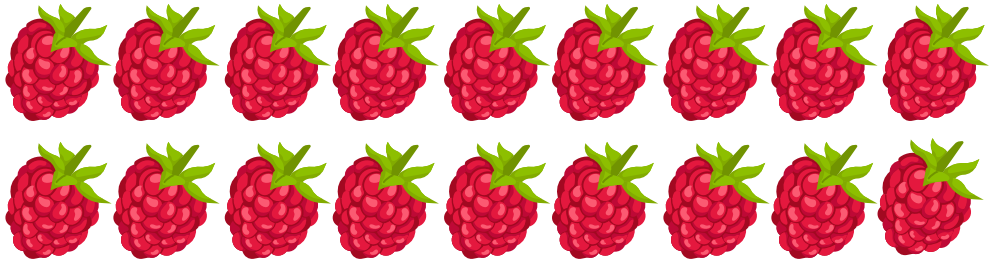

+

+

= 2 x 9

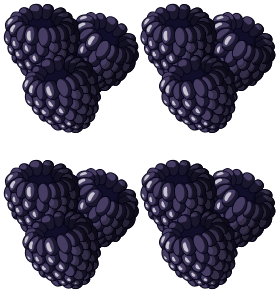

+

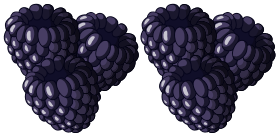

+

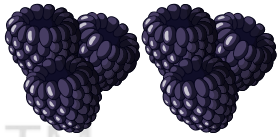

+

+

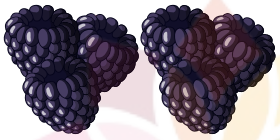

= ☐ x ☐

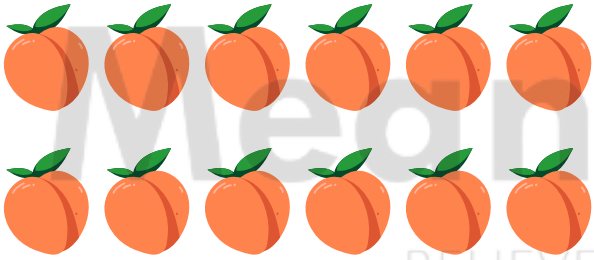

+

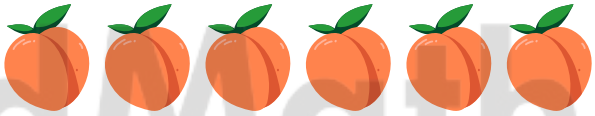

+

= ☐ x ☐

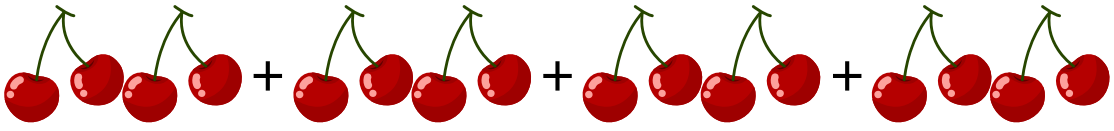

+

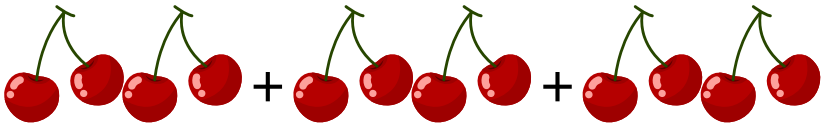

= ☐ x ☐

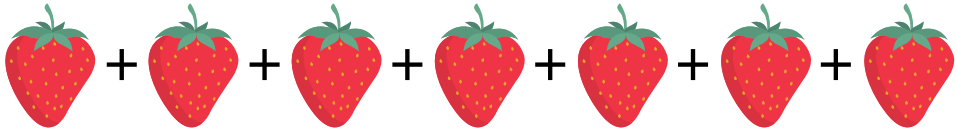

= ☐ x ☐

©meandmath.com

©meandmath.com

Name: **Grade:** **Score:**

Worksheet #5(Answers)

Repeated Addition

Learning goal: Students will add the same number of objects repeatedly and write the multiplication sentence.

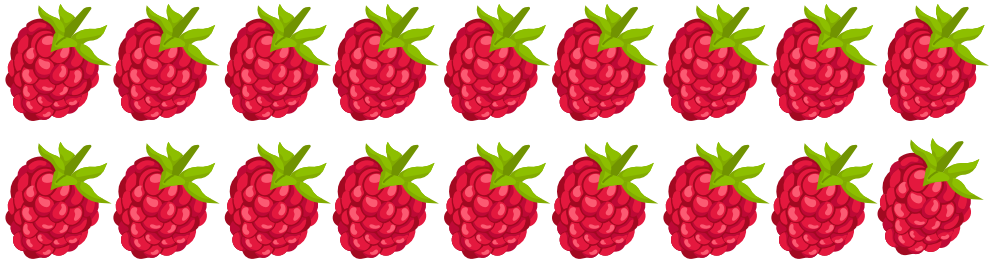

= 2 x 9

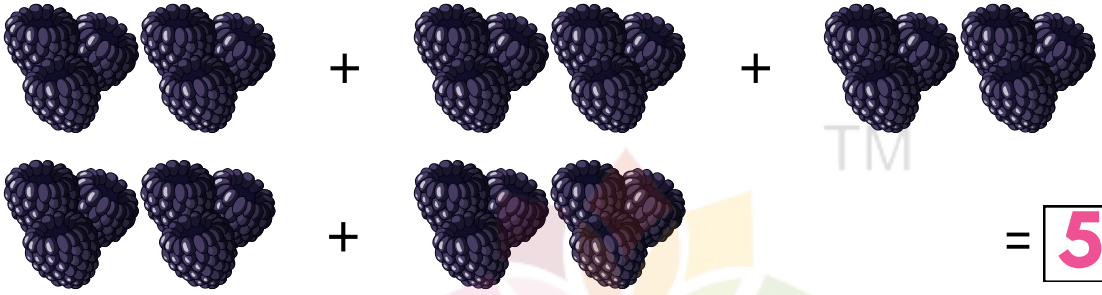

= 5 x 6

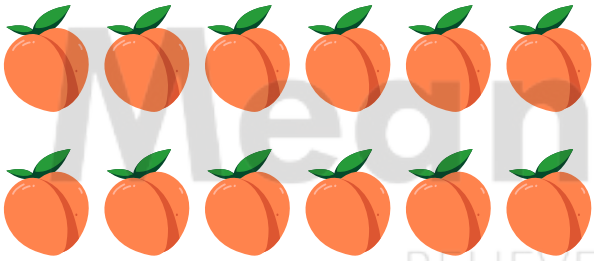

= 3 x 6

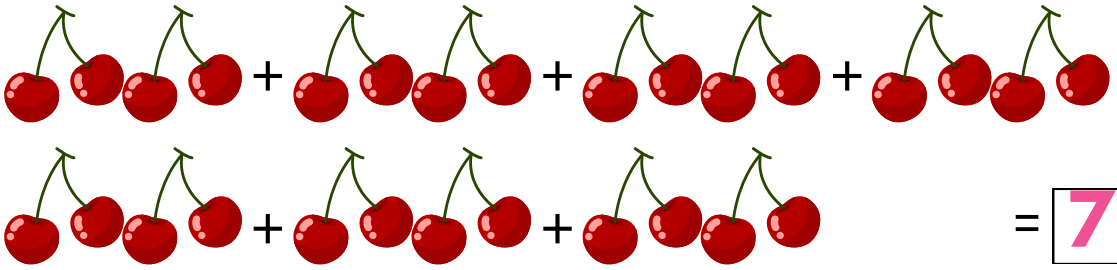

= 7 x 4

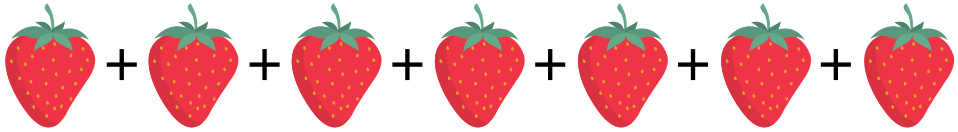

= 7 x 1

©meandmath.com

©meandmath.com