Name: **Grade:** **Score:**

Worksheet #1

Ordinal Numbers

Learning objective: Students will be able to understand and use ordinal numbers to find the location of an object exactly.

Instructions: Write the ordinal number indicated by the colored objects. Start from the left.

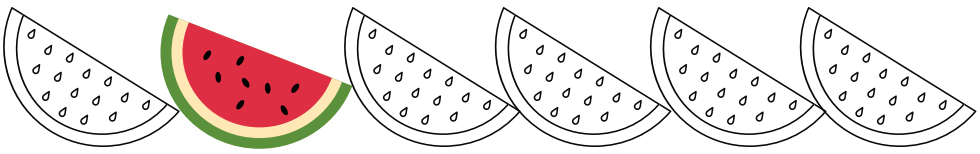

2nd

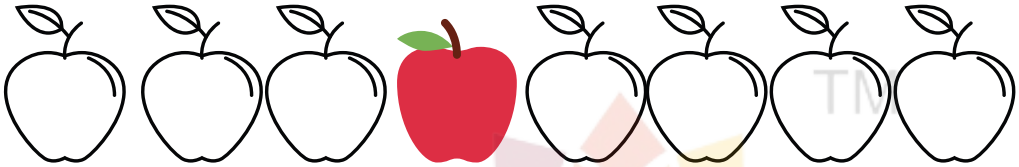

_____

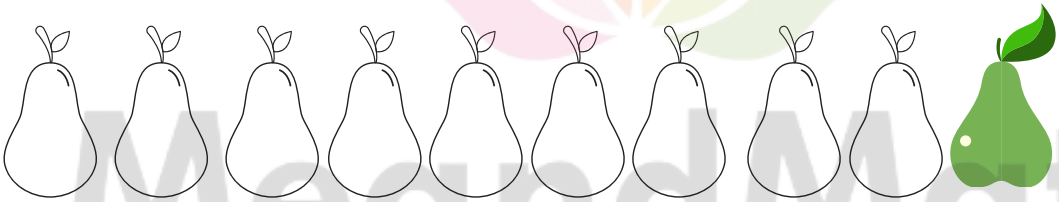

_____

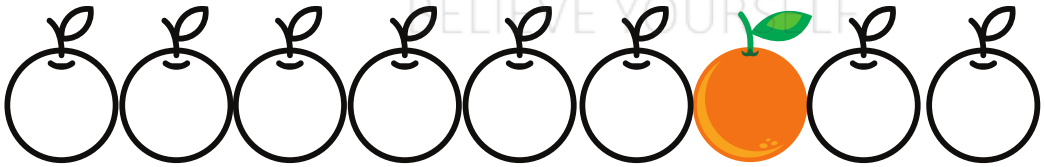

_____

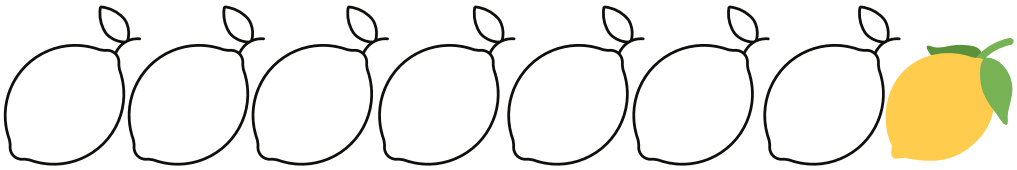

_____

MeandMath
BELIEVE YOURSELF

Name: **Grade:** **Score:**

Worksheet #1(Answers)

Ordinal Numbers

Learning objective: Students will be able to understand and use ordinal numbers to find the location of an object exactly.

Instructions: Write the ordinal number indicated by the colored objects. Start from the left.

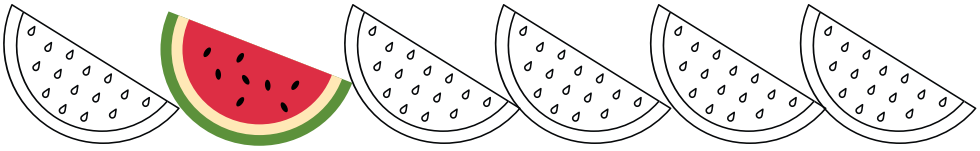

2nd

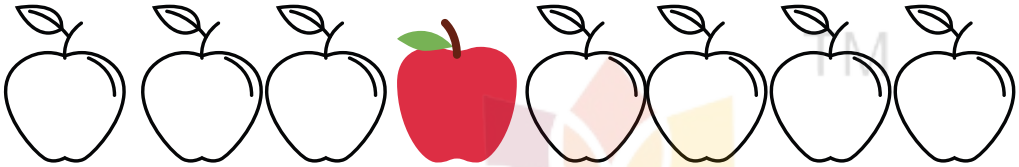

4th

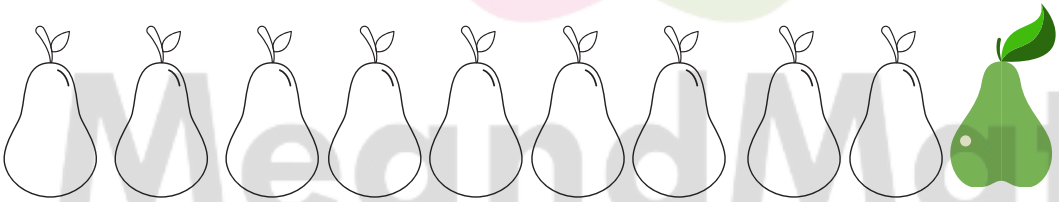

10th

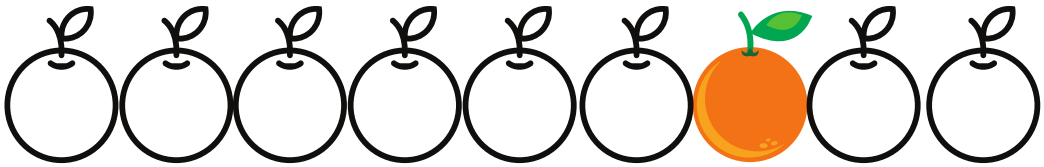

7th

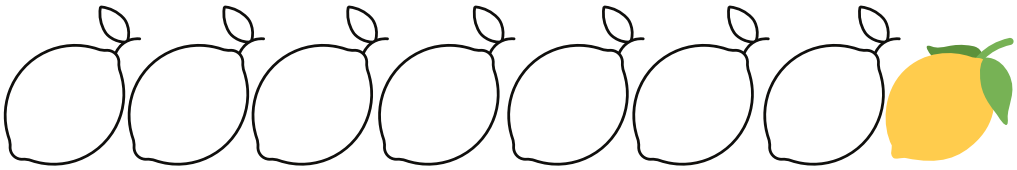

8th

MeandMath
BELIEVE YOURSELF