Name: **Grade:** **Score:**

Worksheet #4

Count and Tick

Learning goal: Students will be able to identify numbers and associate them with a given quantity.

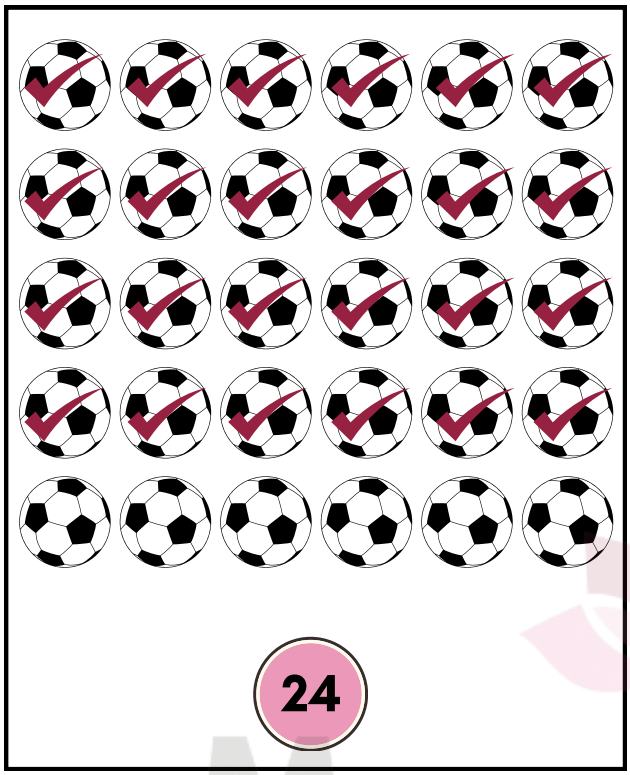

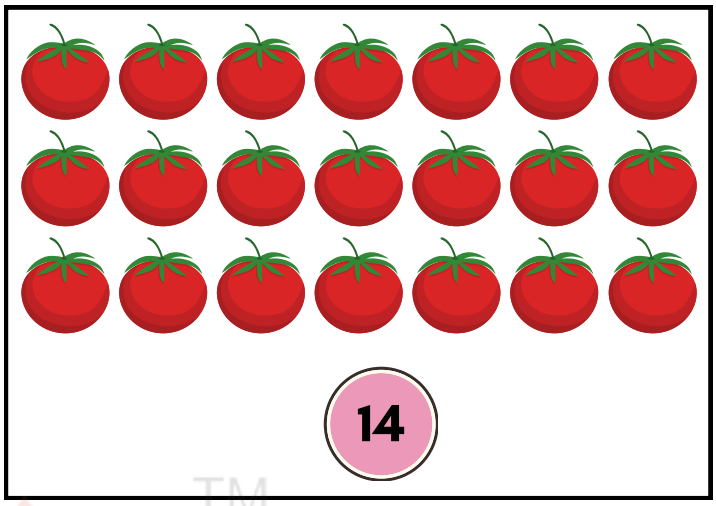

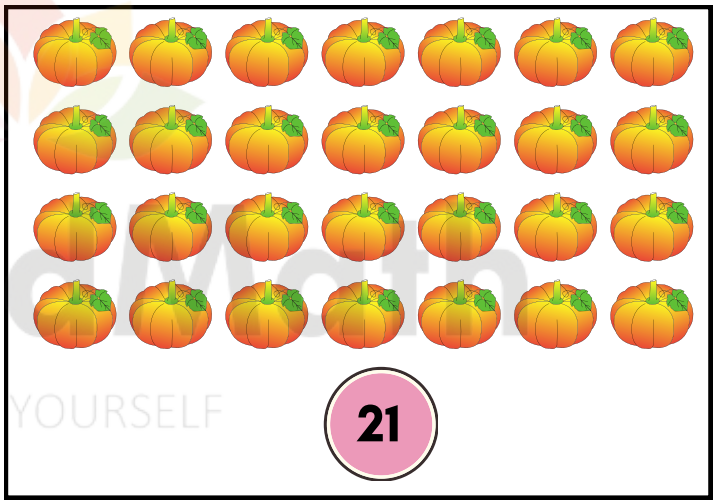

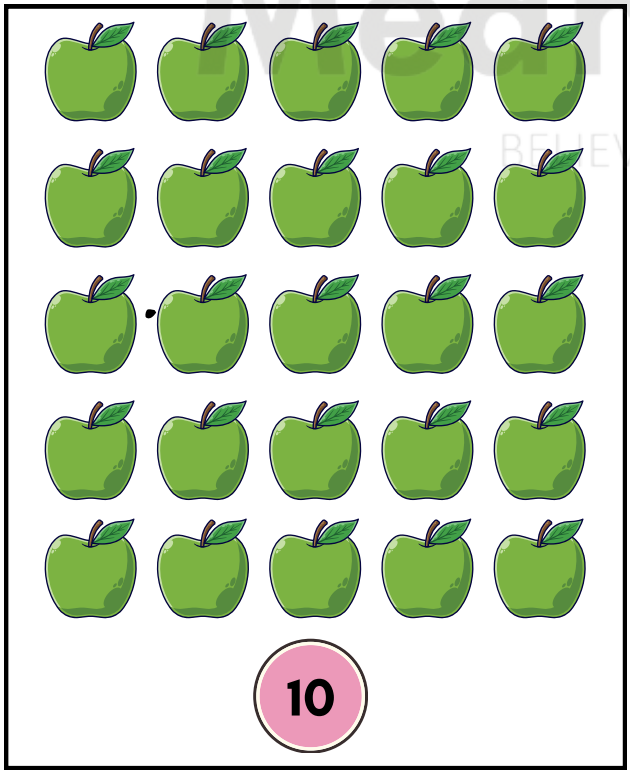

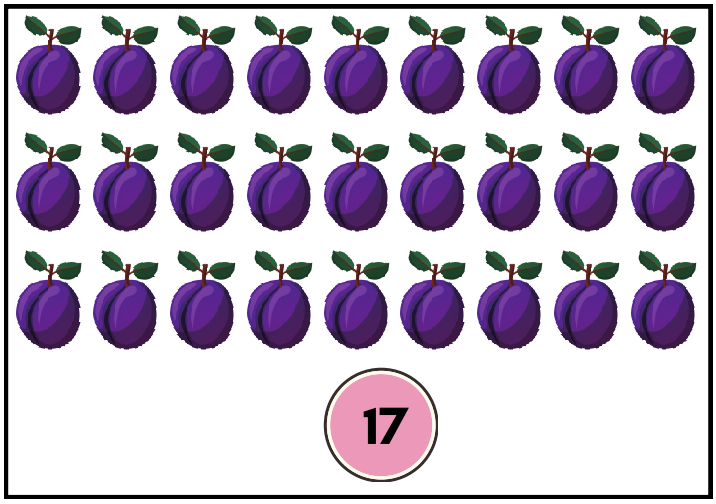

Count and tick the correct number of images

Name: **Grade:** **Score:**

Worksheet #4(Answers)

Count and Tick

Learning goal: Students will be able to identify numbers and associate them with a given quantity.

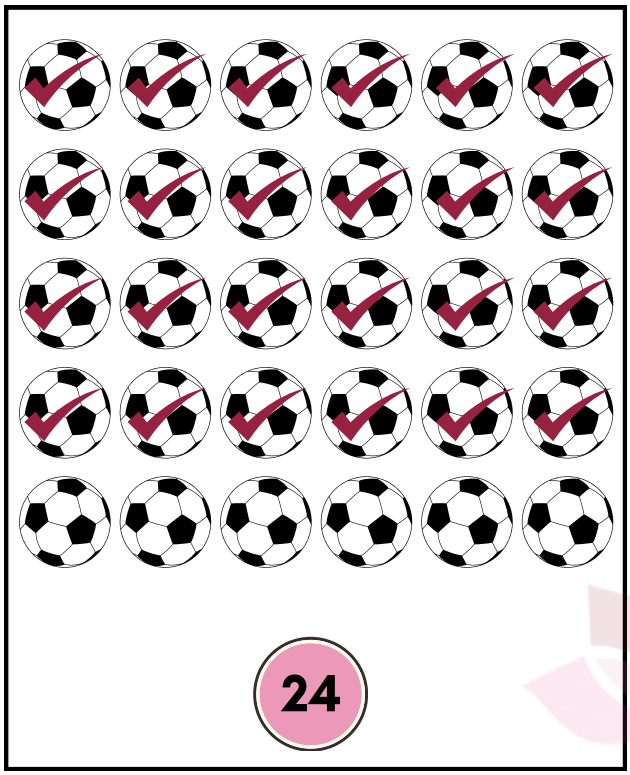

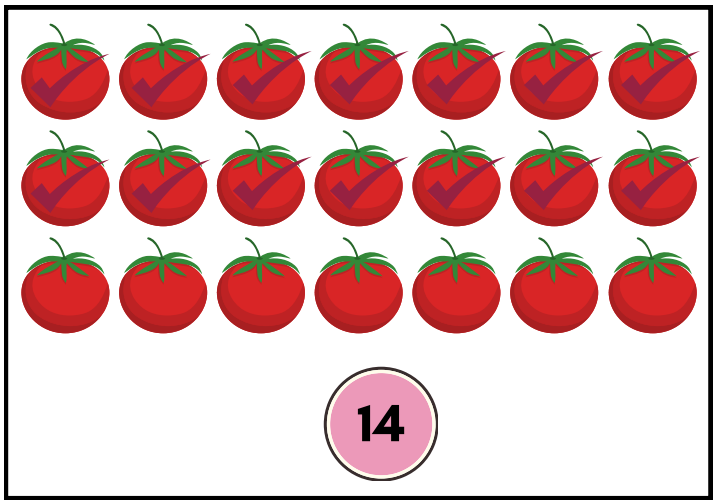

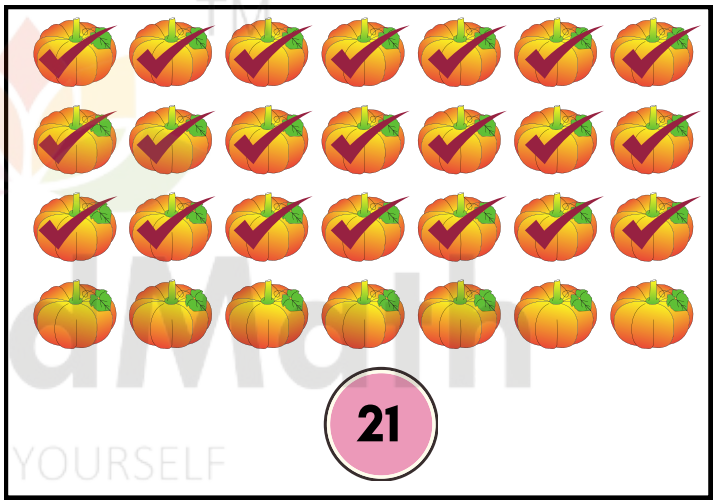

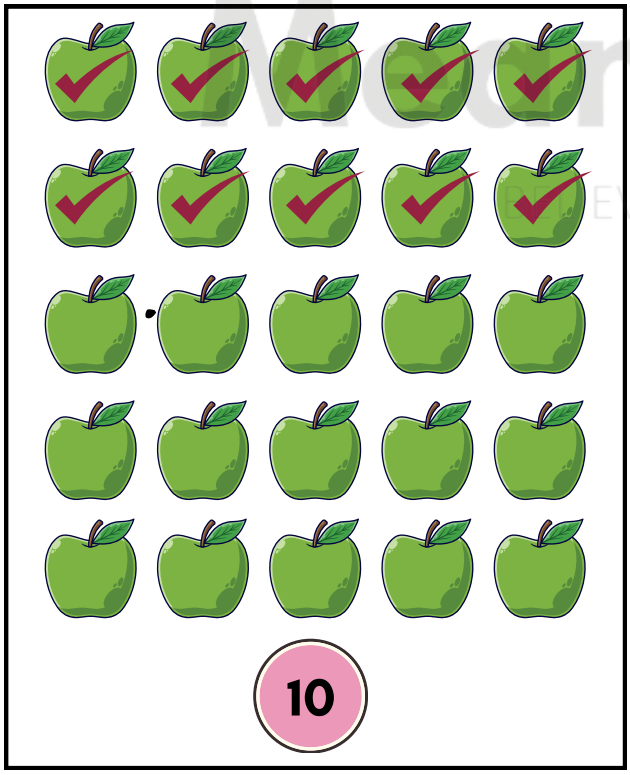

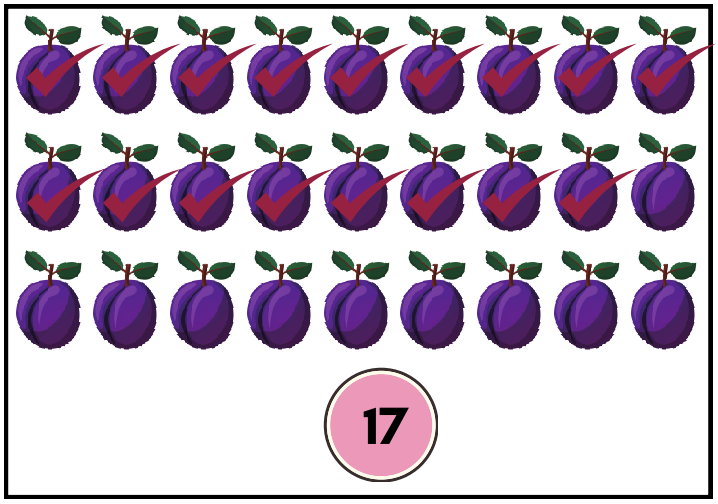

Count and tick the correct number of images