Name: **Grade:** **Score:**

Worksheet #3

Count and Tick

Learning goal: Students will be able to identify numbers and associate them with a given quantity.

Count and tick the correct number of images

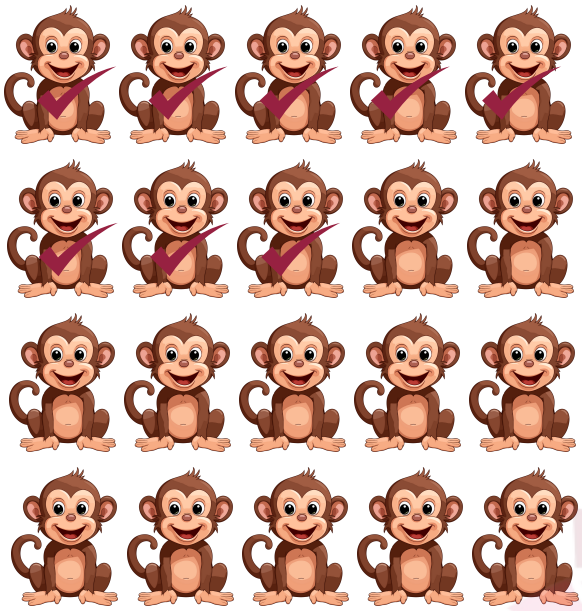

8

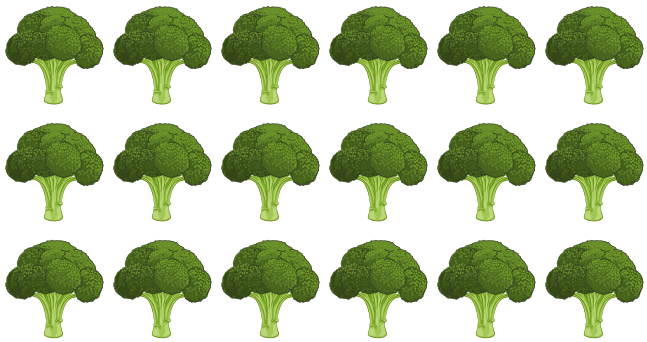

5

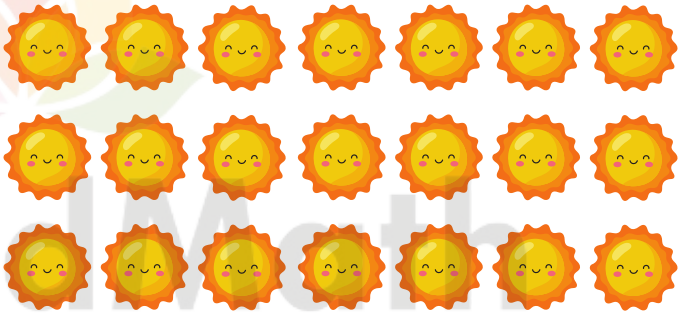

19

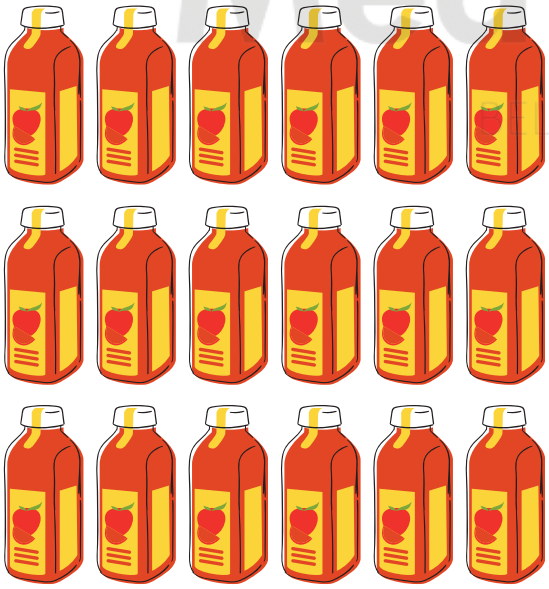

9

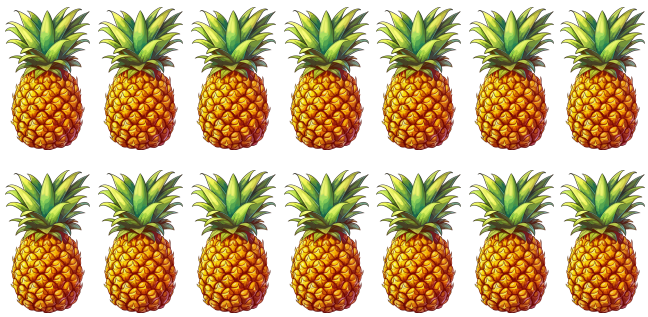

6

MeandMath BELIEVE YOURSELF

Name: **Grade:** **Score:**

Worksheet #3(Answers)

Count and Tick

Learning goal: Students will be able to identify numbers and associate them with a given quantity.

Count and tick the correct number of images

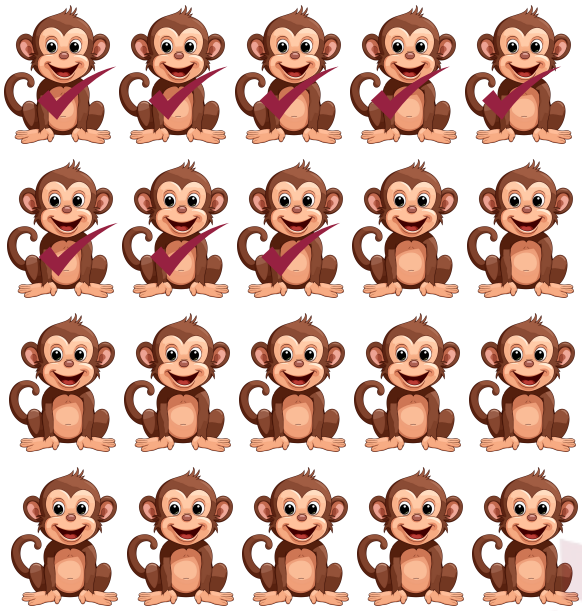

8

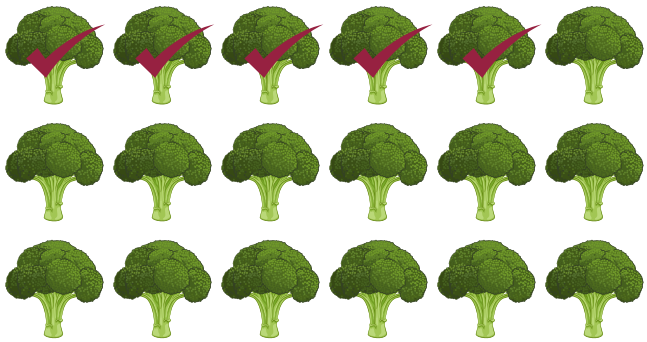

5

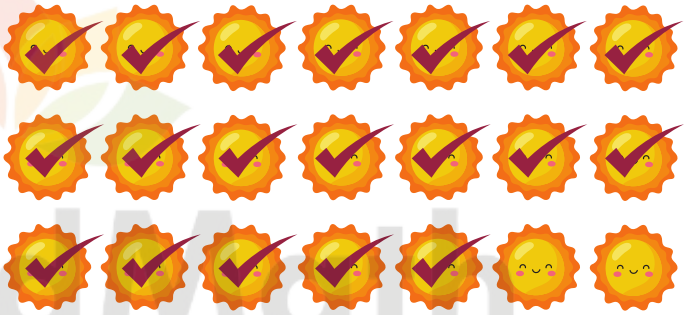

19

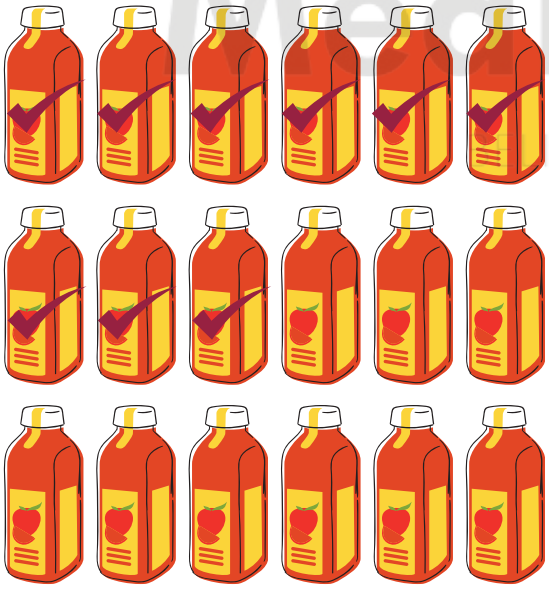

9

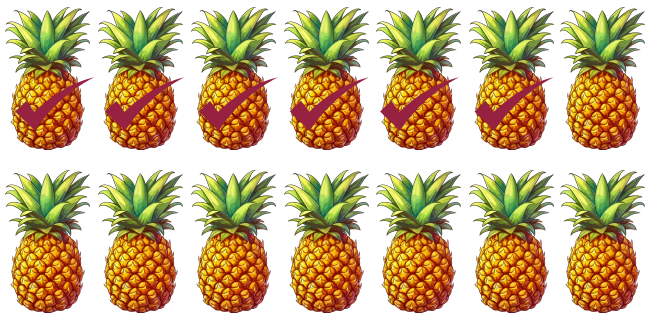

6